# ¡Juguemos con las Matemáticas!

Cuaderno de Trabajo

2

"Todos con Educación de Calidad"

La edición del Cuaderno de trabaja 2 ***"Juguemos con las Matemáticas"*** fue elaborado y revisado por personal técnico de la Secretaría de Educación de Honduras.

Presidencia de la República

Secretaría de Estado en el Despacho de Educación

Sub Secretaría de Asuntos Técnico Pedagógicos

Sub Secretaría de Asuntos Administrativos y Financieros

Unidad de Educación Prebásica

***Editores (2005)***
Luz María Figueroa
Nilda Evelicia Oliva
Héctor Ámilcar Bardales

***Diagramación (2005)***
Arlin McCarthy
Daniel Alberto Orellana
Victor A. Moncada

***Equipo Revisor (2014)***
Ángela Rosibel Moreno
Héctor Ámilcar Bardales Inestroza
José Manuel Flores Zambrano
Mayra Ibelis Valdez García
María Verónica Castellanos
Rosa Sagrario López Escober

***Revisión técnico-gráfico***
Departamento de Tecnología Educativa
Secretaría de Educación

© **Secretaría de Educación**
Comayagüela, M.D.C.
Tegucigalpa, Honduras, C. A.
Cuaderno de trabajo 2
"Juguemos con las Matemáticas"
Reimpresión año 2014
ISBN:

**Programa de Educación Primaria e Integración Tecnológica**
**Componente 1: "Ampliación de Cobertura en Educación Prebásica"**

Se prohibe la reproducción total o parcial de este cuaderno por cualquier medio, sin el permiso por escrito de la Secretaría de Educación

***DISTRIBUCIÓN GRATUITA-PROHIBIDA SU VENTA***

Actividad

# POSICIÓN ARRIBA Y ABAJO

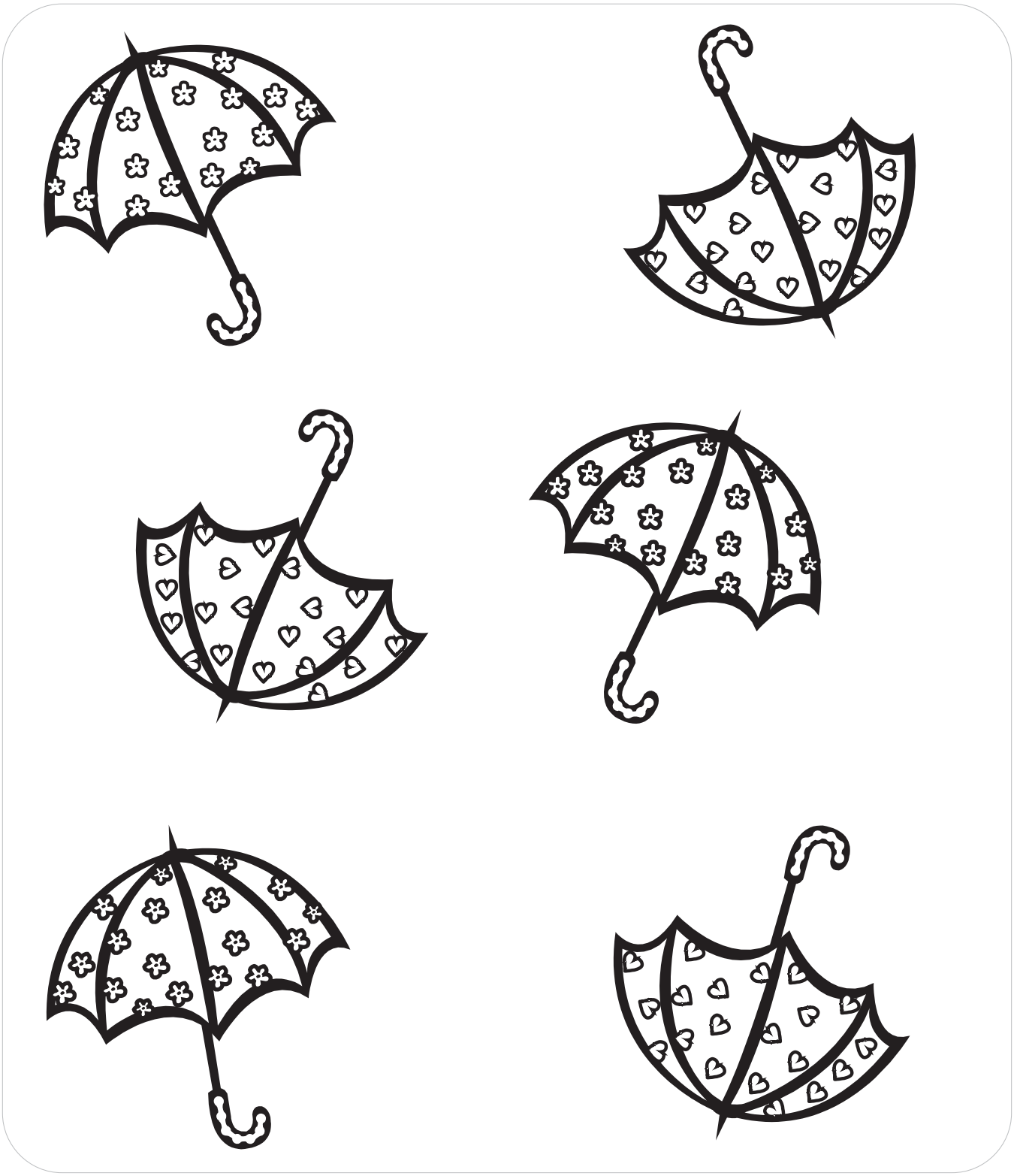

Colorea de anaranjado las sombrillas que tienen el bastón hacia arriba y de morado las sombrillas que tienen el bastón hacia abajo.

Actividad

# ALTO Y BAJO

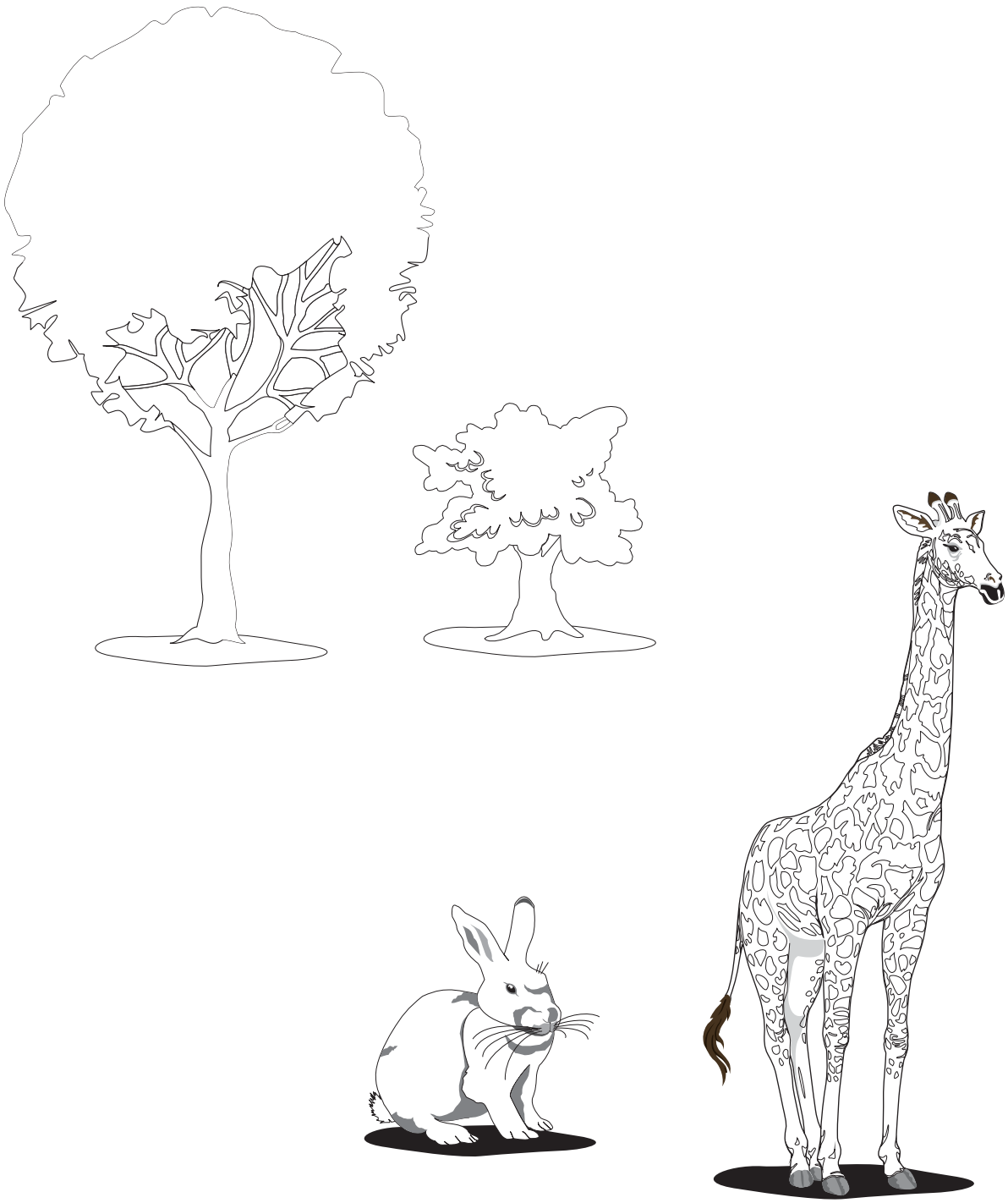

Observa y mide las figuras y colorea las figuras altas.

Actividad

# DENTRO Y FUERA

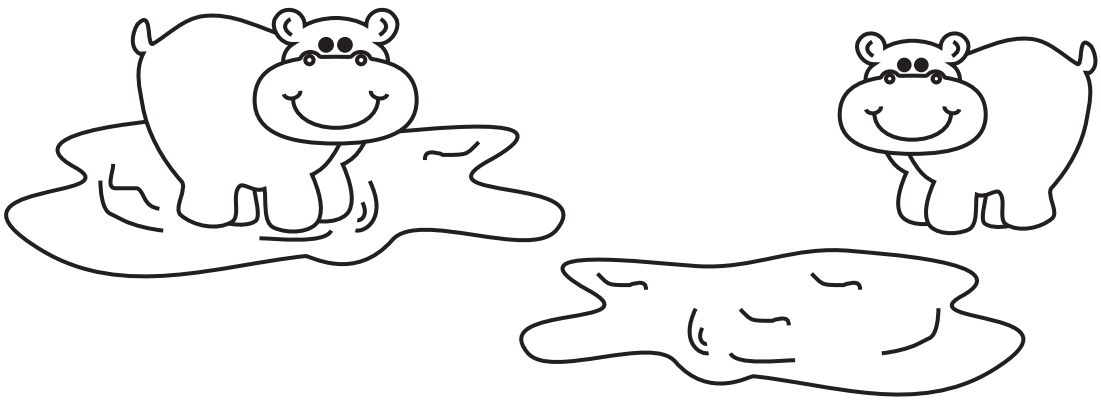

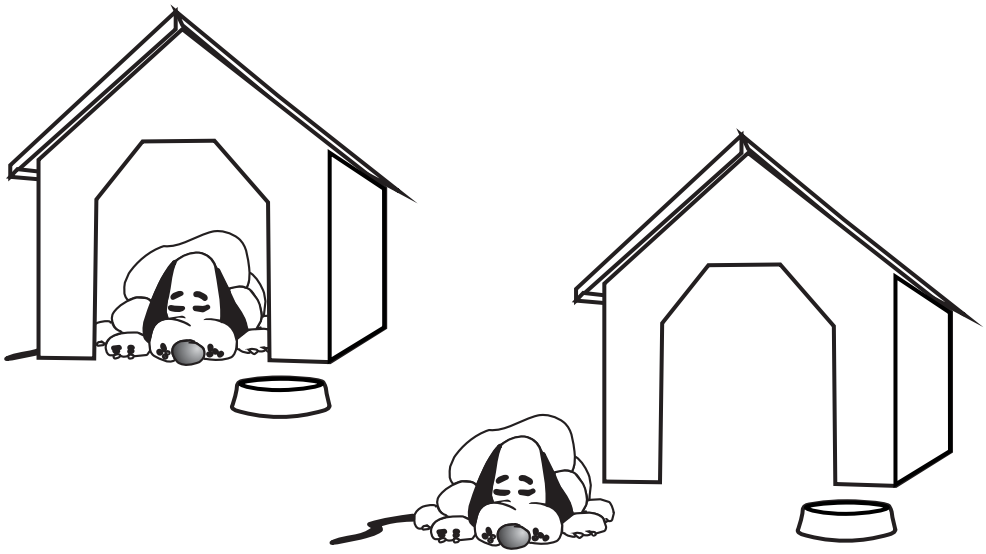

Colorea los animales que están dentro de:

Colorea de verde las figuras que señalan hacia la izquierda y de anaranjado las que señalan a la derecha.

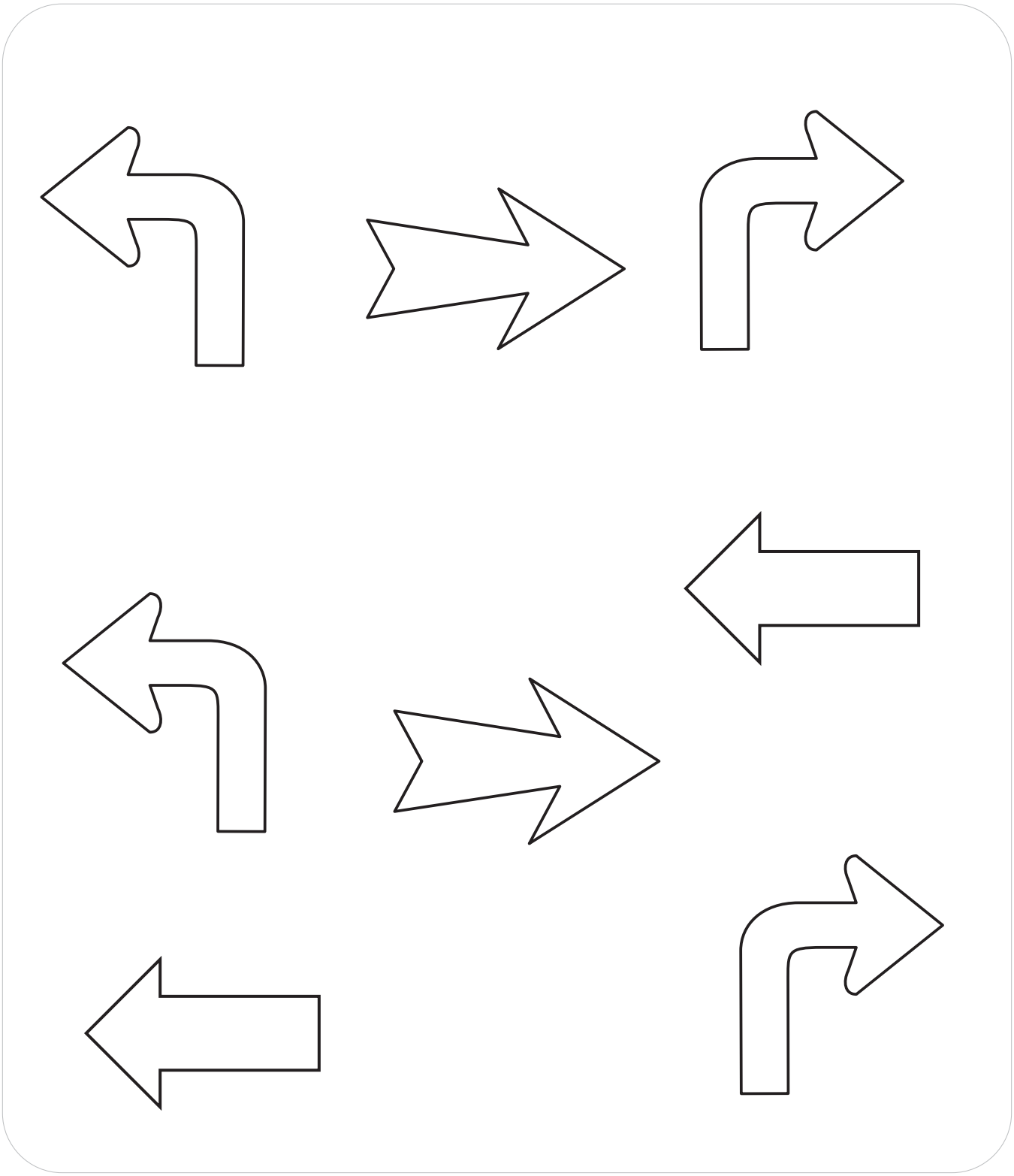

Actividad

# IDENTIFICANDO LO OPUESTO

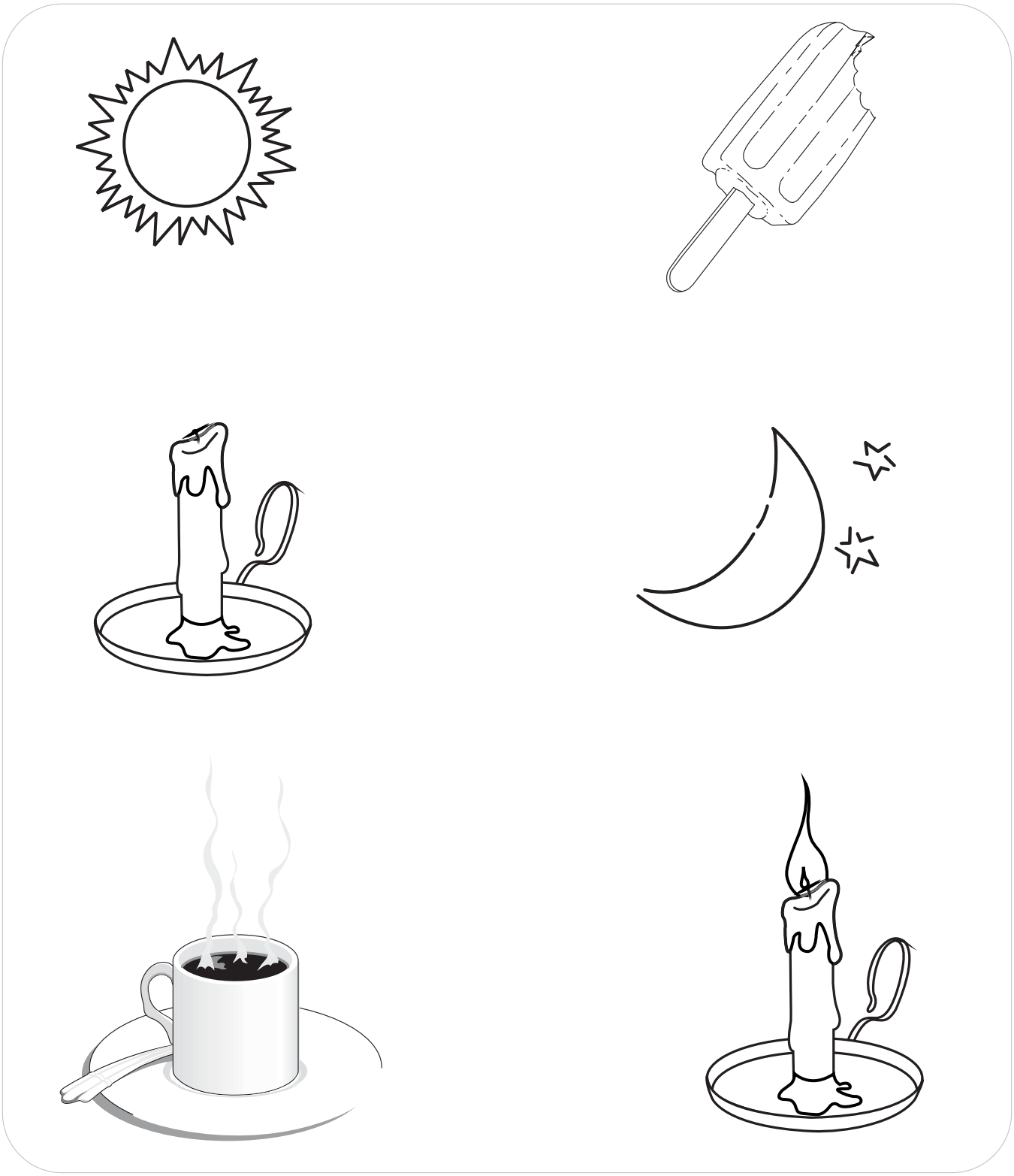

Repasa los conceptos frío, caliente, día, noche, encendido, apagado, une con una línea lo opuesto de cada dibujo.

Actividad

# IDENTIFICANDO LO OPUESTO

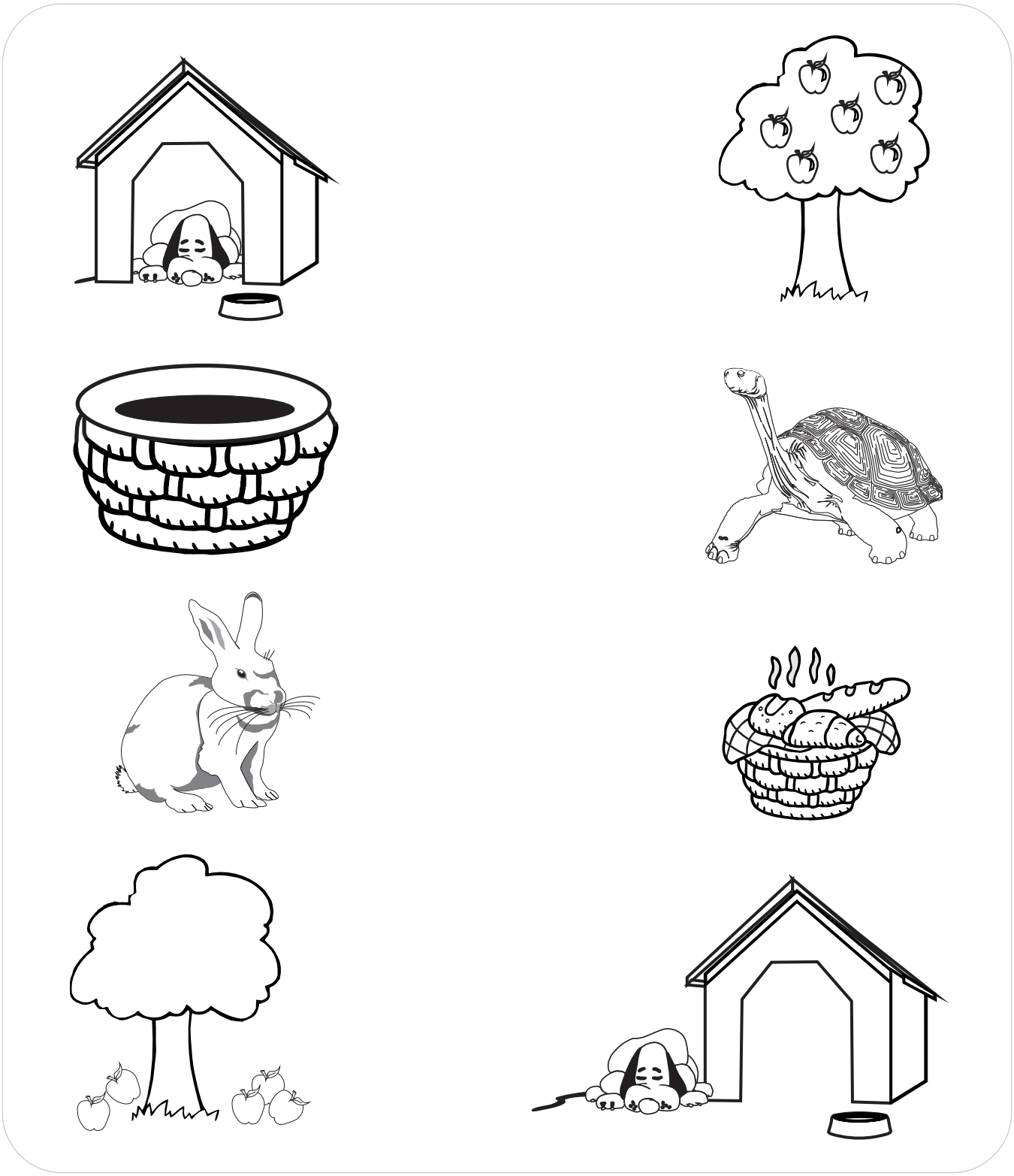

Identifica en los dibujos los conceptos de arriba, abajo, fuera, dentro, mucho, nada, lento, rápido. Luego une los dibujos opuestos.

Actividad

# FIGURAS IGUALES

Colorea y une con una línea las figuras que son iguales.

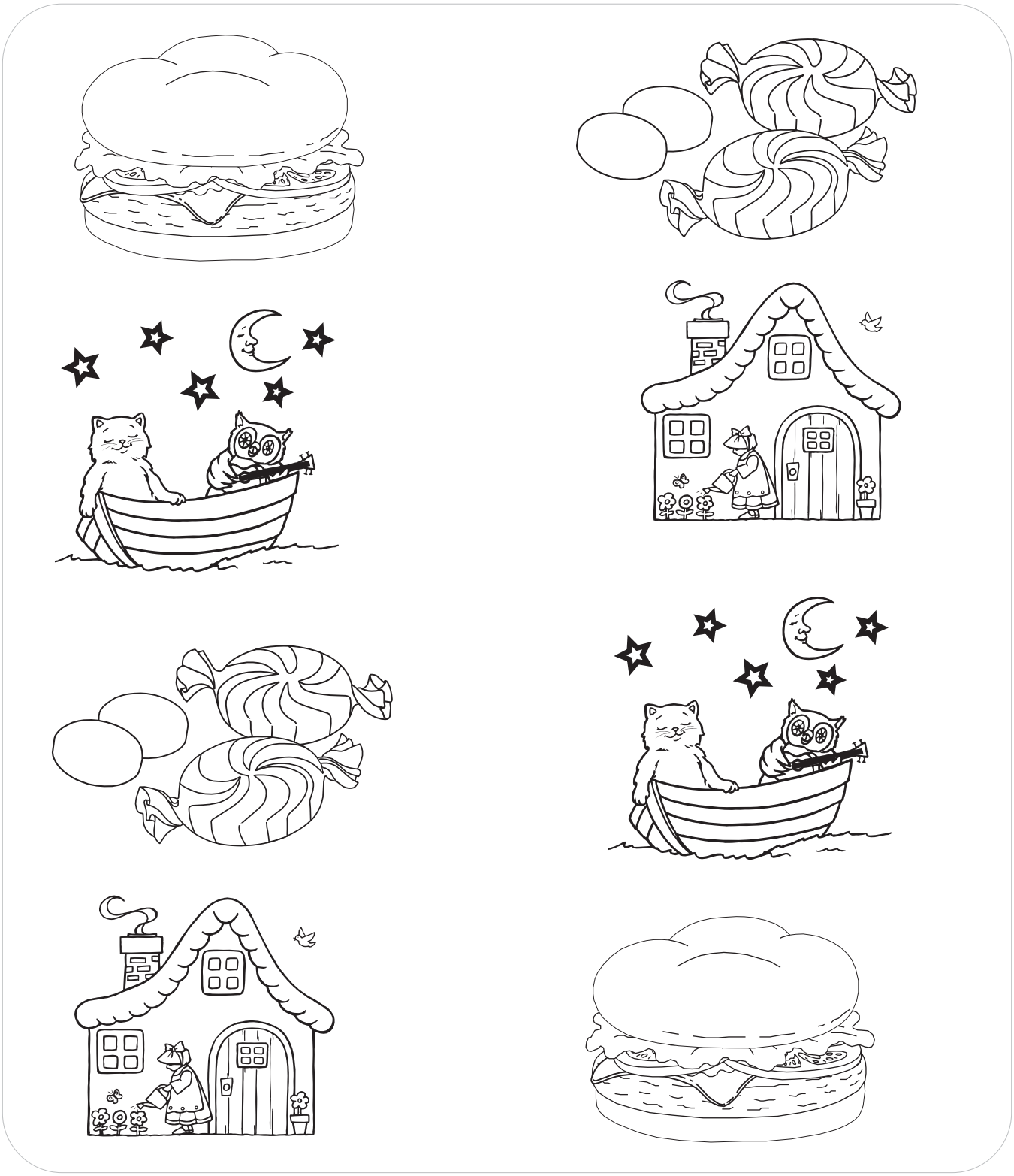

Actividad

# SEMEJANTES

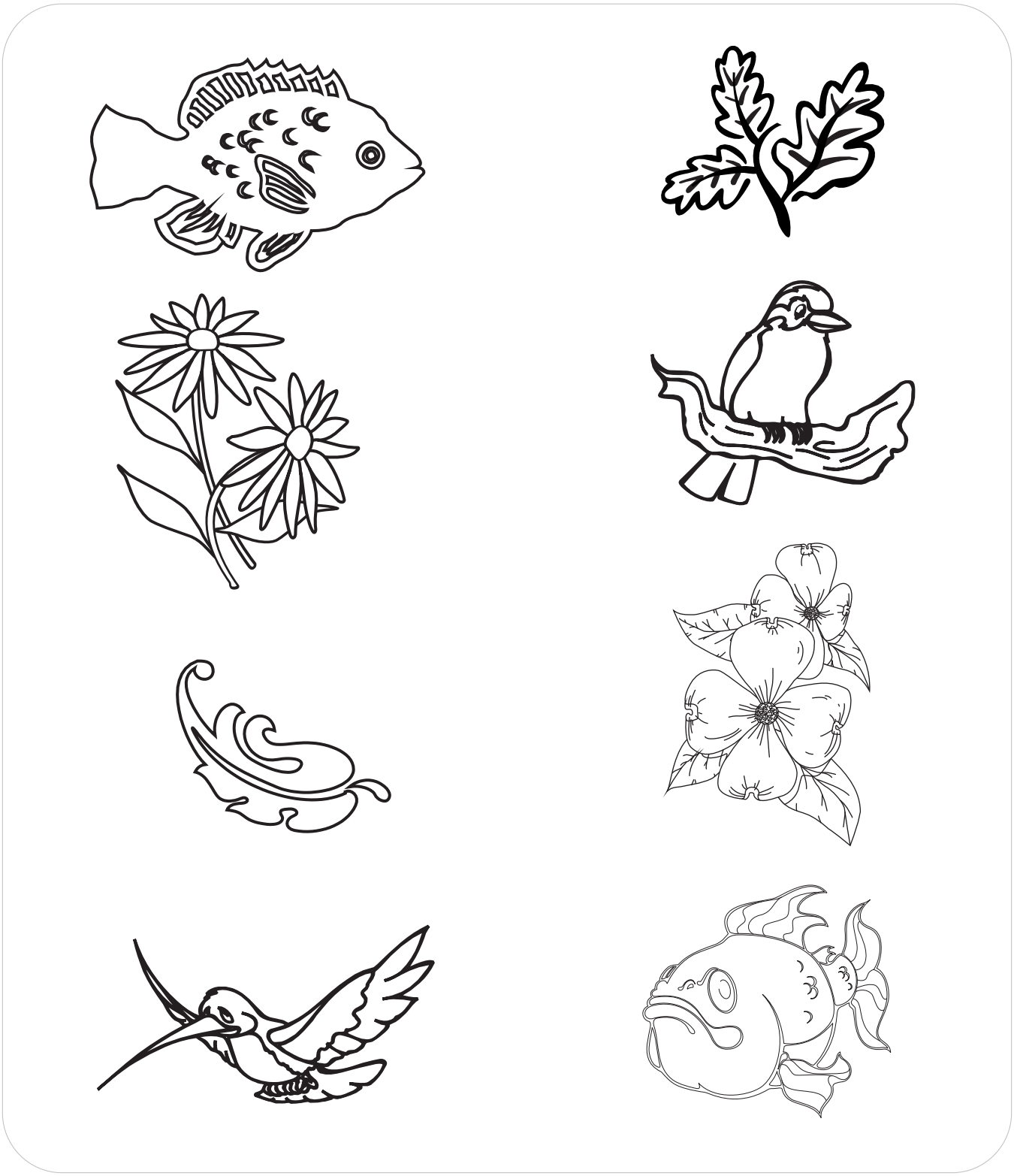

Colorea y une con una línea los dibujos que son semejantes.

Actividad

# GRANDE Y PEQUEÑO

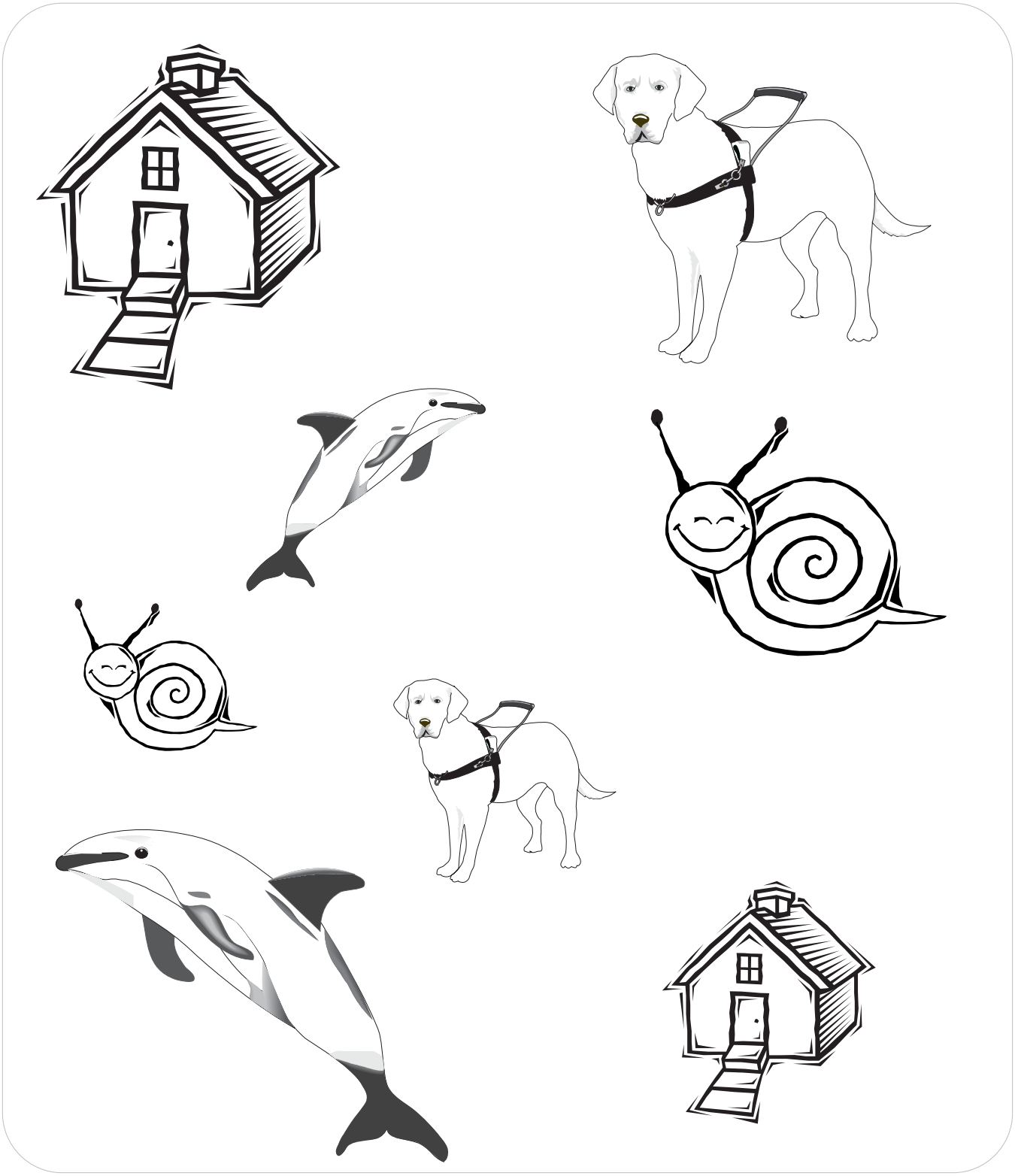

Identifica las figuras y encierra en un círculo las pequeñas.

Actividad

# LARGO Y CORTO

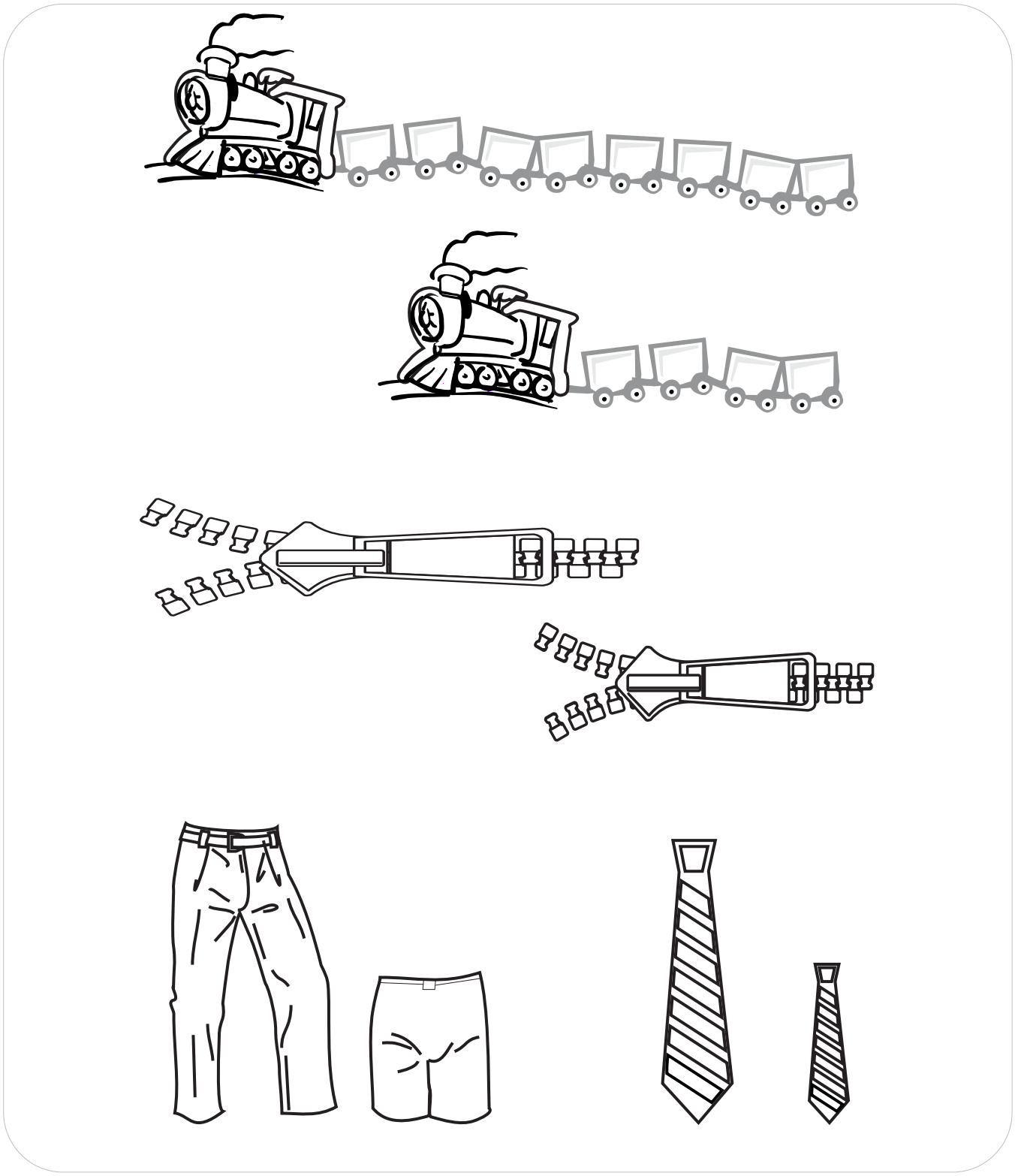

Observa las figuras, realiza mediciones. Identifique cuál es  corto y cuál es largo, colorea de rojo el largo y de azul el corto.

Actividad

# RELACIÓN DE OBJETOS

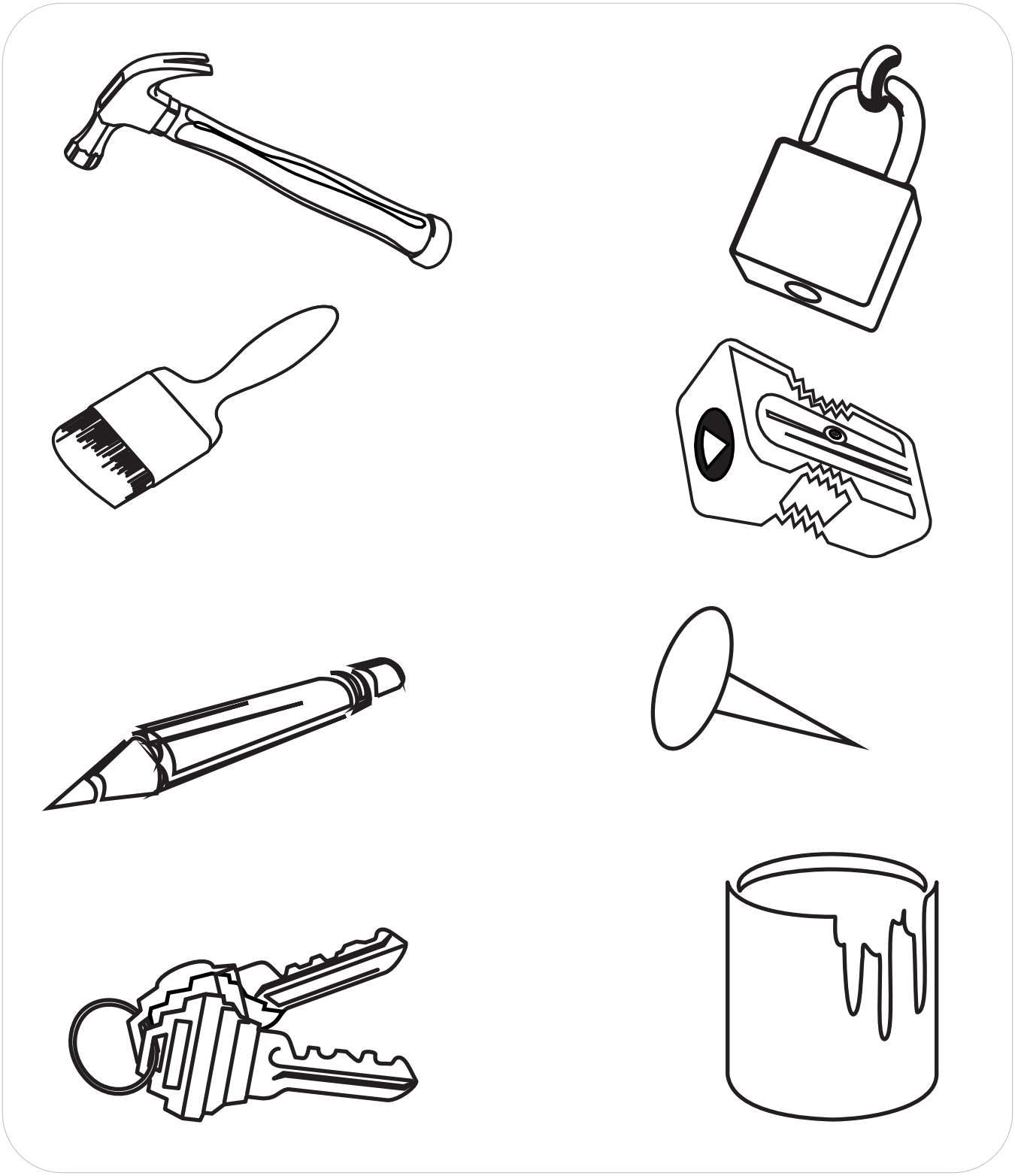

Observa e identifica cada uno de los objetos que se te presentan en la ilustración, une con una línea según se relacionen.

Actividad

# ENCIMA Y DEBAJO

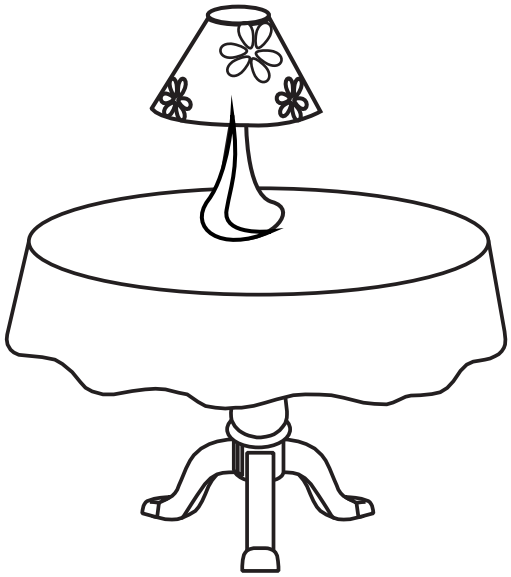

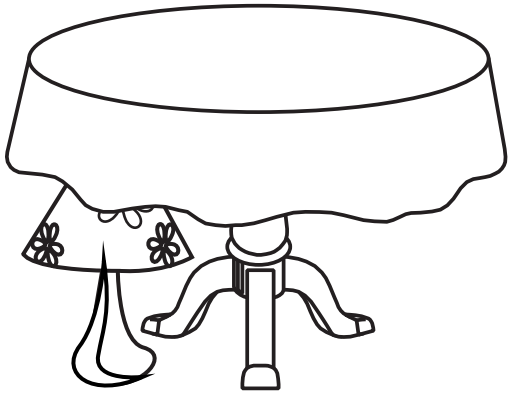

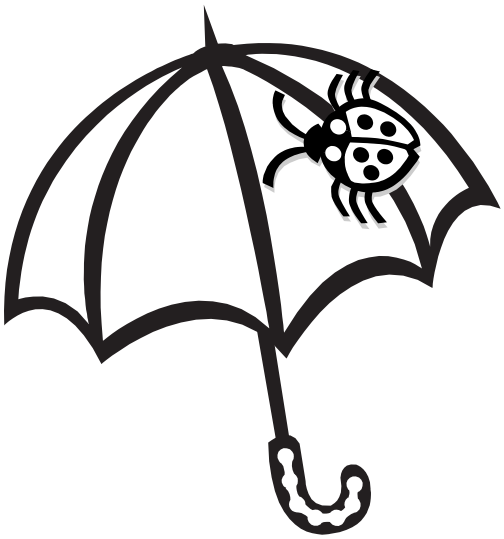

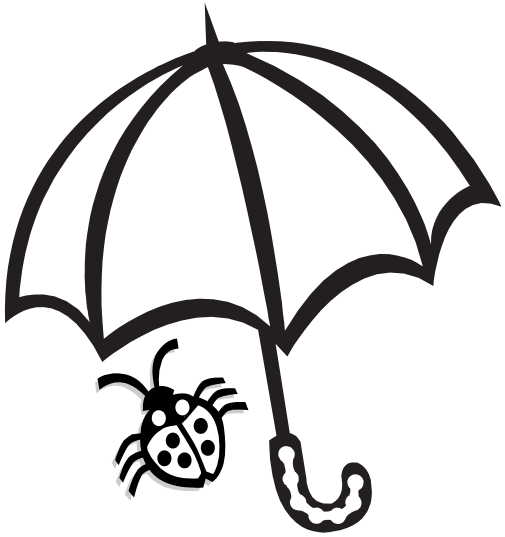

Identifica lo que está encima y lo que está debajo, colorea lo que está encima.

Actividad

# GRUESO Y DELGADO

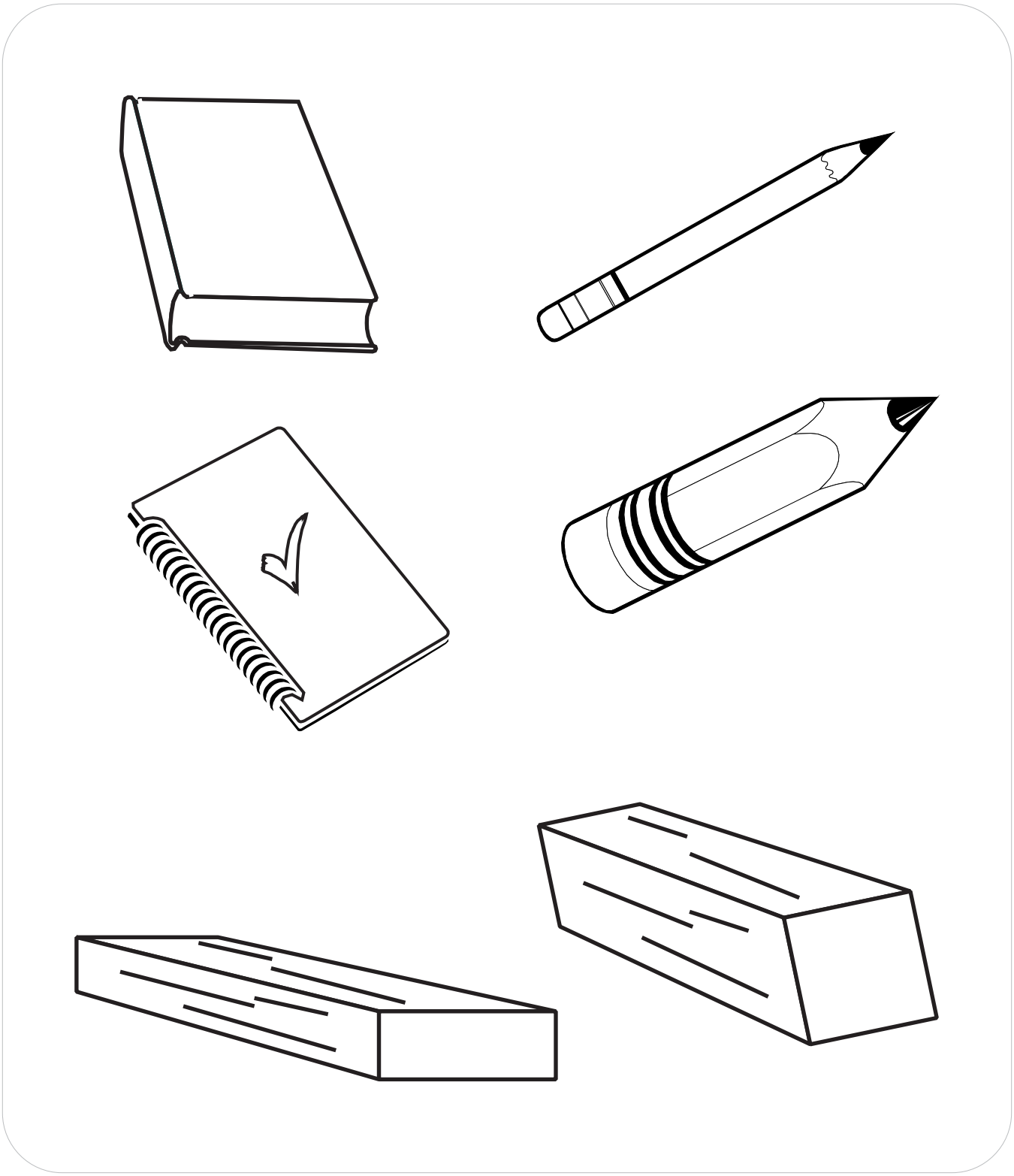

Identifica cuáles de las figuras son gruesas y cuáles  delgadas, y colorea las figuras gruesas de color rojo.

Actividad

# EL TRIÁNGULO

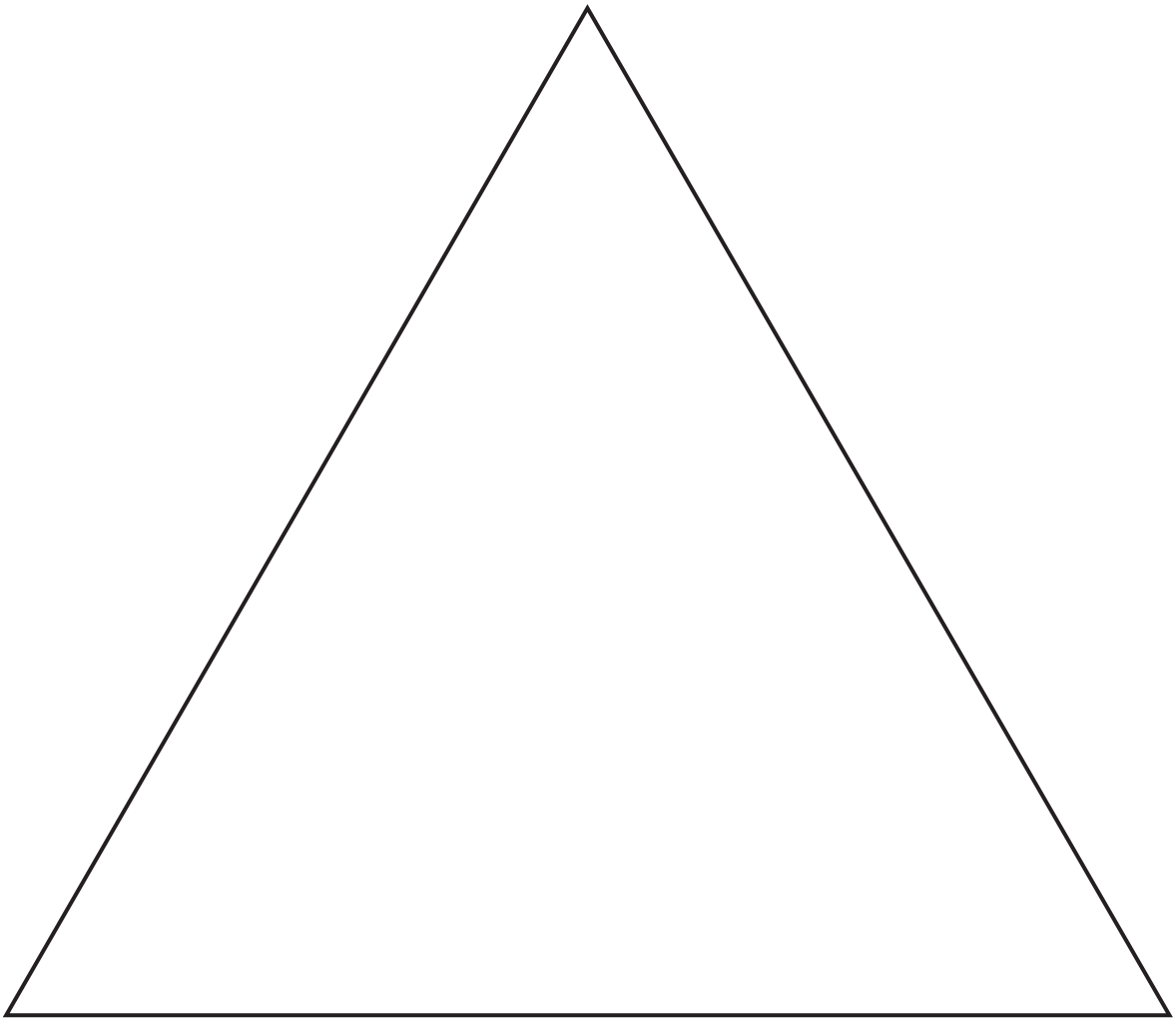

Coloca las huellas de tu dedo indice en el interior del triángulo utilizando pintura de dedo.

Actividad

# ESCRIBE EL NÚMERO UNO

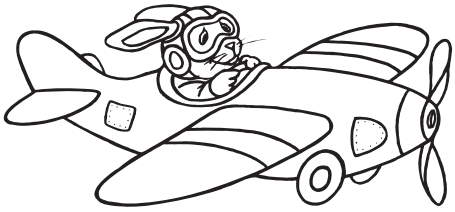

Realiza los siguientes ejercicios del 1 al 15 siguiendo la dirección de las flechas.

1

Uno

| | | | | | | | | | | |
|---|---|---|---|---|---|---|---|---|---|---|
| 1 | 1 | 1 | 1 | 1 | 1 | 1 | 1 | 1 | 1 | 1 |

| | | | | | | | | | | |
|---|---|---|---|---|---|---|---|---|---|---|
| 1 | | | | | | | | | | |

| | | | | | | | | | | |
|---|---|---|---|---|---|---|---|---|---|---|
| | | | | | | | | | | |

| | | | | | | | | | | |
|---|---|---|---|---|---|---|---|---|---|---|
| | | | | | | | | | | |

Actividad

# ESCRIBE EL NÚMERO DOS

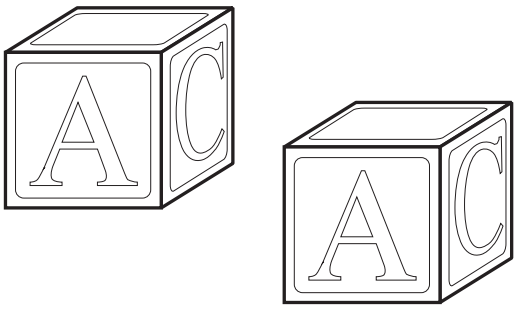

2 Dos

| | | | | | | | | | | |
|---|---|---|---|---|---|---|---|---|---|---|
| 2 | 2 | 2 | 2 | 2 | 2 | 2 | 2 | 2 | 2 | 2 |

| | | | | | | | | | | |
|---|---|---|---|---|---|---|---|---|---|---|
| 2 | | | | | | | | | | |

| | | | | | | | | | | |
|---|---|---|---|---|---|---|---|---|---|---|
| | | | | | | | | | | |

| | | | | | | | | | | |
|---|---|---|---|---|---|---|---|---|---|---|
| | | | | | | | | | | |

Actividad

# CUADRADO

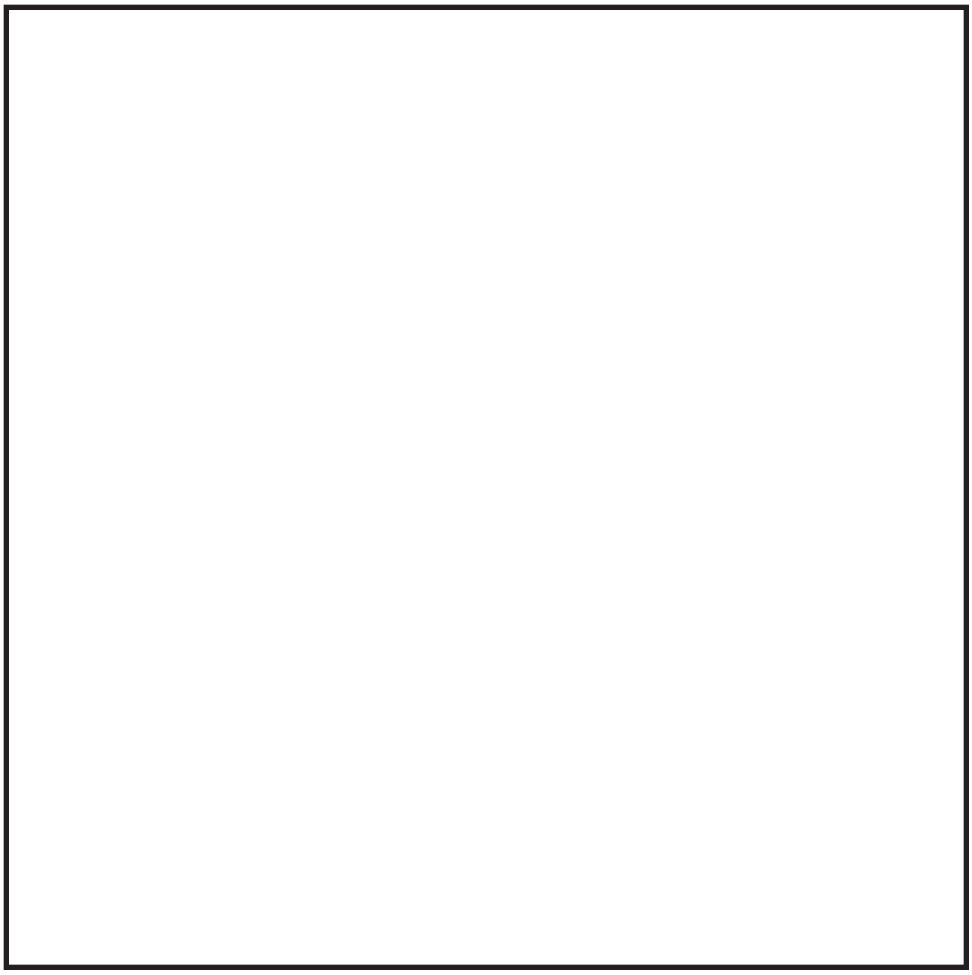

Pega papel troceado en el contorno de la figura del cuadrado.

# ROMBO

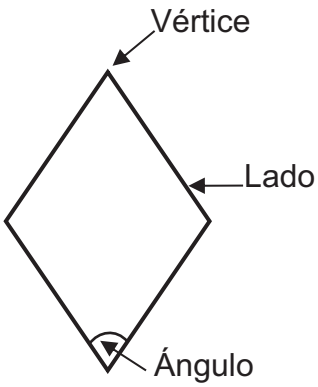

Identifica los lados, ángulos y el vértice de la figura geométrica.

Actividad

# RECTÁNGULO

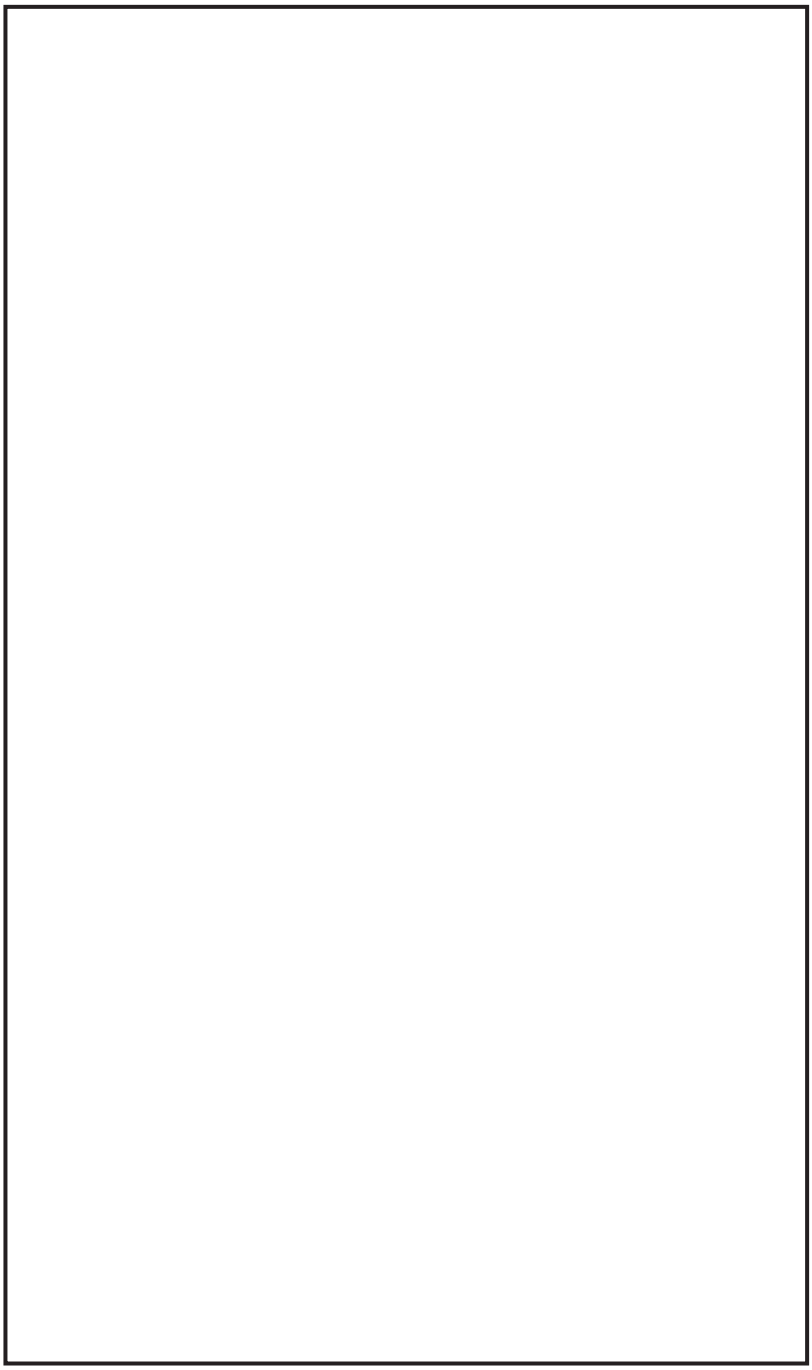

Colorea de amarillo, el interior del rectángulo, siguiendo la dirección de izquierda a derecha.

Actividad

# ESCRIBE EL NÚMERO TRES

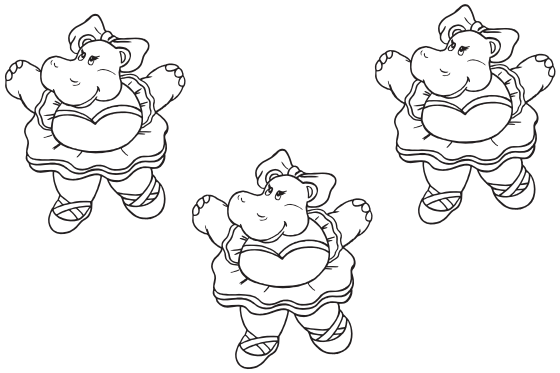

3

Tres

| | | | | | | | | | | |
|---|---|---|---|---|---|---|---|---|---|---|
| 3 | 3 | 3 | 3 | 3 | 3 | 3 | 3 | 3 | 3 | 3 |

| | | | | | | | | | | |
|---|---|---|---|---|---|---|---|---|---|---|
| 3 | | | | | | | | | | |

| | | | | | | | | | | |
|---|---|---|---|---|---|---|---|---|---|---|
| | | | | | | | | | | |

| | | | | | | | | | | |
|---|---|---|---|---|---|---|---|---|---|---|
| | | | | | | | | | | |

Actividad

# ESCRIBE EL NÚMERO CUATRO

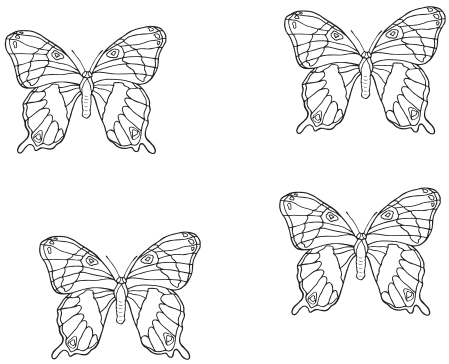

4

Cuatro

| | | | | | | | | | | |
|---|---|---|---|---|---|---|---|---|---|---|
| 4 | 4 | 4 | 4 | 4 | 4 | 4 | 4 | 4 | 4 | 4 |

| | | | | | | | | | | |
|---|---|---|---|---|---|---|---|---|---|---|
| 4 | | | | | | | | | | |

| | | | | | | | | | | |
|---|---|---|---|---|---|---|---|---|---|---|
| | | | | | | | | | | |

| | | | | | | | | | | |
|---|---|---|---|---|---|---|---|---|---|---|
| | | | | | | | | | | |

Actividad

# LLENO Y VACÍO

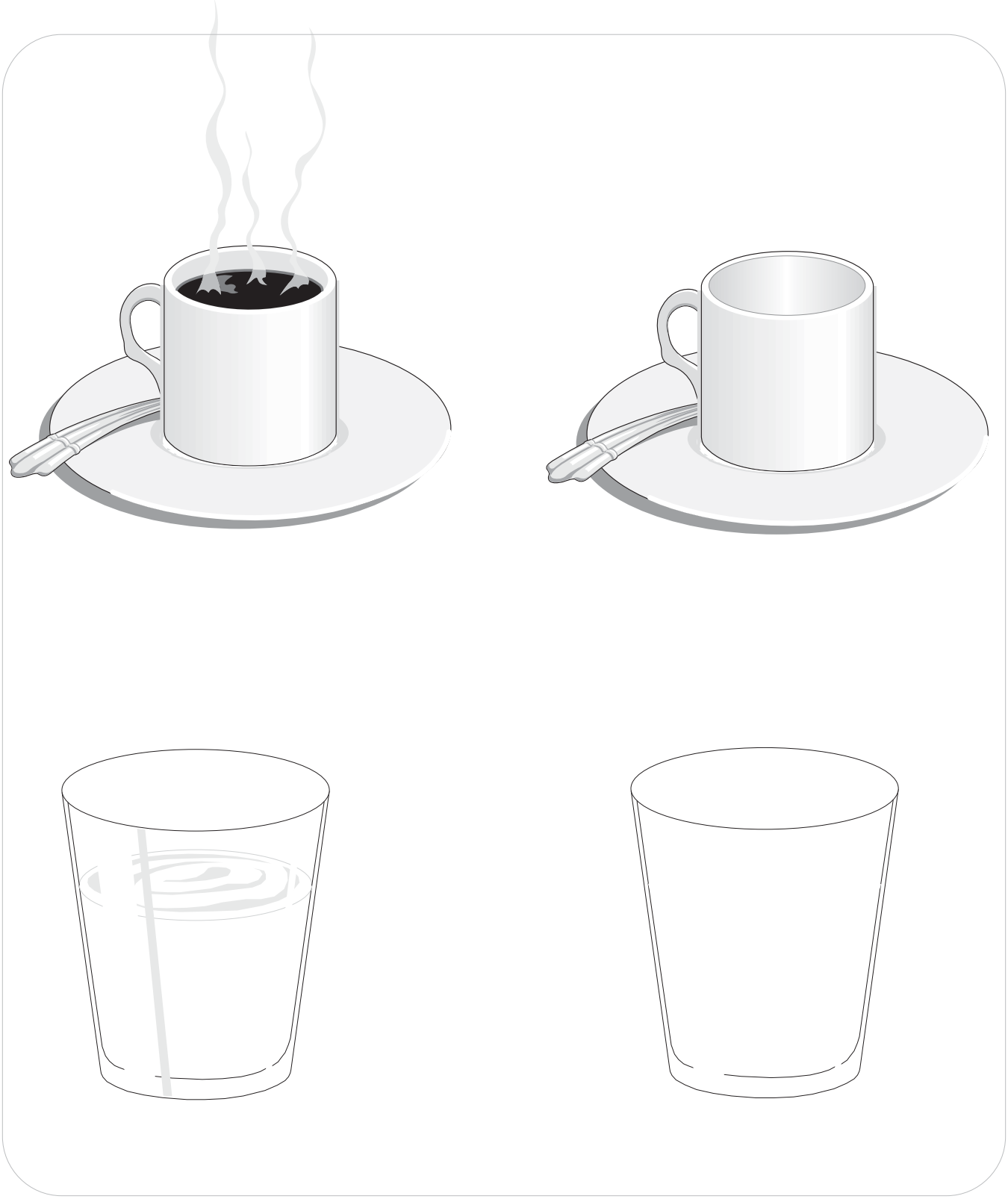

Observa los dibujos e identifica los conceptos  lleno y vacío. Colorea las figuras vacias.

Actividad

# ESCRIBE EL NÚMERO CINCO

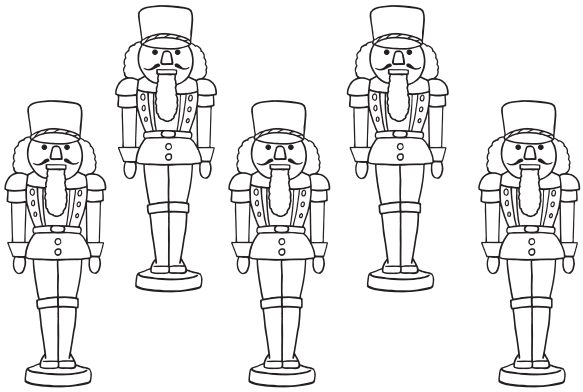

5 Cinco

| | | | | | | | | | | |
|---|---|---|---|---|---|---|---|---|---|---|
| 5 | 5 | 5 | 5 | 5 | 5 | 5 | 5 | 5 | 5 | 5 |

| | | | | | | | | | | |
|---|---|---|---|---|---|---|---|---|---|---|
| 5 | | | | | | | | | | |

| | | | | | | | | | | |
|---|---|---|---|---|---|---|---|---|---|---|
| | | | | | | | | | | |

| | | | | | | | | | | |
|---|---|---|---|---|---|---|---|---|---|---|
| | | | | | | | | | | |

Actividad

# EL CIRCULO

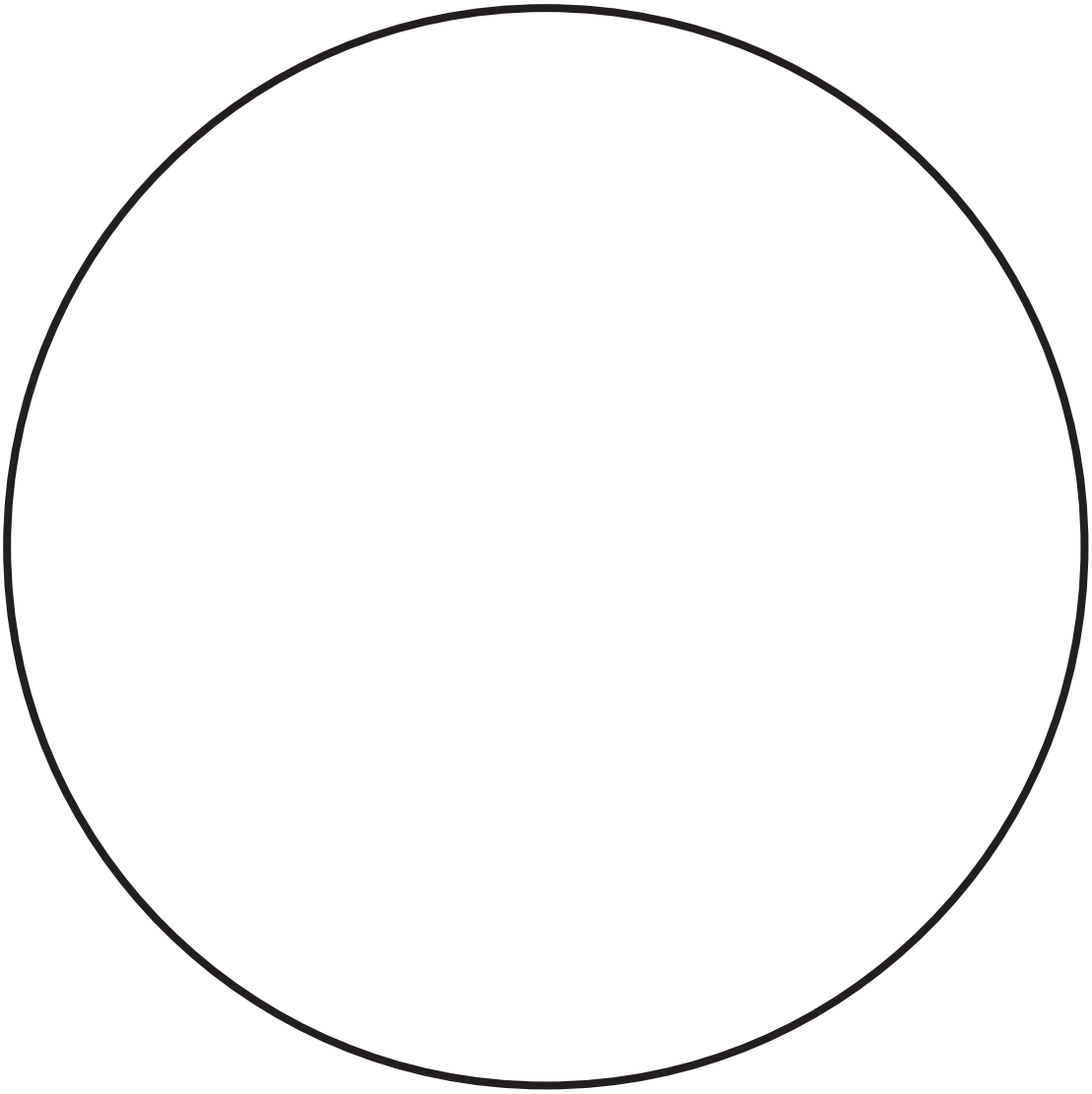

Utilizando la técnica de retorcido pega un cordón de papel crepe color verde en la circunferencia del Círculo.

Actividad

# LIVIANO Y PESADO

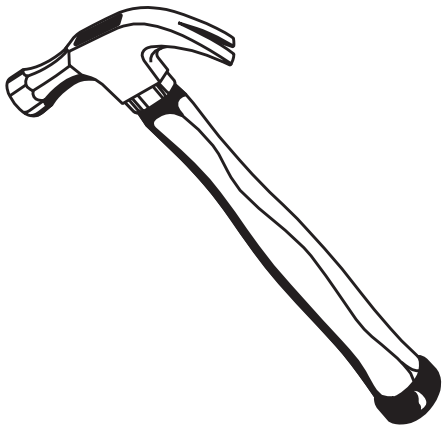

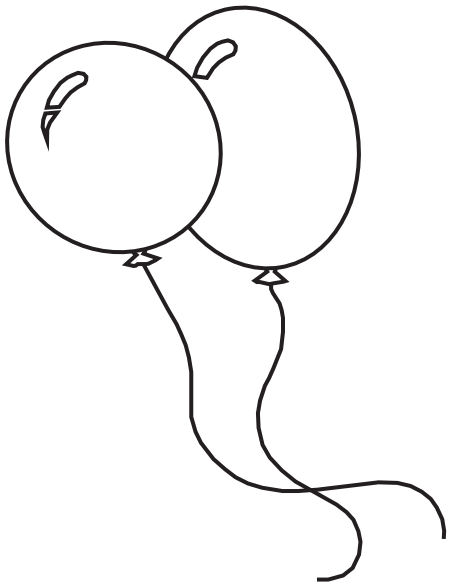

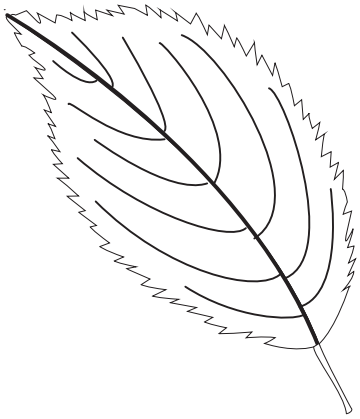

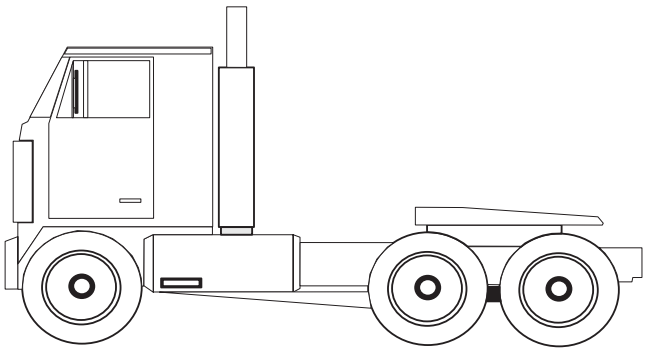

Observa los dibujos, define cuáles tienen más peso y cuales tienen menor peso. Encierra en un círculo los que pesan más y colorea los que pesan menos.

Actividad

# ESCRIBE EL NÚMERO SEIS

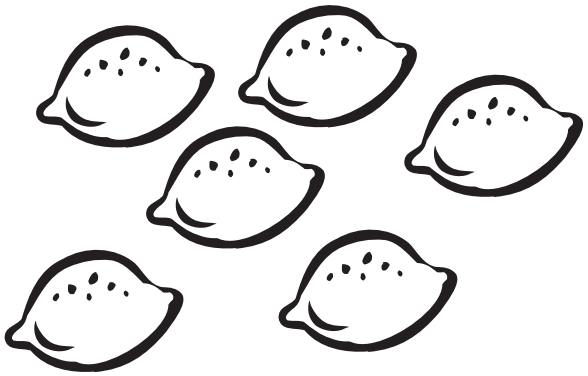

6

Seis

| | | | | | | | | | | |
|---|---|---|---|---|---|---|---|---|---|---|
| 6 | 6 | 6 | 6 | 6 | 6 | 6 | 6 | 6 | 6 | 6 |

| | | | | | | | | | | |
|---|---|---|---|---|---|---|---|---|---|---|
| 6 | | | | | | | | | | |

| | | | | | | | | | | |
|---|---|---|---|---|---|---|---|---|---|---|
| | | | | | | | | | | |

| | | | | | | | | | | |
|---|---|---|---|---|---|---|---|---|---|---|
| | | | | | | | | | | |

Actividad

# El ÓVALO

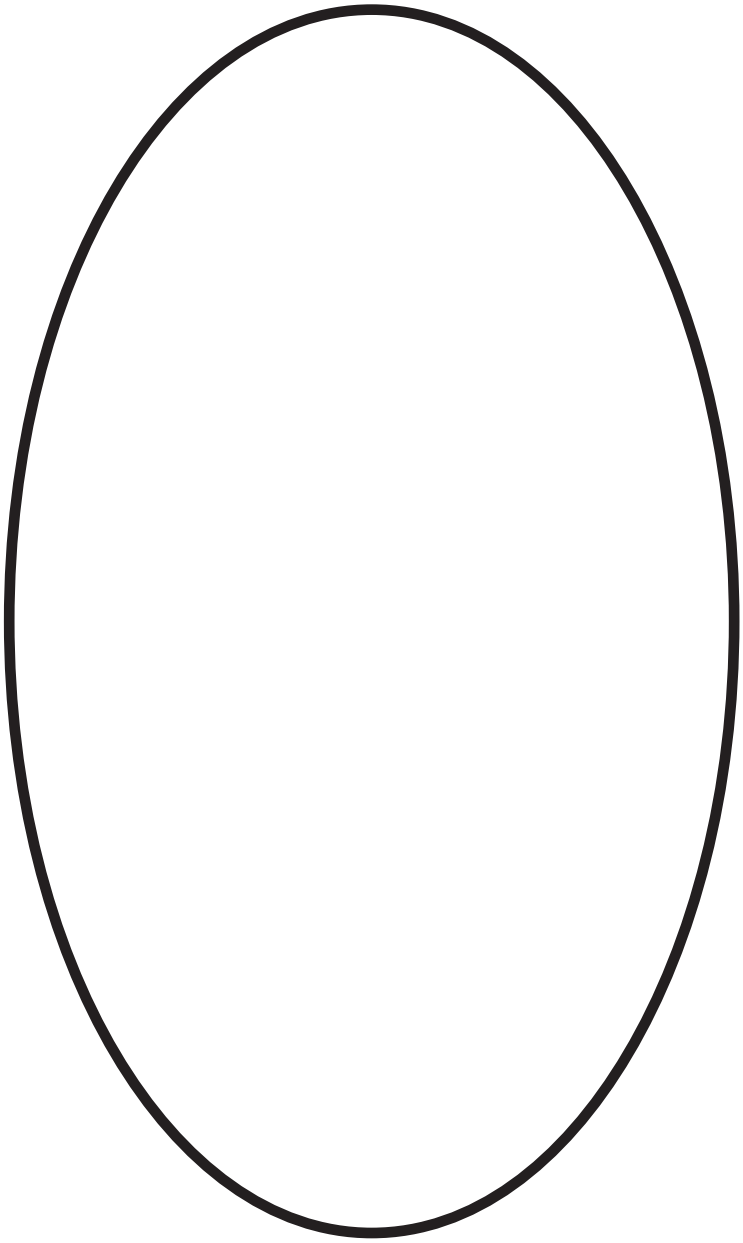

Identifica dentro del aula y en otros materiales objetos de forma ovalada, puntea el interior de la figura del óvalo.

Actividad

# FIGURAS GEOMÉTRICAS

Observa los dibujos, comenta lo que esta cerca de la niña y lo que esta lejos.
Recorta las figuras geométrica y pegalas en la figura de arriba.

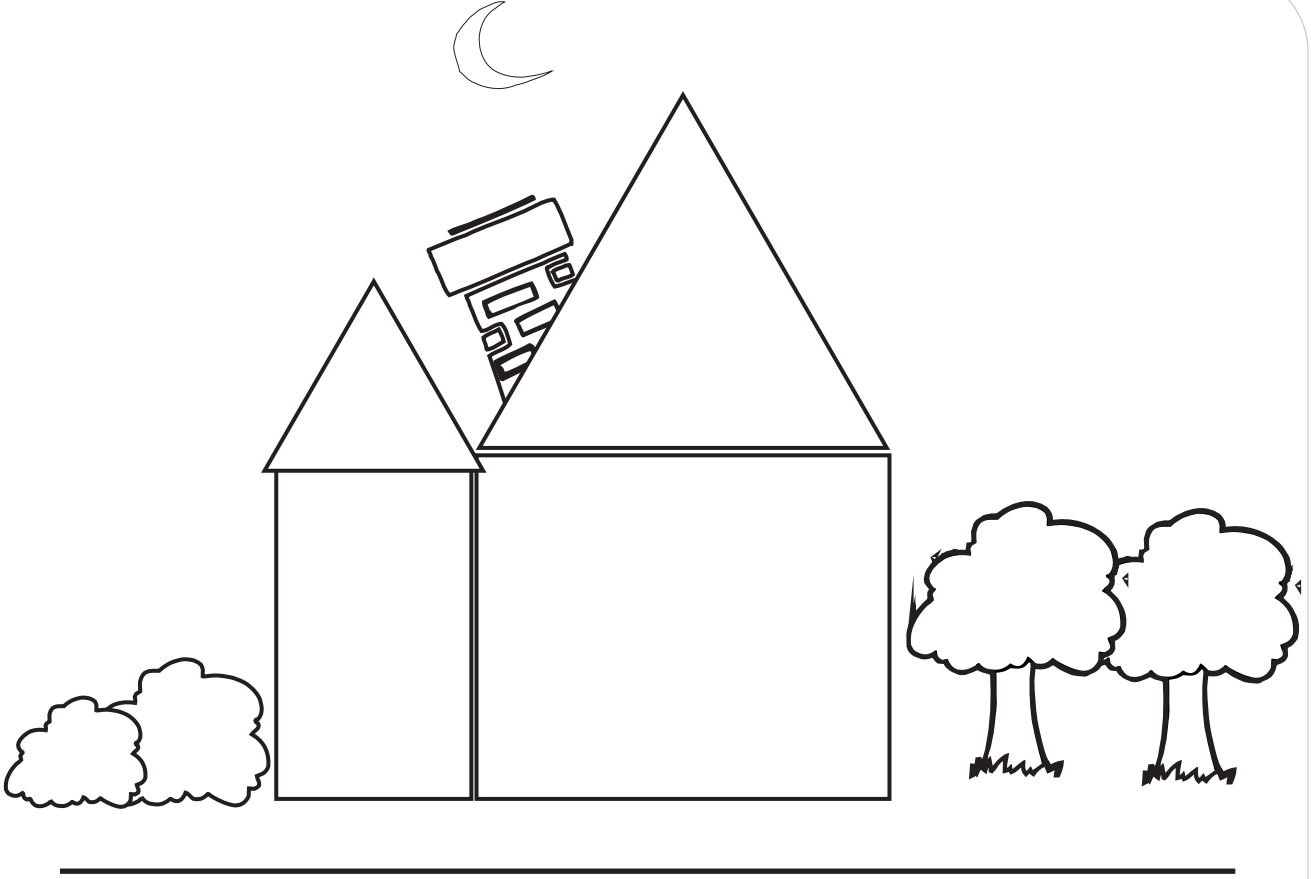

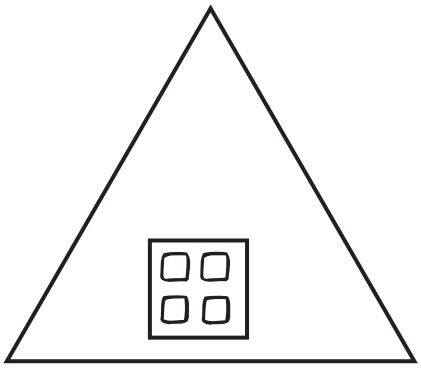

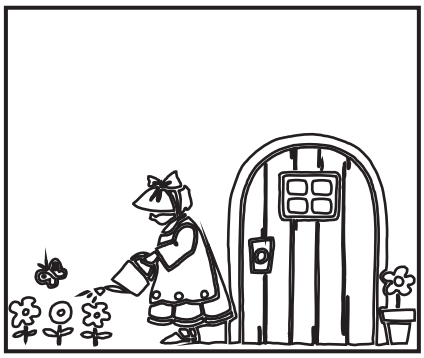

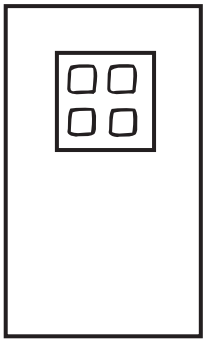

Actividad

# ESCRIBE EL NÚMERO SIETE

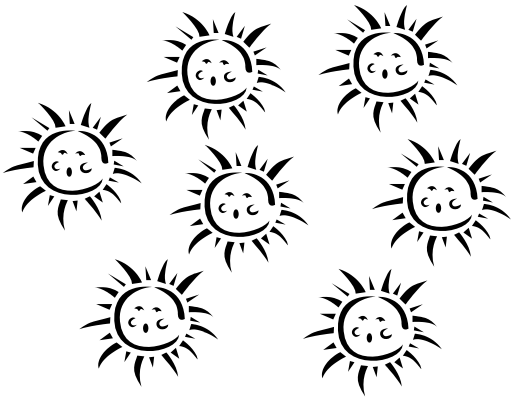

7

Siete

| | | | | | | | | | | |
|---|---|---|---|---|---|---|---|---|---|---|
| 7 | 7 | 7 | 7 | 7 | 7 | 7 | 7 | 7 | 7 | 7 |

| | | | | | | | | | | |
|---|---|---|---|---|---|---|---|---|---|---|
| 7 | | | | | | | | | | |

| | | | | | | | | | | |
|---|---|---|---|---|---|---|---|---|---|---|
| | | | | | | | | | | |

| | | | | | | | | | | |
|---|---|---|---|---|---|---|---|---|---|---|
| | | | | | | | | | | |

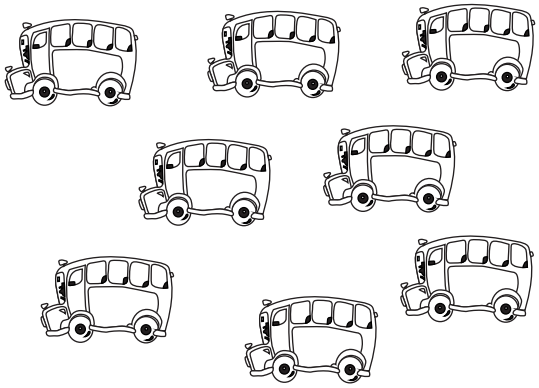

Actividad

# ESCRIBE EL NÚMERO OCHO

8

Ocho

| | | | | | | | | | | |
|---|---|---|---|---|---|---|---|---|---|---|
| 8 | 8 | 8 | 8 | 8 | 8 | 8 | 8 | 8 | 8 | 8 |

| | | | | | | | | | | |
|---|---|---|---|---|---|---|---|---|---|---|
| 8 | | | | | | | | | | |

| | | | | | | | | | | |
|---|---|---|---|---|---|---|---|---|---|---|
| | | | | | | | | | | |

| | | | | | | | | | | |
|---|---|---|---|---|---|---|---|---|---|---|
| | | | | | | | | | | |

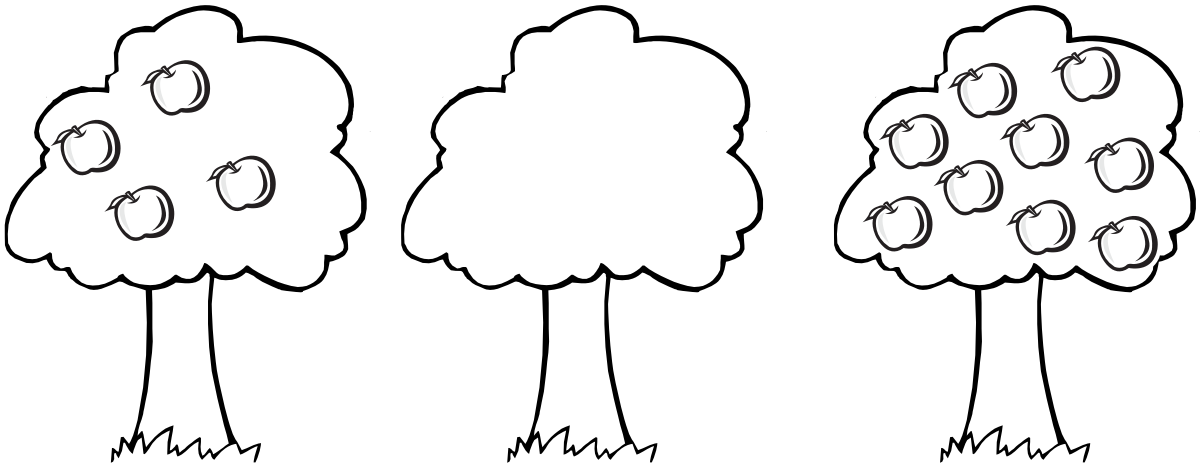

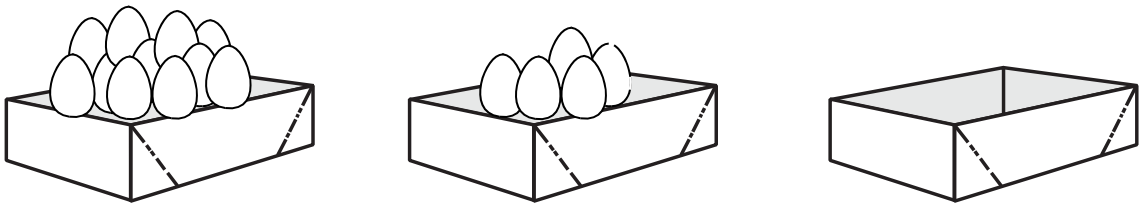

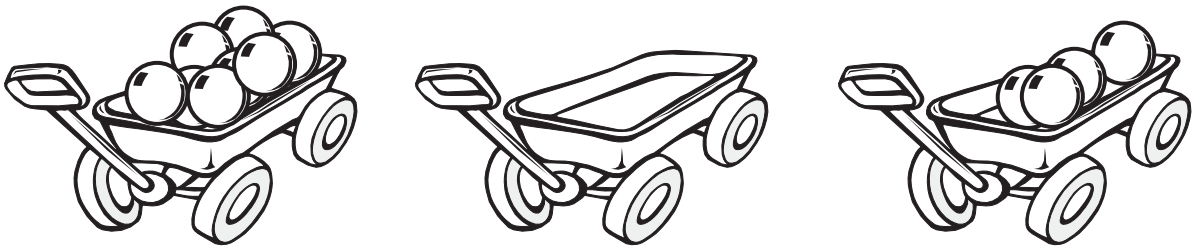

Actividad

# MUCHO, POCO Y NADA

Marca con una X las figuras que están vacías, colorea los que tienen muchos elementos y encierra en un círculo los que tienen pocos elementos.

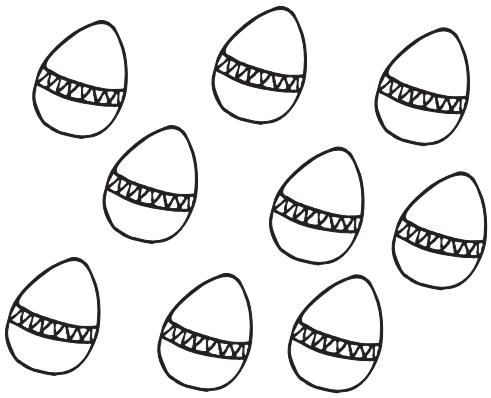

Actividad

# ESCRIBE EL NÚMERO NUEVE

9

Nueve

| | | | | | | | | | | |
|---|---|---|---|---|---|---|---|---|---|---|
| 9 | 9 | 9 | 9 | 9 | 9 | 9 | 9 | 9 | 9 | 9 |

| | | | | | | | | | | |
|---|---|---|---|---|---|---|---|---|---|---|
| 9 | | | | | | | | | | |

| | | | | | | | | | | |
|---|---|---|---|---|---|---|---|---|---|---|
| | | | | | | | | | | |

| | | | | | | | | | | |
|---|---|---|---|---|---|---|---|---|---|---|
| | | | | | | | | | | |

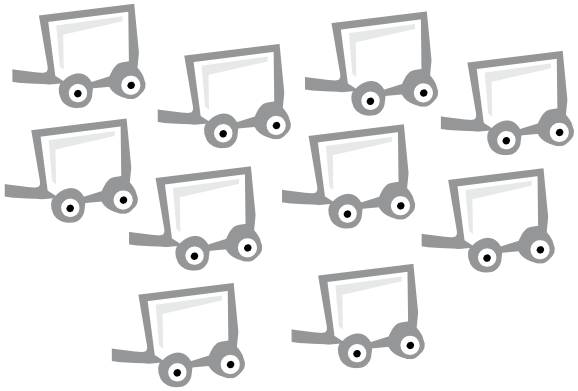

Actividad

# ESCRIBE EL NÚMERO DIEZ

10 Diez

| | | | | | | | | | | |
|---|---|---|---|---|---|---|---|---|---|---|
| 10 | 10 | 10 | 10 | 10 | 10 | 10 | 10 | 10 | 10 | 10 |

| | | | | | | | | | | |
|---|---|---|---|---|---|---|---|---|---|---|
| 10 | | | | | | | | | | |

| | | | | | | | | | | |
|---|---|---|---|---|---|---|---|---|---|---|
| | | | | | | | | | | |

| | | | | | | | | | | |
|---|---|---|---|---|---|---|---|---|---|---|
| | | | | | | | | | | |

Actividad

# MÁS QUE, MENOS QUE.

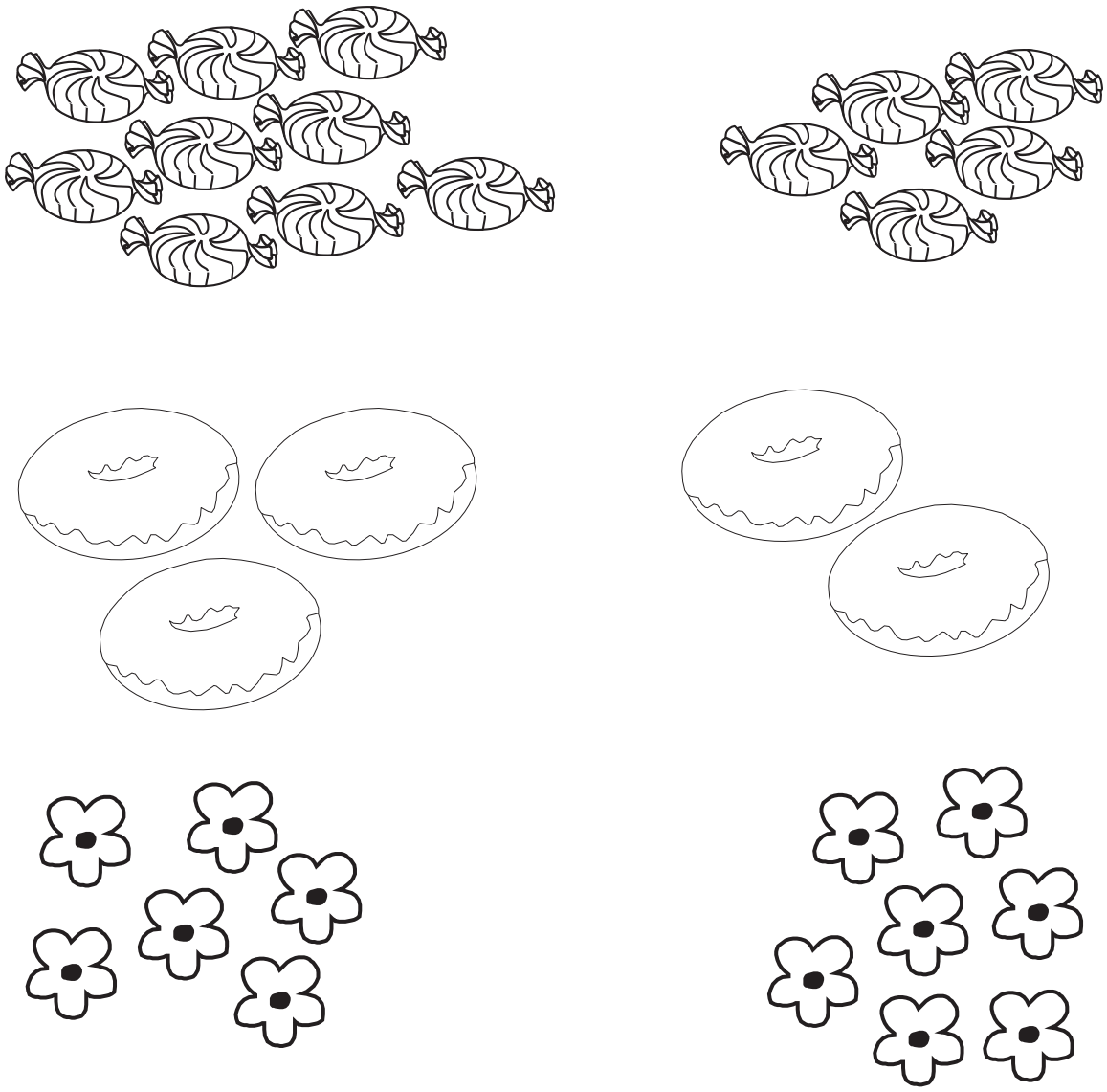

Cuenta los elementos de cada conjunto, colorea los que tienen más elementos.

Actividad

# ESCRIBE EL NÚMERO ONCE

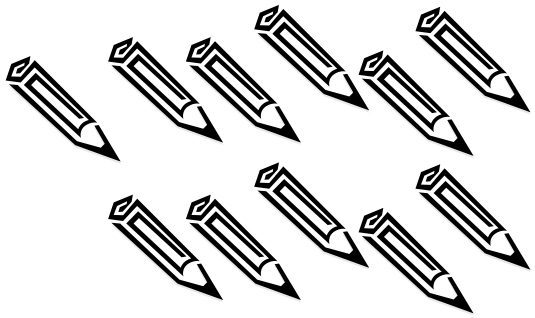

11

Once

| | | | | | | | | | | |
|---|---|---|---|---|---|---|---|---|---|---|
| 11 | 11 | 11 | 11 | 11 | 11 | 11 | 11 | 11 | 11 | 11 |

| | | | | | | | | | | |
|---|---|---|---|---|---|---|---|---|---|---|
| 11 | | | | | | | | | | |

| | | | | | | | | | | |
|---|---|---|---|---|---|---|---|---|---|---|
| | | | | | | | | | | |

| | | | | | | | | | | |
|---|---|---|---|---|---|---|---|---|---|---|
| | | | | | | | | | | |

Actividad

# LA MONEDA NACIONAL

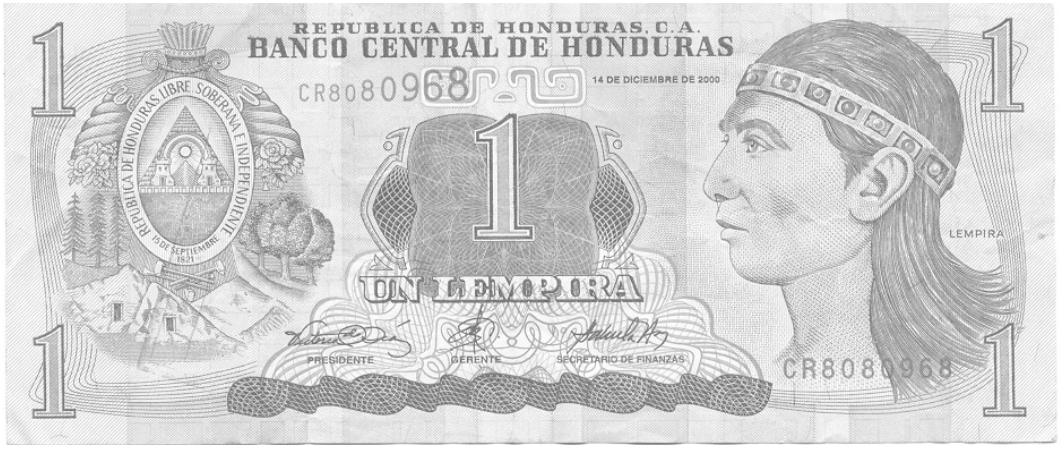

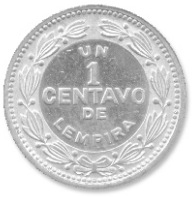

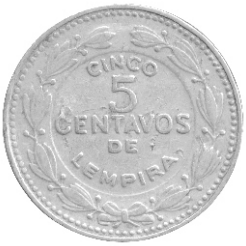

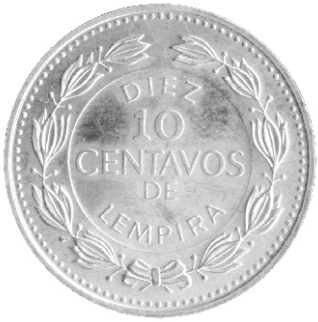

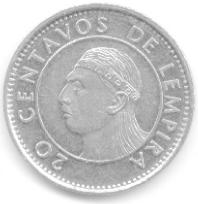

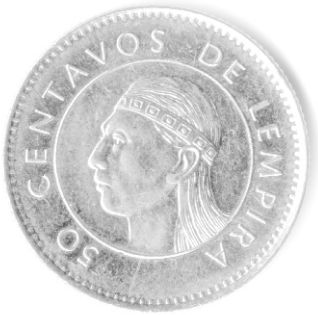

Reconoce las monedas de circulación nacional y menciona su orden de mayor a menor valor.

Actividad

# ABIERTO Y CERRADO

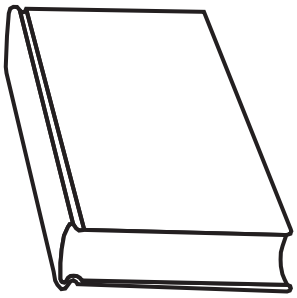

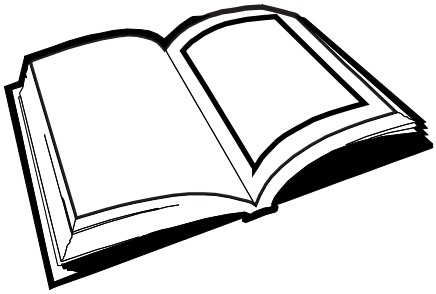

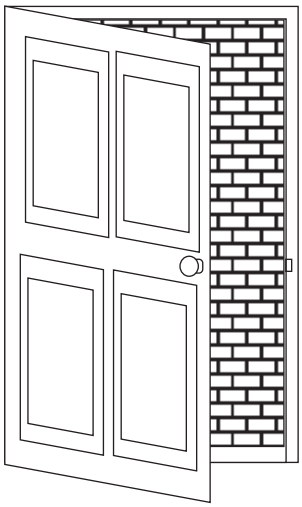

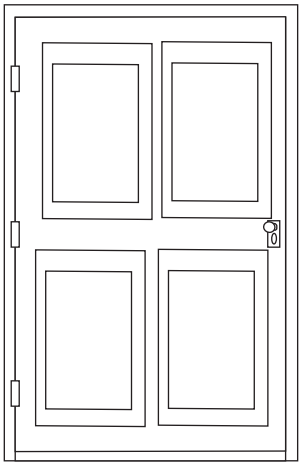

Identifica el concepto de abierto y cerrado en las figuras. Encierra en un círculo las figuras que están abiertas.

Actividad

# ESCRIBE EL NÚMERO DOCE

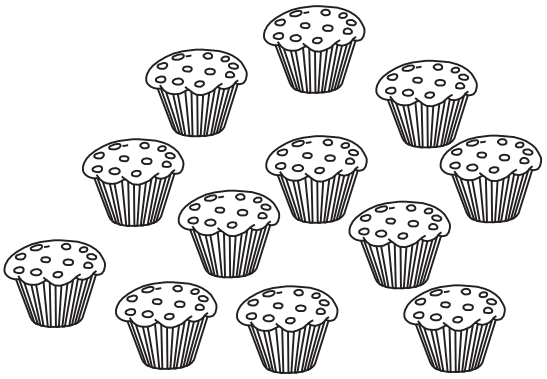

12 **Doce**

| | | | | | | | | | | |
|---|---|---|---|---|---|---|---|---|---|---|
| 12 | 12 | 12 | 12 | 12 | 12 | 12 | 12 | 12 | 12 | 12 |

| | | | | | | | | | | |
|---|---|---|---|---|---|---|---|---|---|---|
| 12 | | | | | | | | | | |

| | | | | | | | | | | |
|---|---|---|---|---|---|---|---|---|---|---|
| | | | | | | | | | | |

| | | | | | | | | | | |
|---|---|---|---|---|---|---|---|---|---|---|
| | | | | | | | | | | |

# FRACCIONES

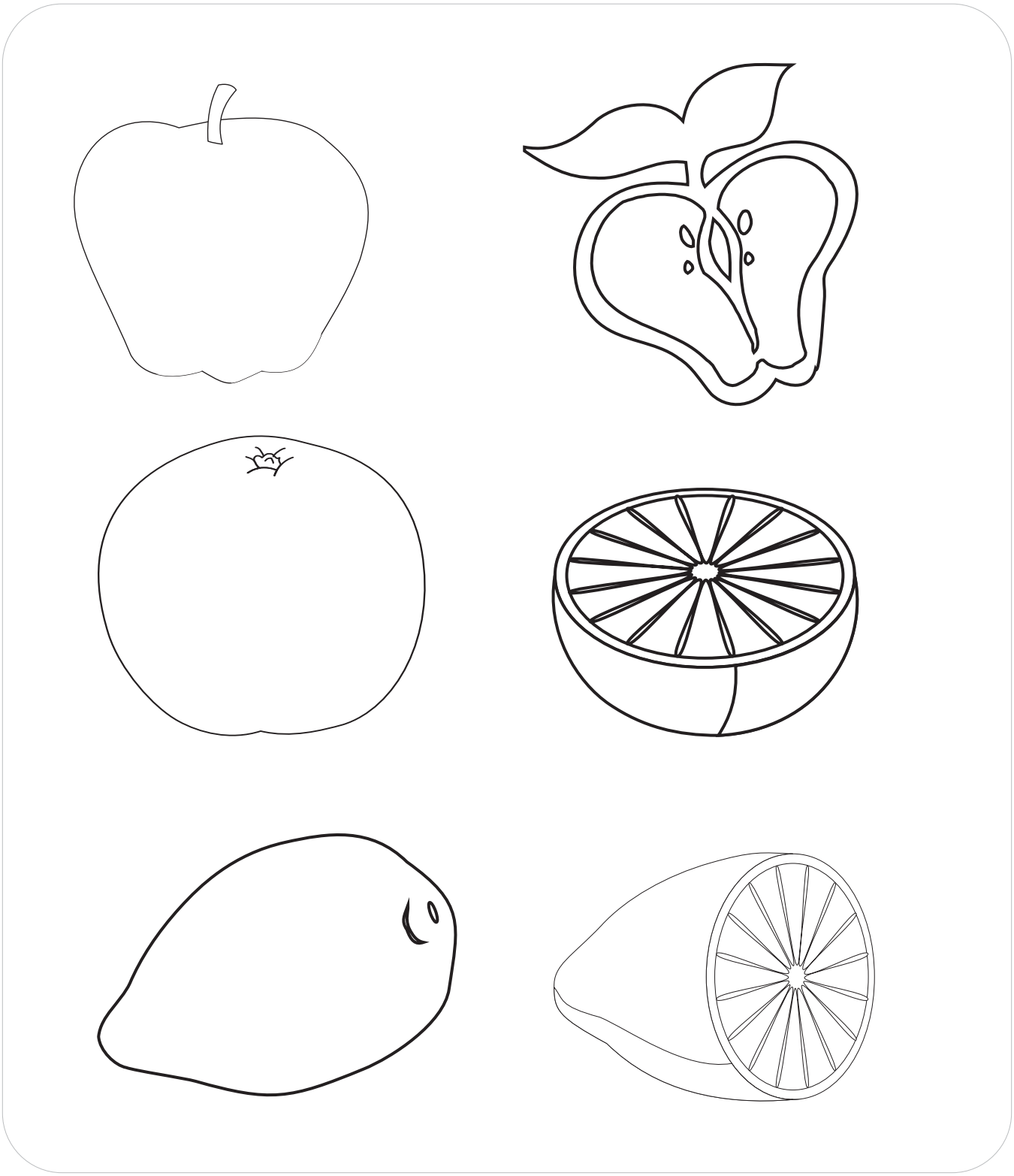

Observa las figuras y colorea las  enteras.

# FRACCIONES

Observa y comenta que indica cada figura. Colorea lo que indica la fracción.

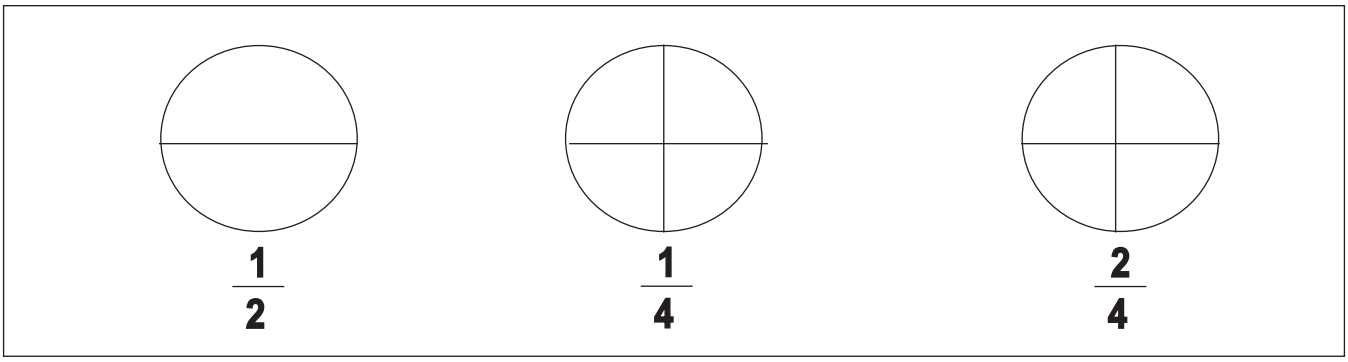


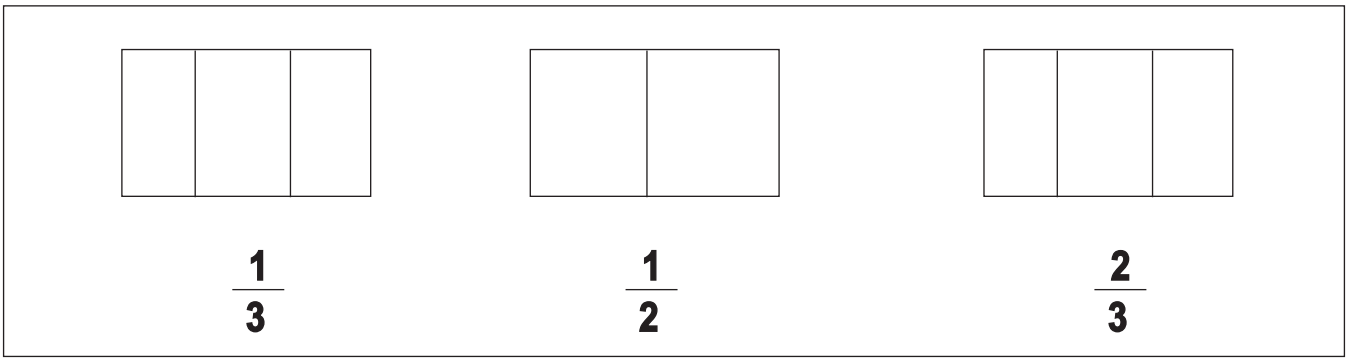


Divide las figuras según las fracciones qué se te indique.

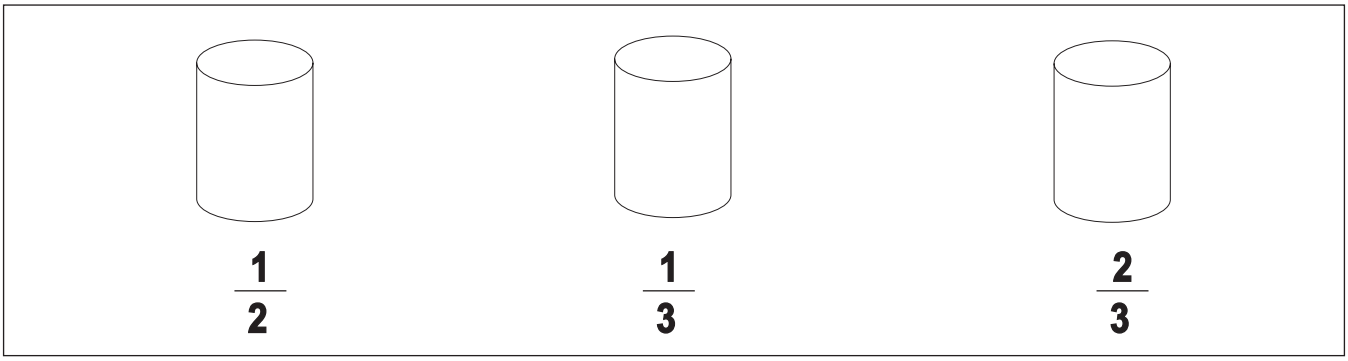


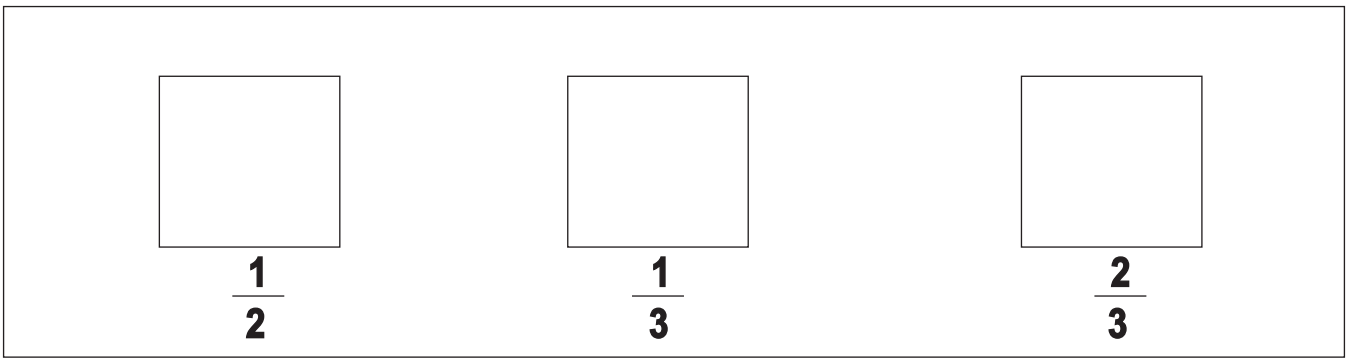

Actividad

# ESCRIBE EL NÚMERO TRECE

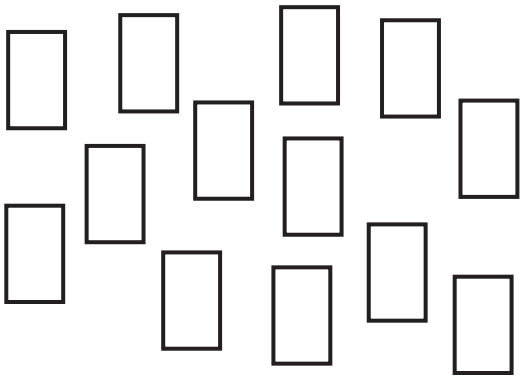

13 Trece

| | | | | | | | | | | |
|---|---|---|---|---|---|---|---|---|---|---|
| 13 | 13 | 13 | 13 | 13 | 13 | 13 | 13 | 13 | 13 | 13 |

| | | | | | | | | | | |
|---|---|---|---|---|---|---|---|---|---|---|
| 13 | | | | | | | | | | |

| | | | | | | | | | | |
|---|---|---|---|---|---|---|---|---|---|---|
| | | | | | | | | | | |

| | | | | | | | | | | |
|---|---|---|---|---|---|---|---|---|---|---|
| | | | | | | | | | | |

Actividad

# ORDENA DE MAYOR A MENOR

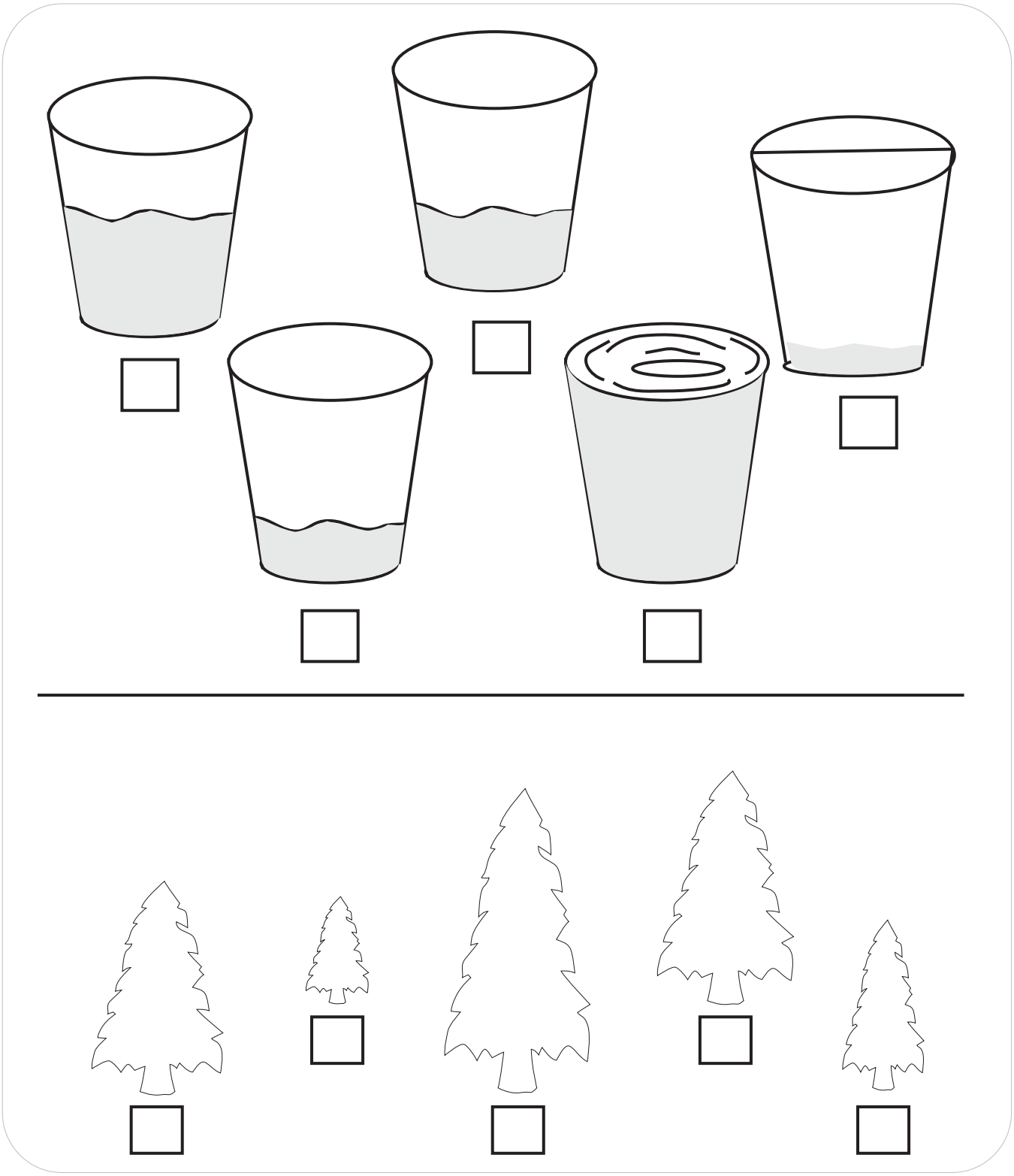

En los recuadros que aparecen debajo de cada figura, escribir el número de acuerdo al orden de mayor a menor.

# TAMAÑO

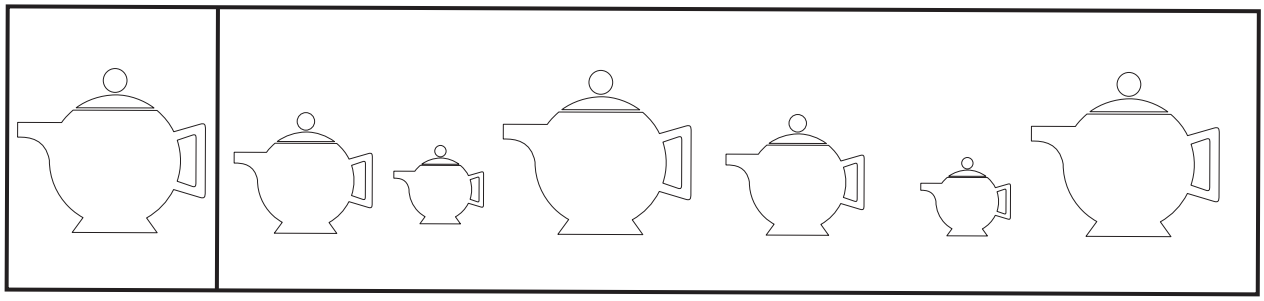

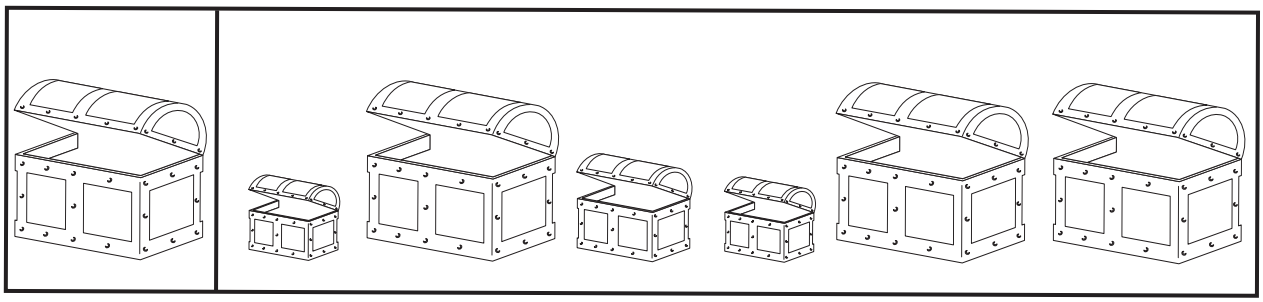

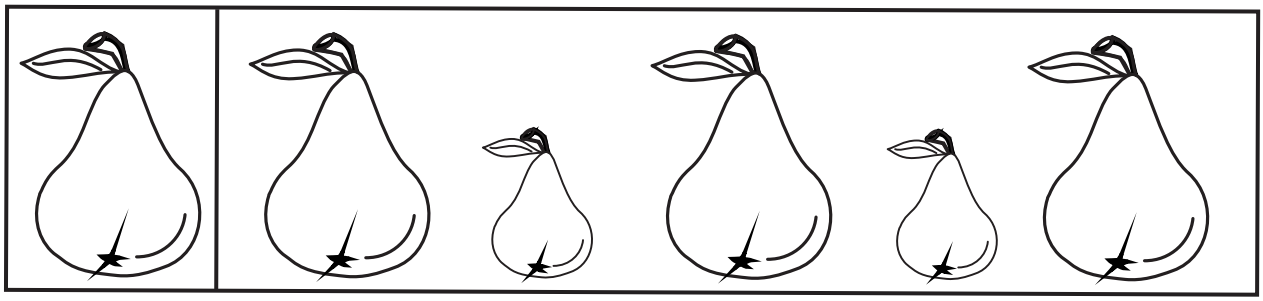

Observa las figuras, colorea las que tienen el mismo tamaño que la primera.

Actividad

# TRAZA EL NÚMERO CATORCE

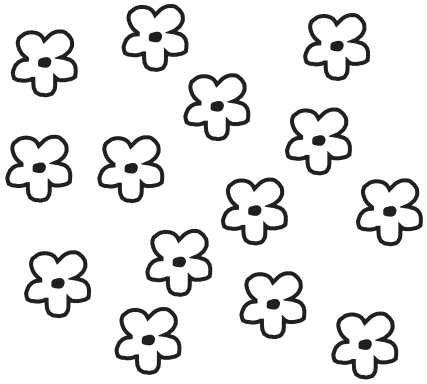

14 Catorce

| | | | | | | | | | | |
|---|---|---|---|---|---|---|---|---|---|---|
| 14 | 14 | 14 | 14 | 14 | 14 | 14 | 14 | 14 | 14 | 14 |

| | | | | | | | | | | |
|---|---|---|---|---|---|---|---|---|---|---|
| 14 | | | | | | | | | | |

| | | | | | | | | | | |
|---|---|---|---|---|---|---|---|---|---|---|
| | | | | | | | | | | |

| | | | | | | | | | | |
|---|---|---|---|---|---|---|---|---|---|---|
| | | | | | | | | | | |

Actividad

# ESCRIBE EL NÚMERO QUINCE

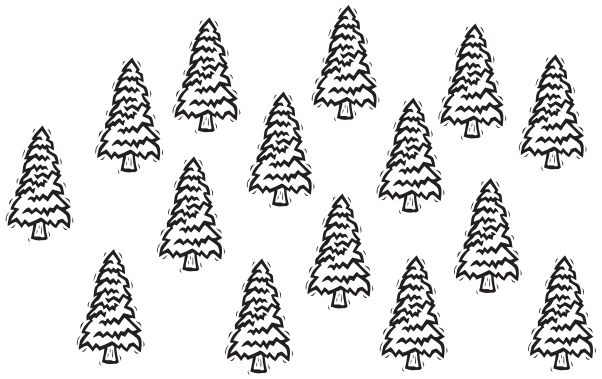

15 Quince

| | | | | | | | | | | |
|---|---|---|---|---|---|---|---|---|---|---|
| 15 | 15 | 15 | 15 | 15 | 15 | 15 | 15 | 15 | 15 | 15 |

| | | | | | | | | | | |
|---|---|---|---|---|---|---|---|---|---|---|
| 15 | | | | | | | | | | |

| | | | | | | | | | | |
|---|---|---|---|---|---|---|---|---|---|---|
| | | | | | | | | | | |

| | | | | | | | | | | |
|---|---|---|---|---|---|---|---|---|---|---|
| | | | | | | | | | | |

Actividad

# RECONOCIENDO FORMAS

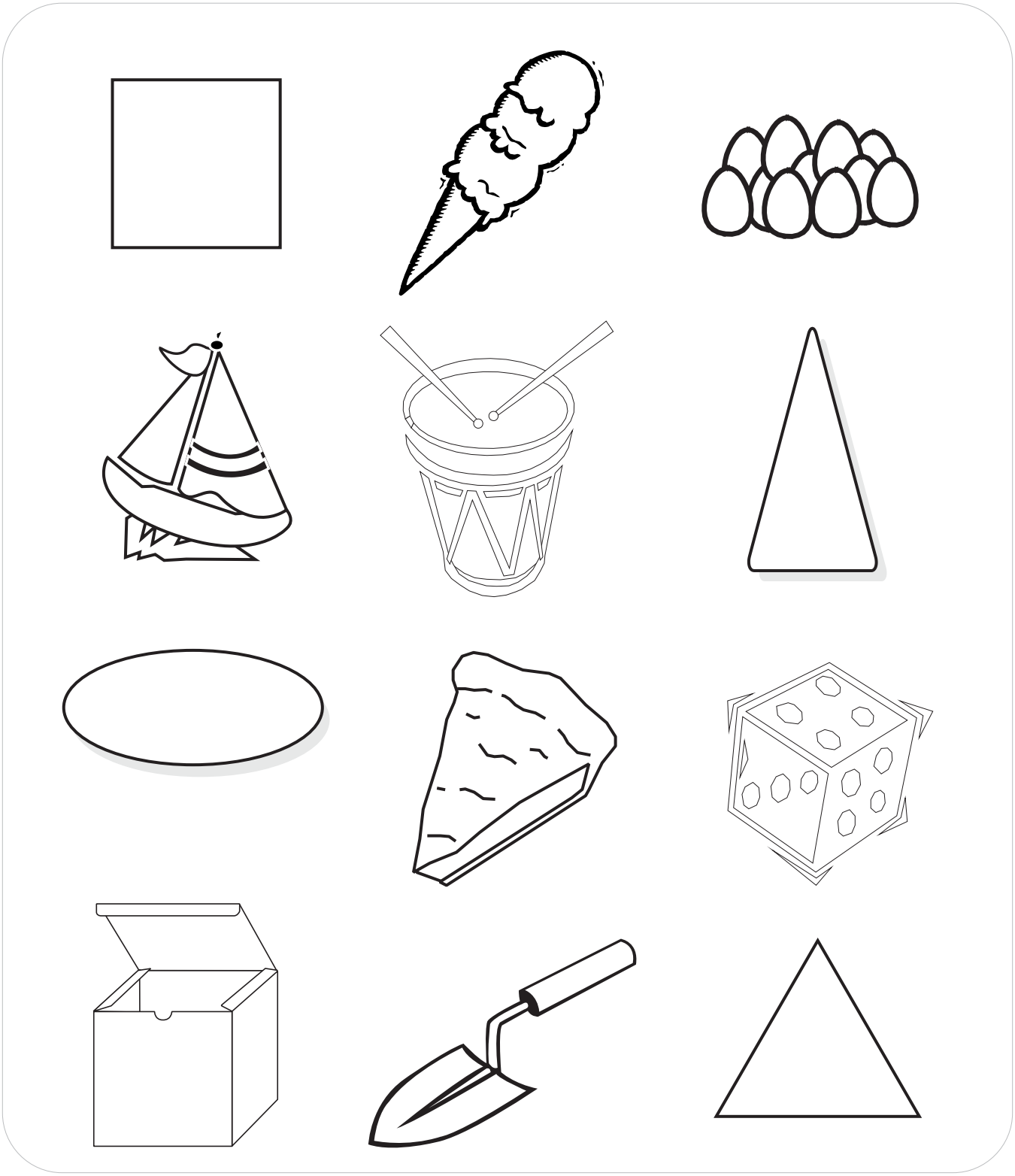

Pinta las figuras geométricas.

# El CILINDRO

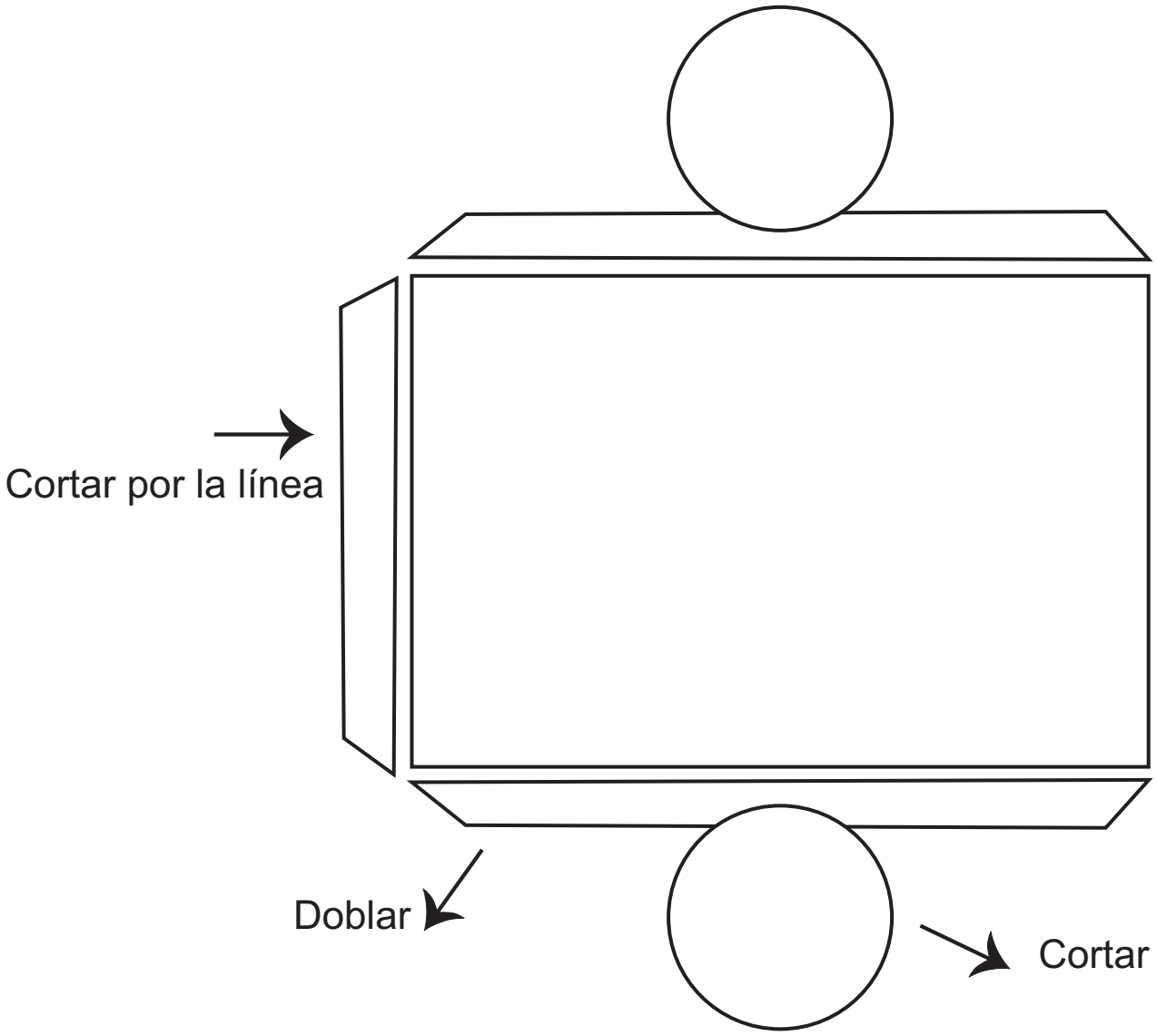

Recorta la figura y construye un cilindro.

Actividad

# SÓLIDOS GEOMÉTRICOS

Colorea de diferente color las figuras de sólidos geométricos.

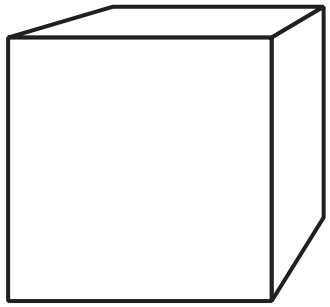

Cubo

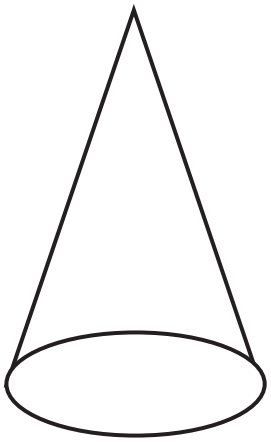

Cono

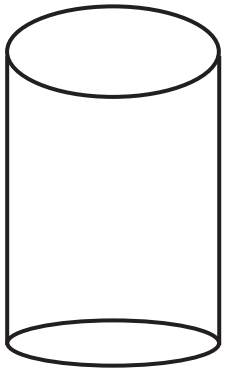

Cilíndro

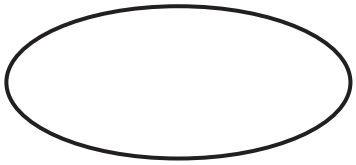

Óvalo

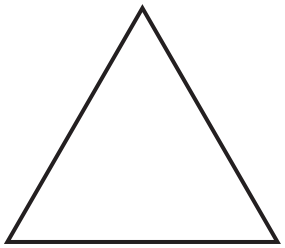

Triángulo

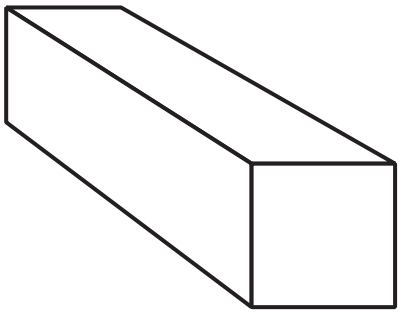

Prisma

Actividad

# COMPLETACIÓN

Observa  y completa la secuencia trazando el número que hace falta.

| | | | | | |
|---|---|---|---|---|---|
| 0 | 1 | | 3 | | 5 |
| 6 | | 8 | | 10 | |
| 12 | | 14 | 15 | | |
| | 1 | | 3 | | 5 |
| 6 | | 8 | | 10 | |
| 12 | | 14 | 15 | | |

Actividad

# CORRESPONDENCIA

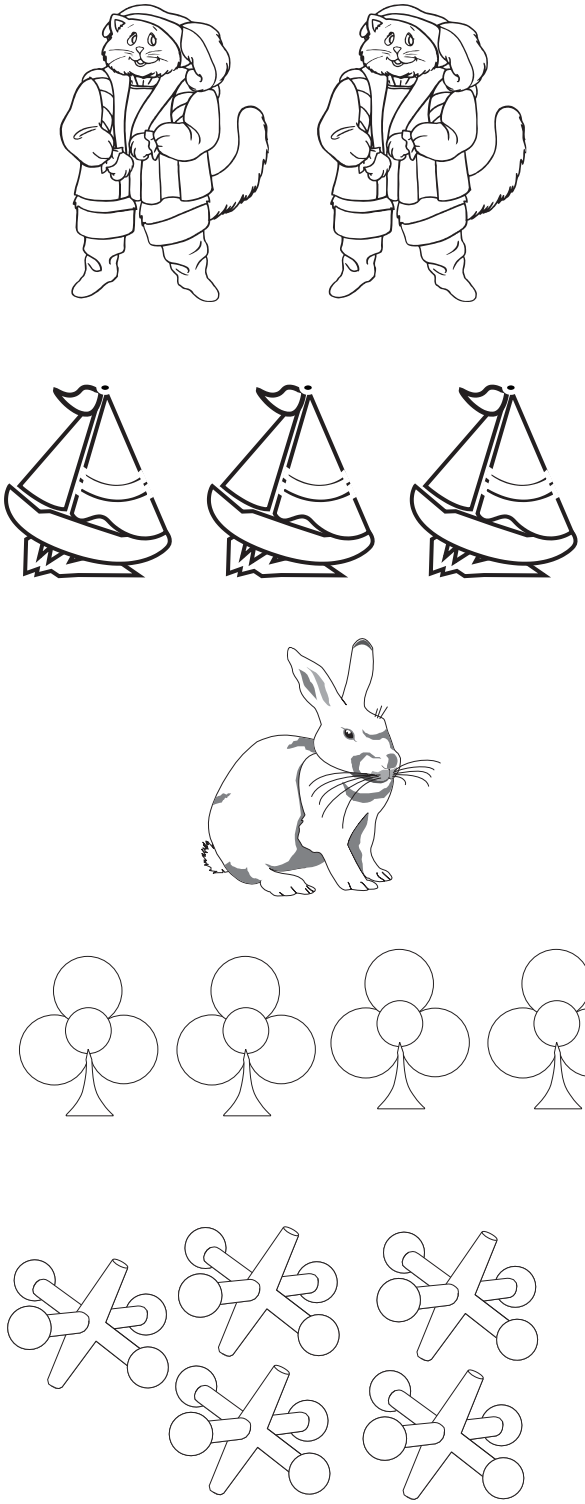

Une con una línea cada conjunto de figuras con el número que corresponde.

5

4

3

2

1

Actividad

# CORRESPONDENCIA

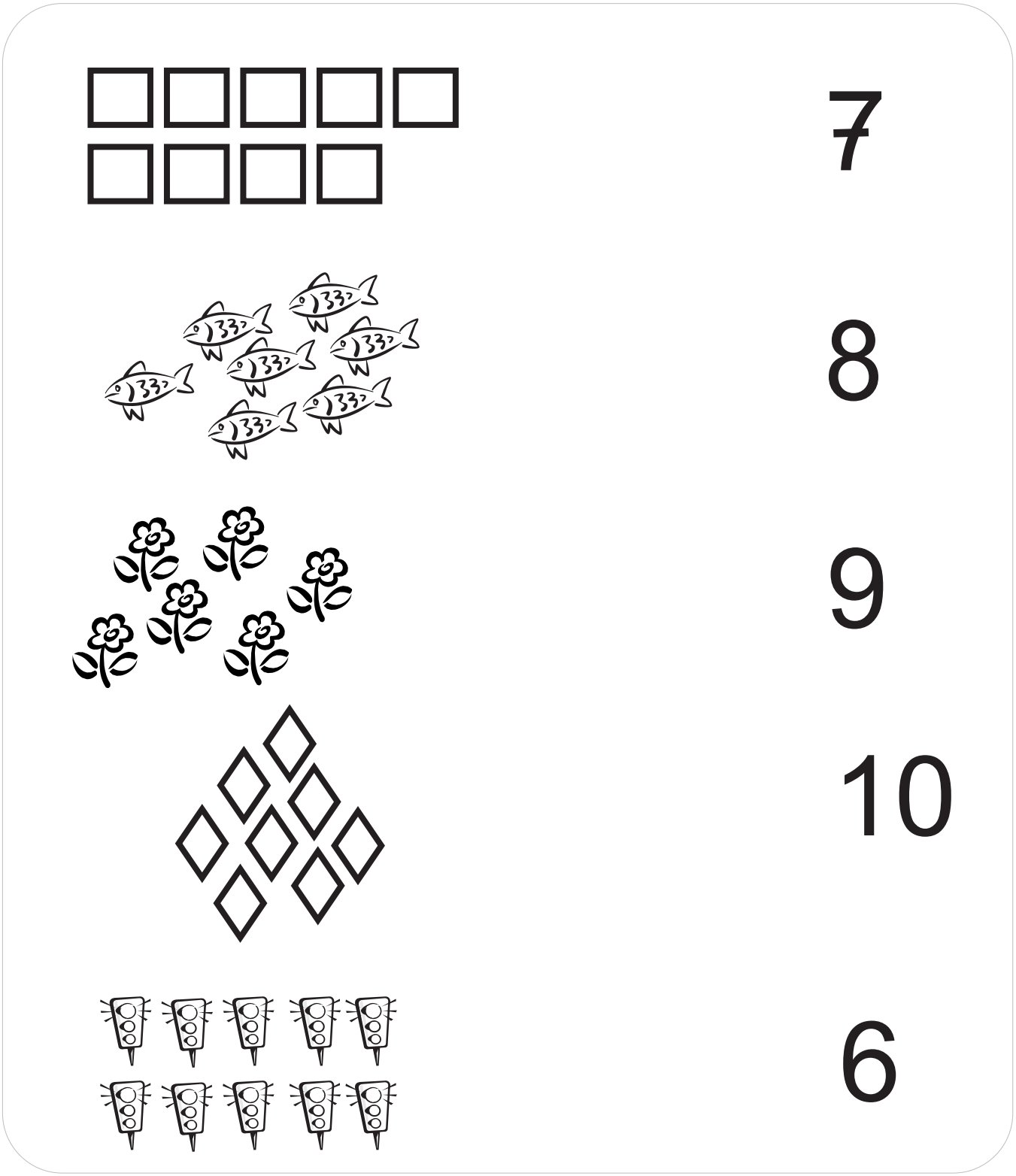

Une con una línea cada conjunto de figuras con el número que corresponde.

# CUENTA

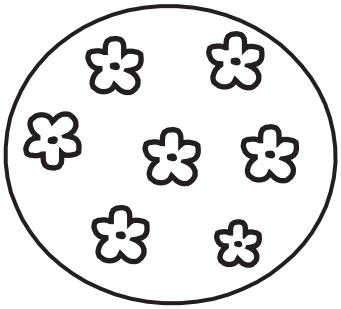

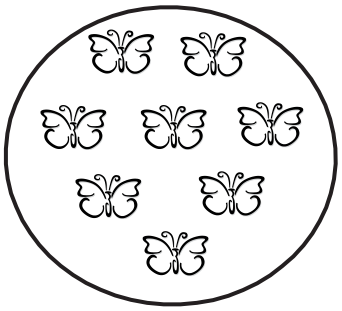

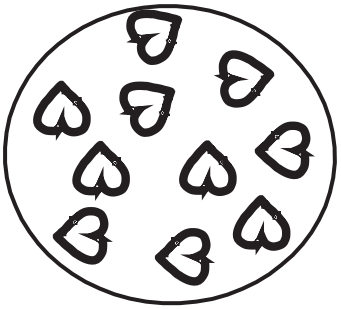

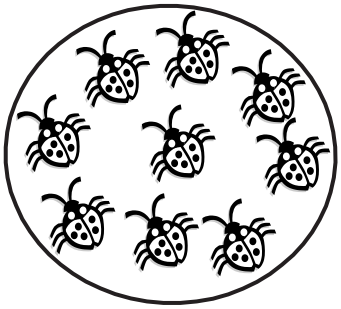

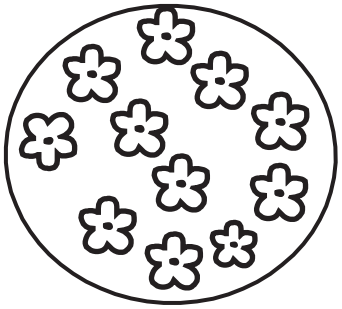

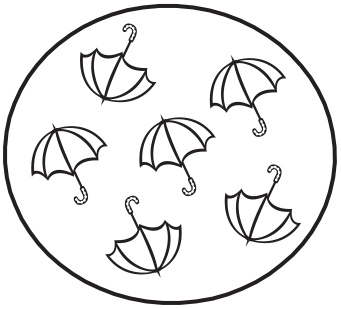

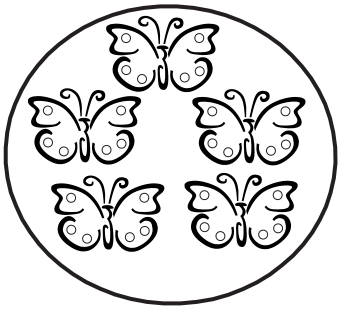

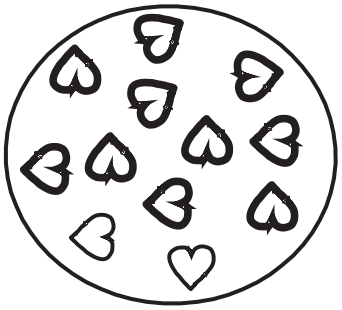

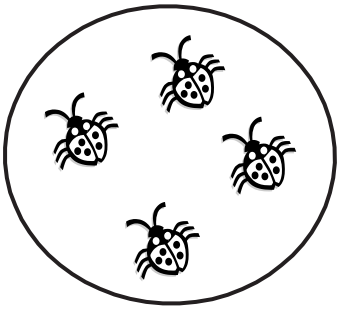

Cuenta los elementos de cada conjunto de figuras  y escribe en el recuadro el número correspondiente.

# CUENTA

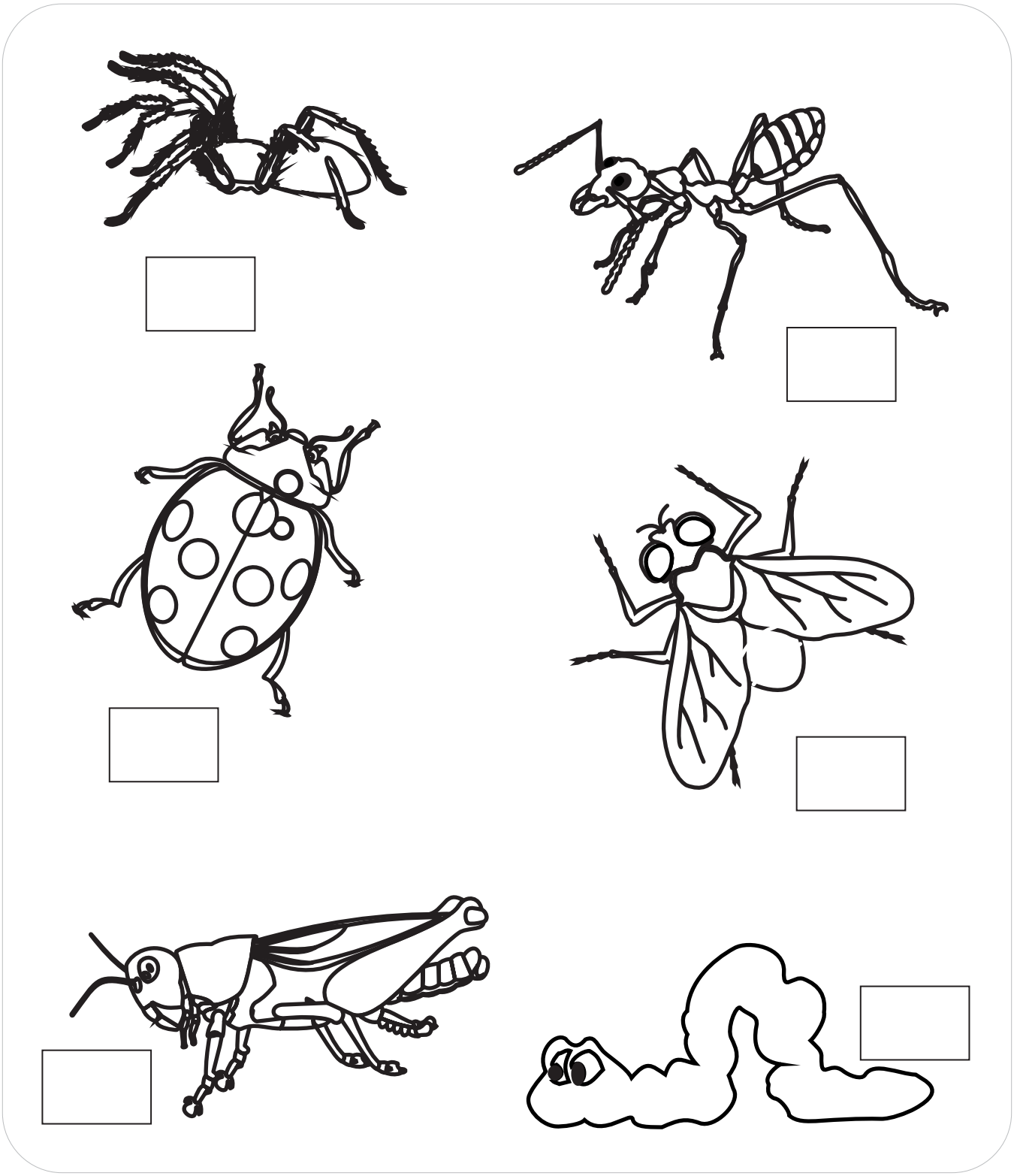

Observa y escribe cuantas patas tiene cada insecto.

# CUENTA

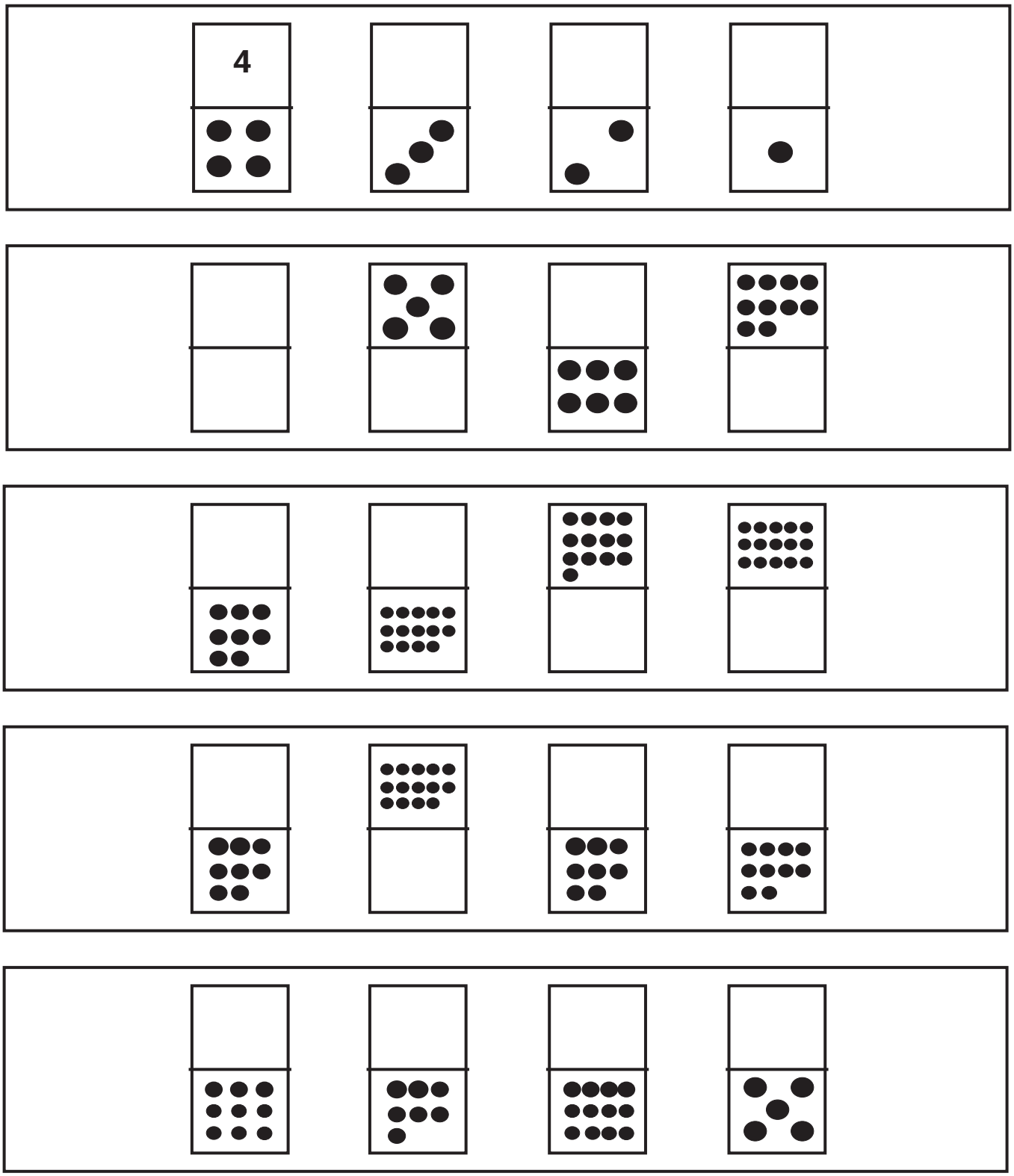

Observa el domino, cuenta los puntos negros y escribe el número en la parte vacía de la figura.

Actividad

# LABERINTO DE CANTIDADES

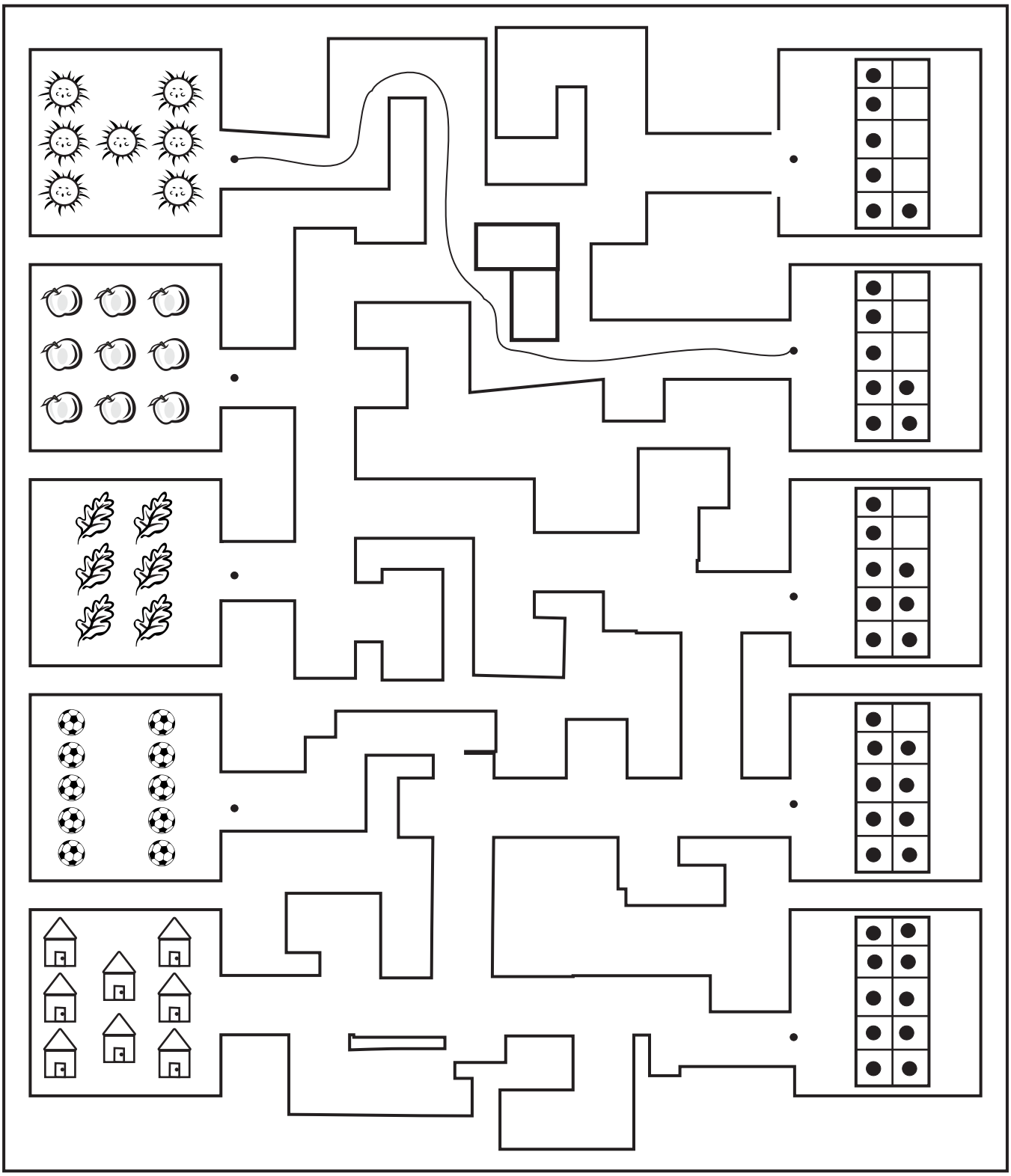

Traza el camino que lleva a la misma cantidad de elementos.Igual al ejemplo.

# CUENTA

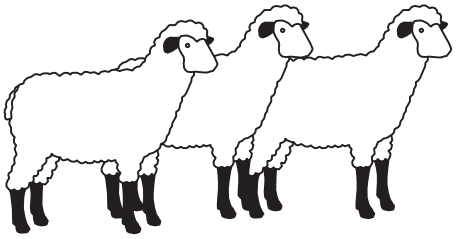

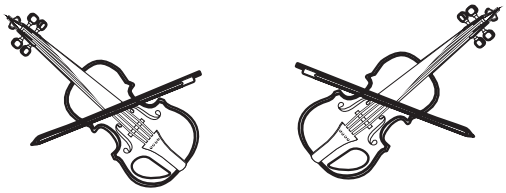

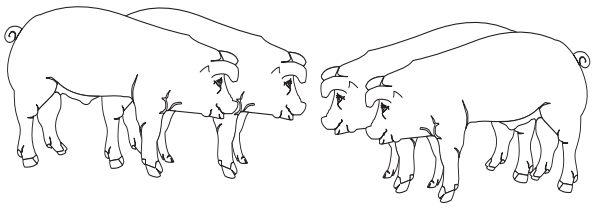

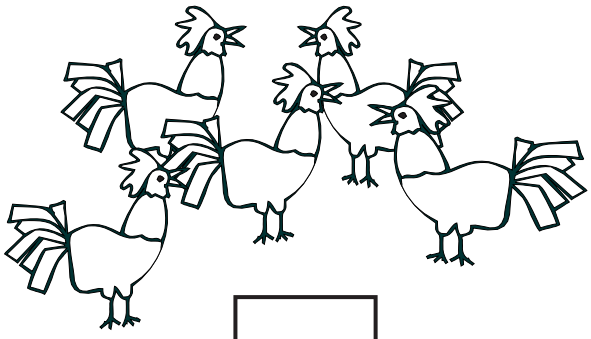

Observa y cuenta los dibujos, anota en el recuadro el número según la cantidad de elementos.

# IGUALDAD

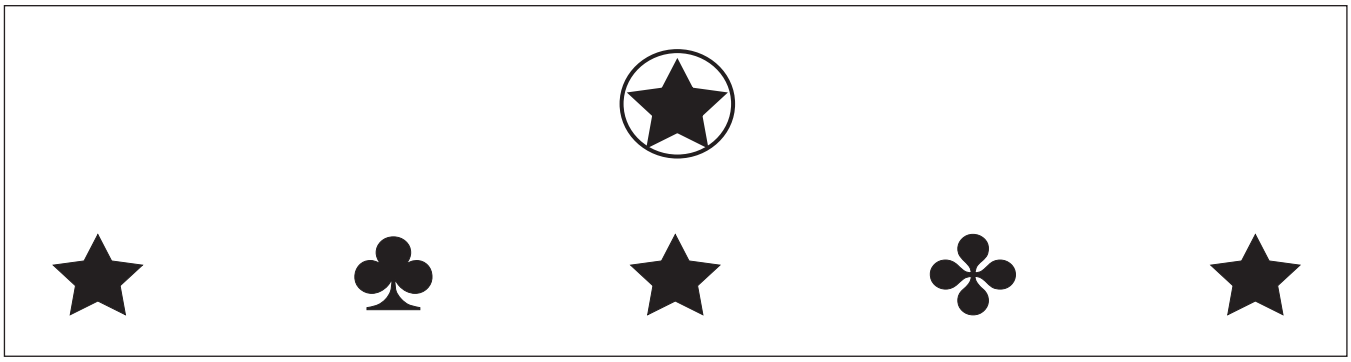

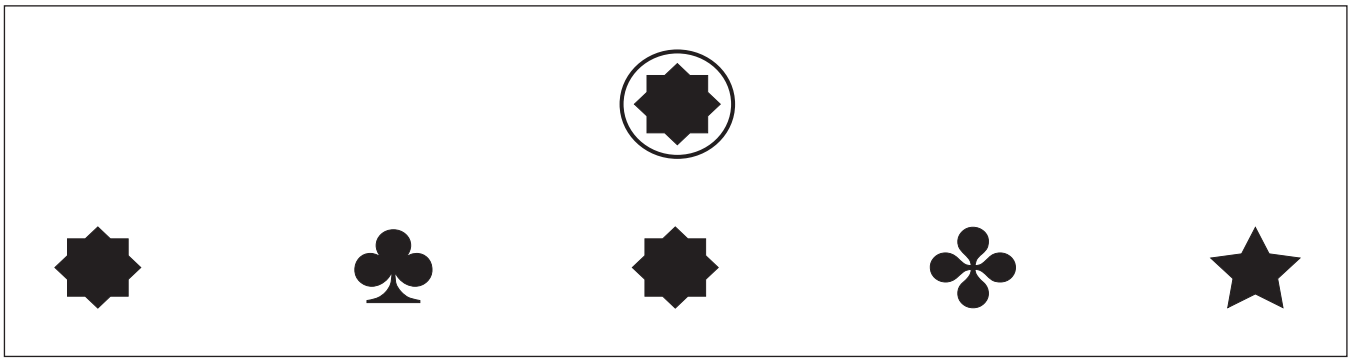

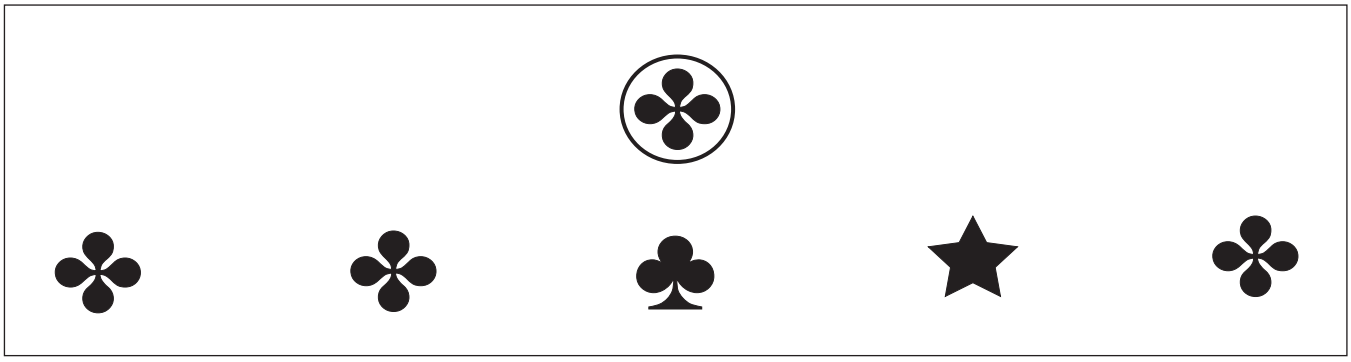

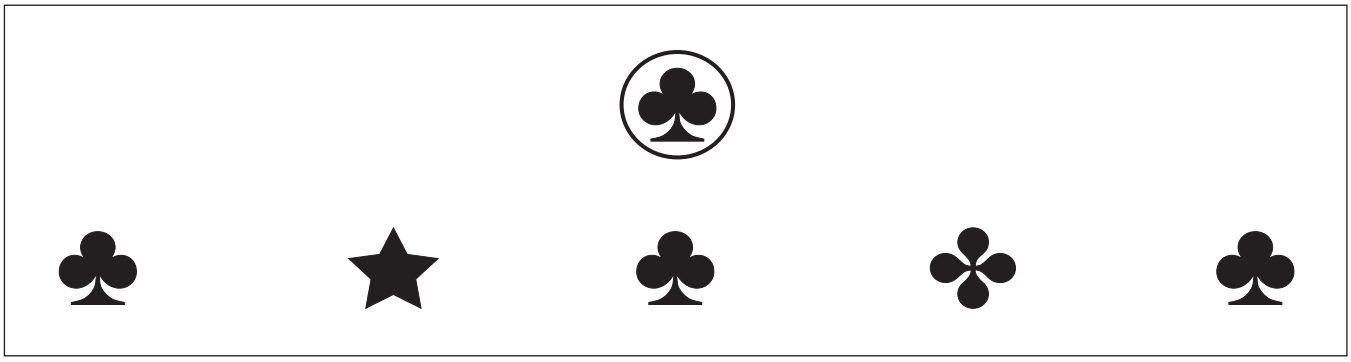

Encierra en un círculo las figuras iguales que aparecen en cada recuadro, según el ejemplo.

Actividad

# INTRODUCCIÓN AL CÁLCULO

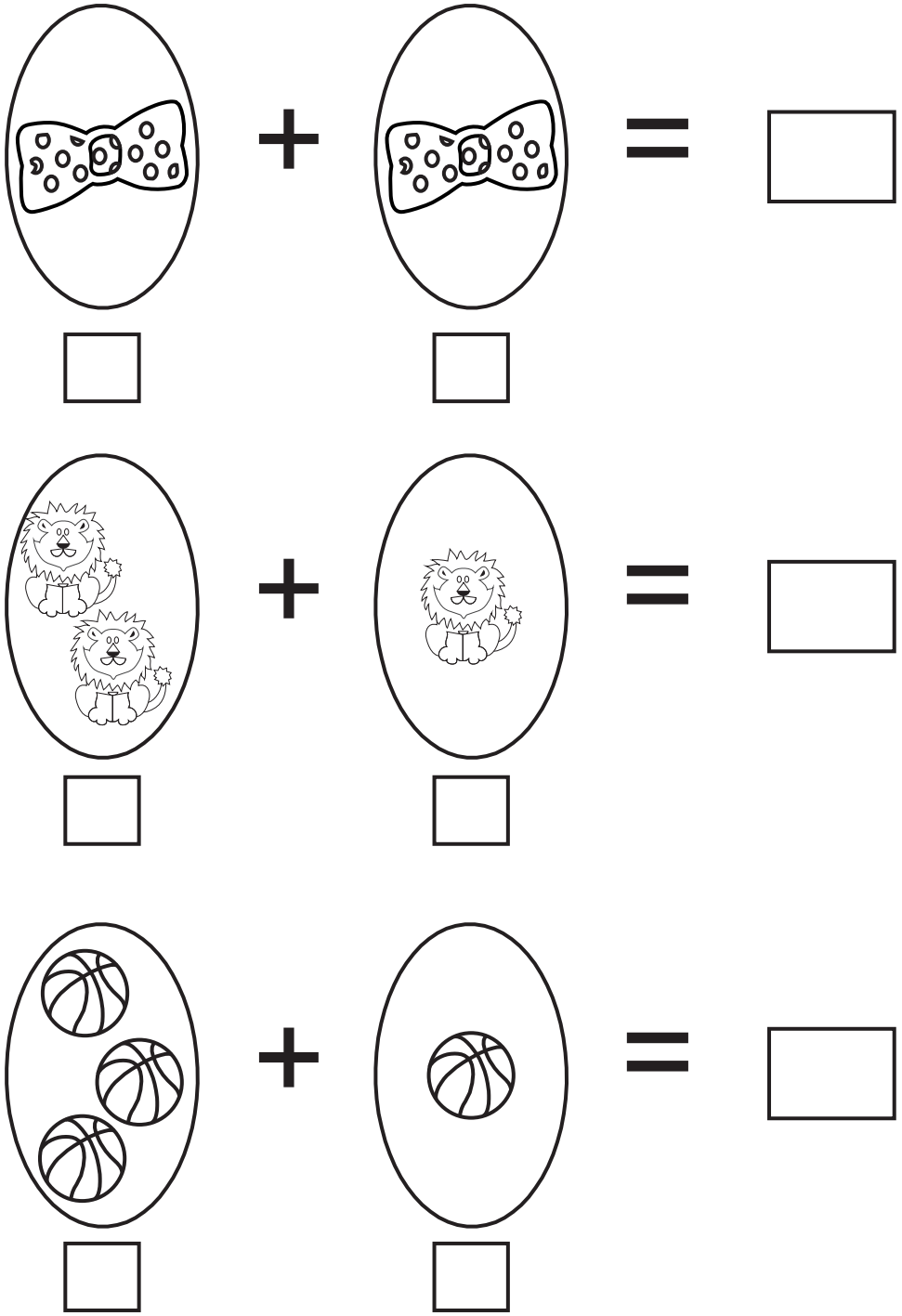

- Cuenta los elementos que tiene cada conjunto de figuras. Escribe el número de elementos en el recuadro de abajo.
- Escribe el total de elementos en el recuadro del lado derecho

Actividad

# IZQUIERDA - DERECHA

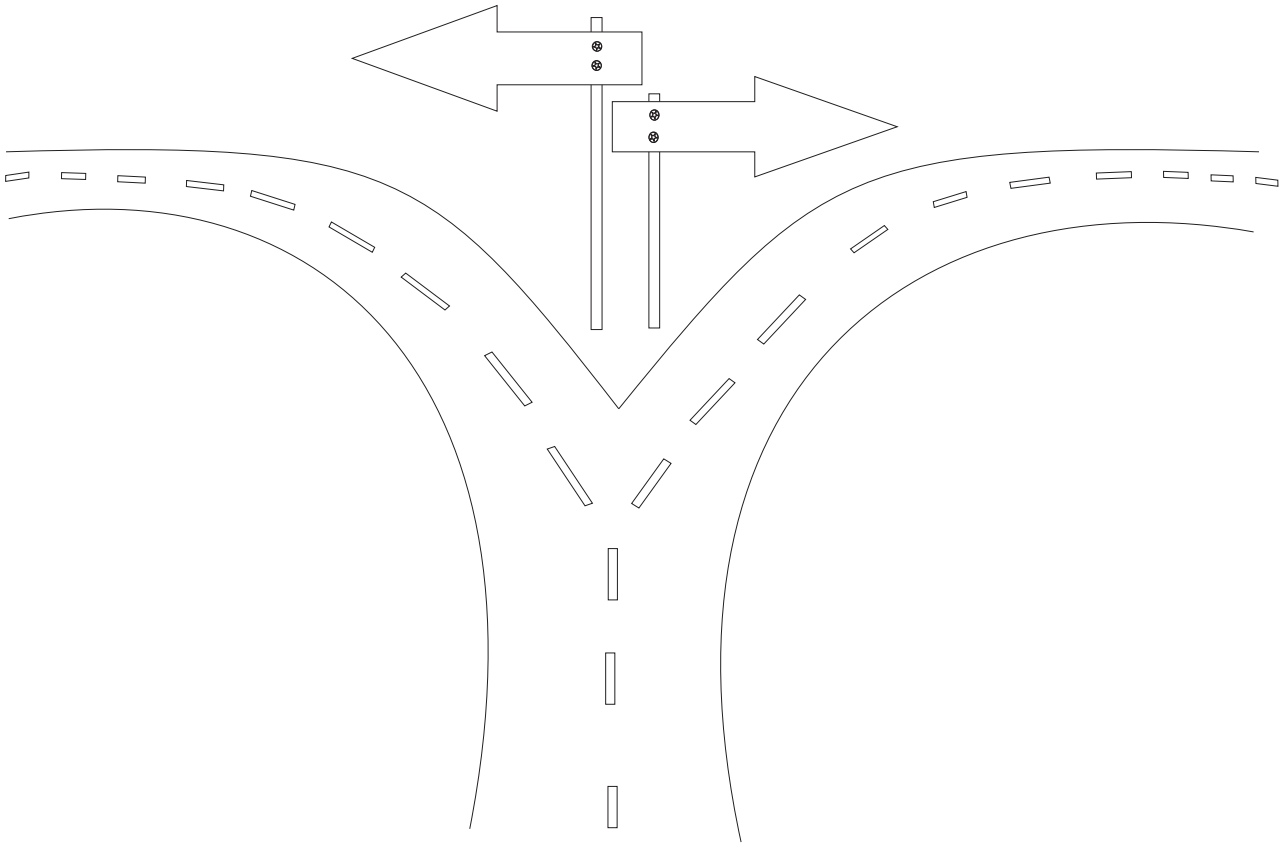

Observa la dirección que indican las flechas, colorea de verde la que indica hacia la izquierda y de amarillo la que indica hacia la derecha.

Actividad

# RESTA

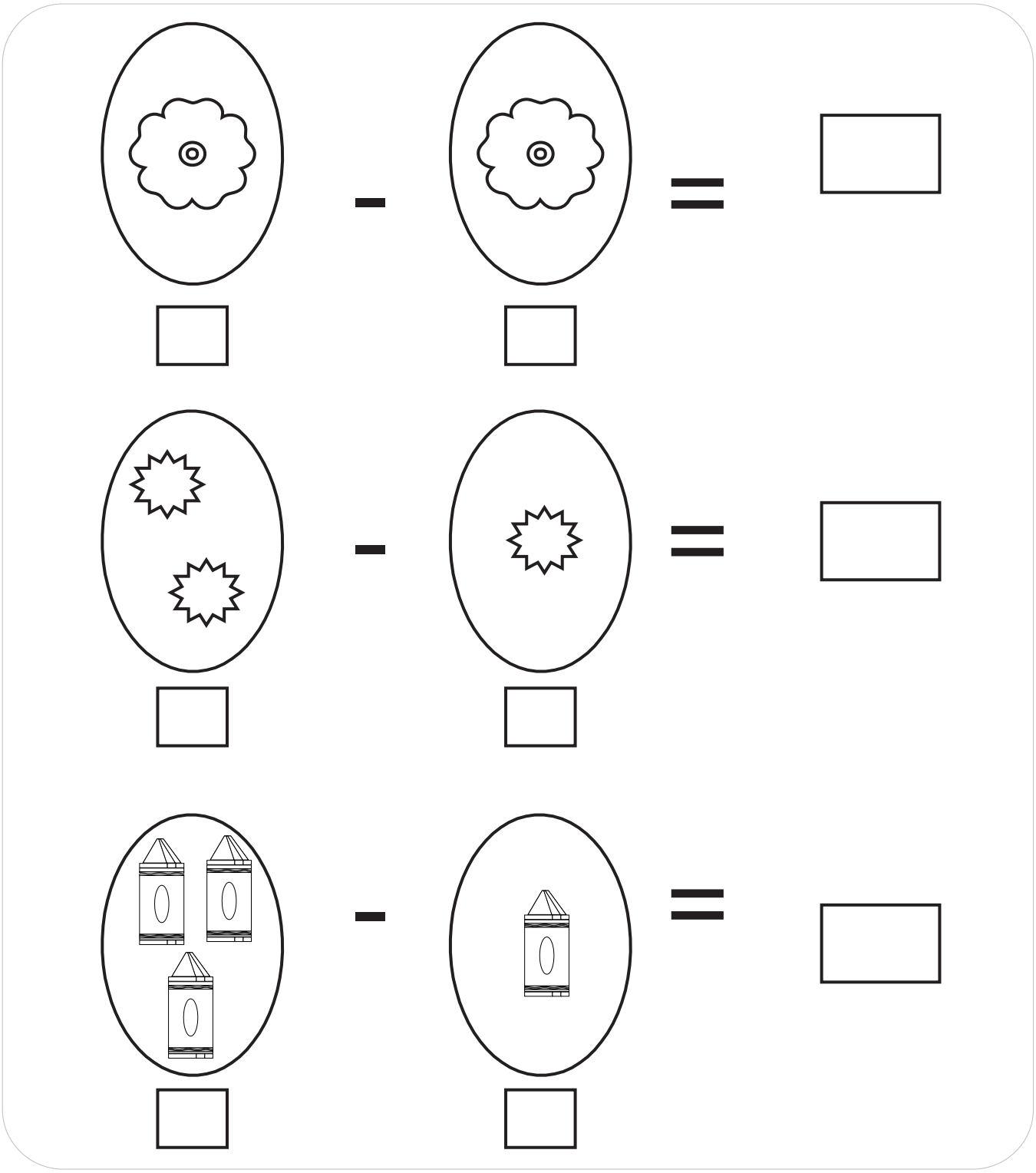

- Cuenta los elementos que tiene cada conjunto de figuras. Escribe el número de elementos en el recuadro de abajo.
- Escribe el total de elementos en el recuadro del lado derecho

Actividad

# RESTA

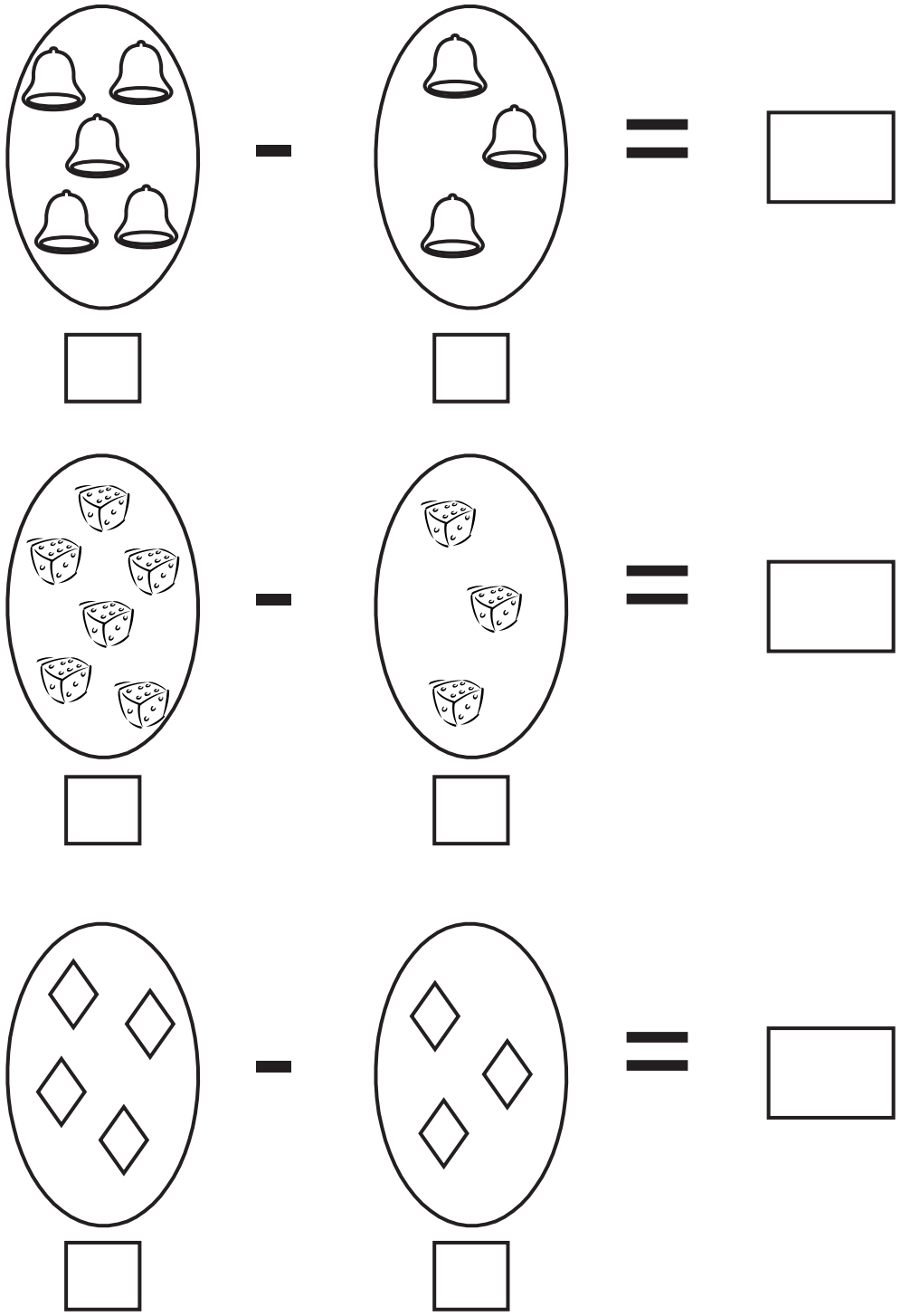

- Cuenta los elementos que tiene cada conjunto de figuras. Escribe el número de elementos en el recuadro de abajo.
- Escribe el total de elementos en el recuadro del lado derecho

Actividad

# RESTA

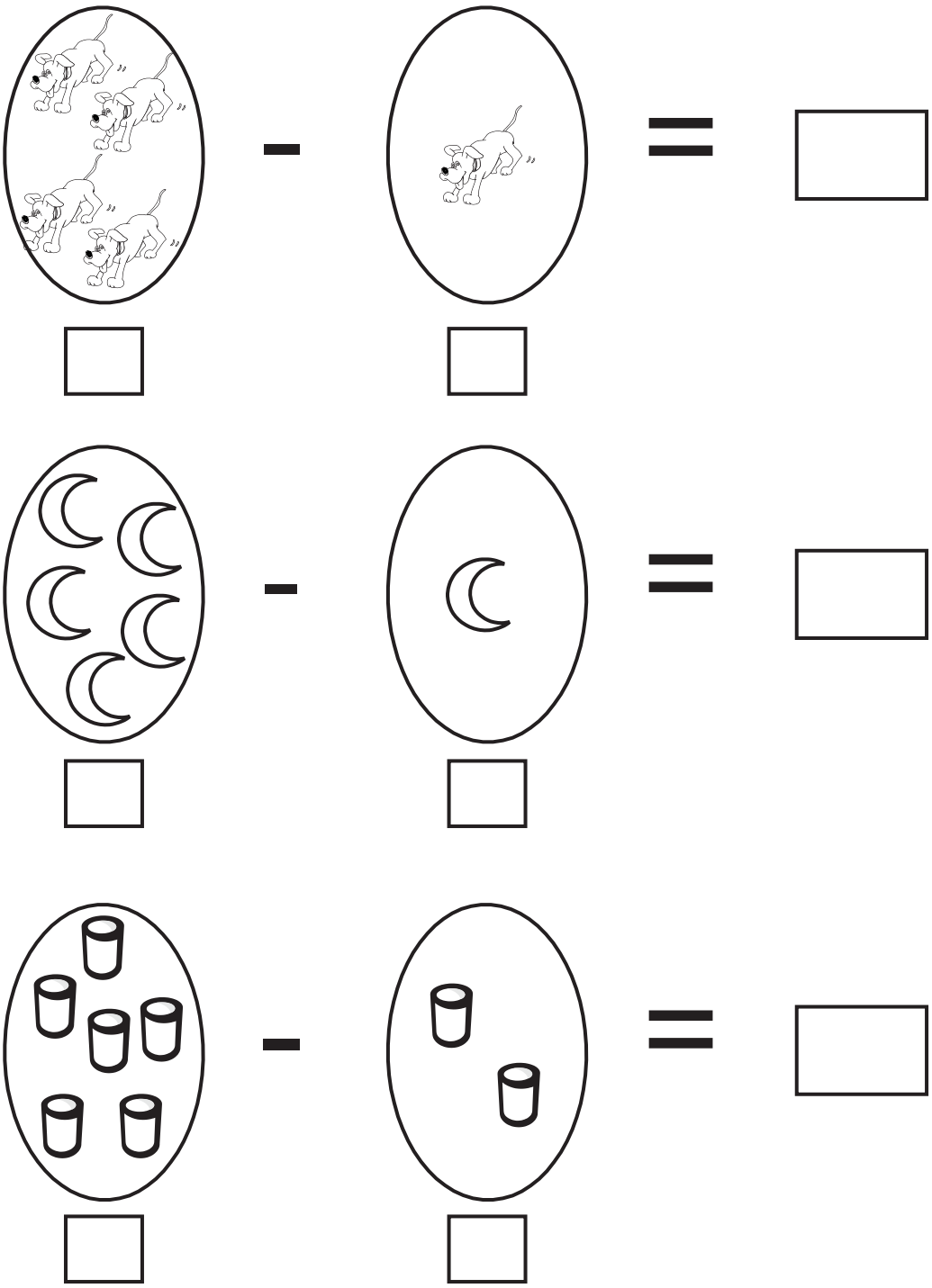

- Cuenta los elementos que tiene cada conjunto de figuras. Escribe el número de elementos en el recuadro de abajo.
- Escribe el total de elementos en el recuadro del lado derecho

Actividad

# NÚMEROS ORDINALES

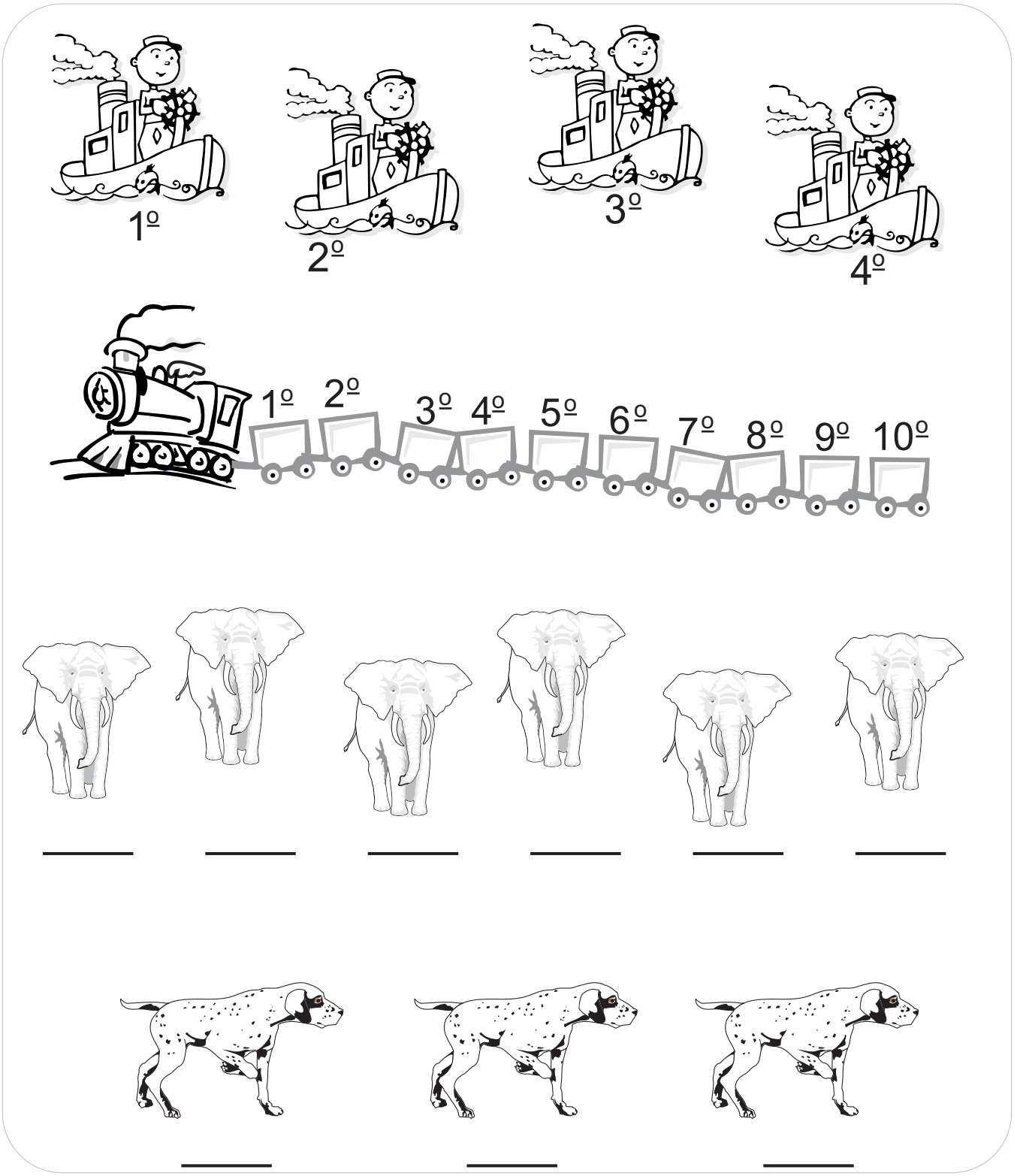

Lee los números ordinales en las primeras dos filas y escribe en las siguientes filas el número ordinal.

# SERIACIÓN

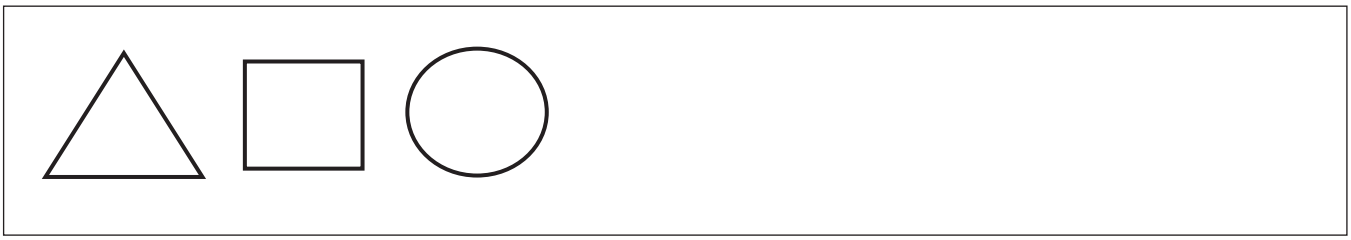

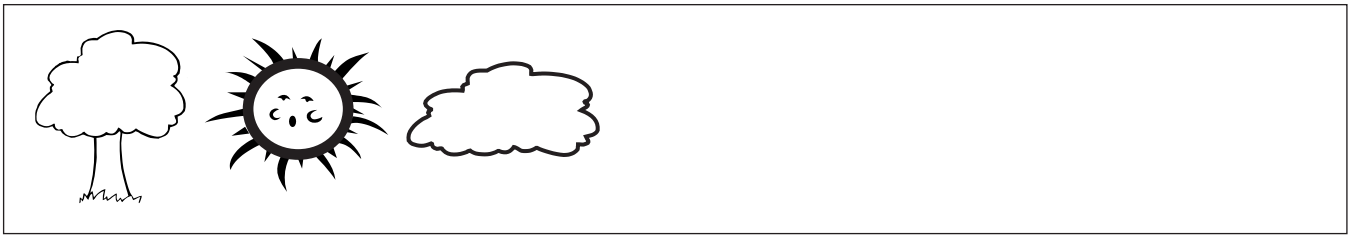

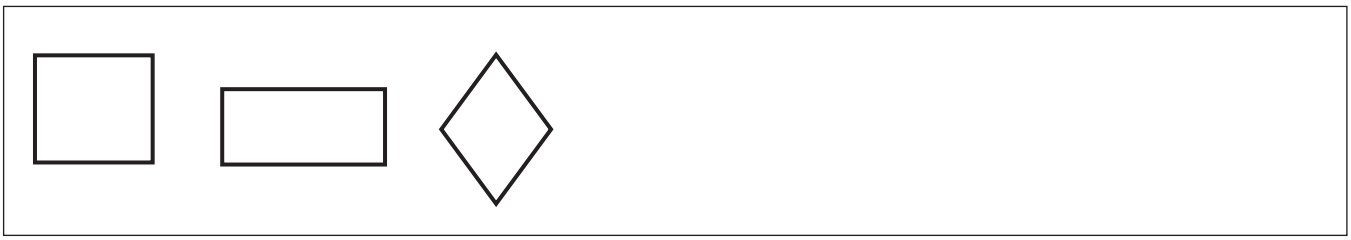

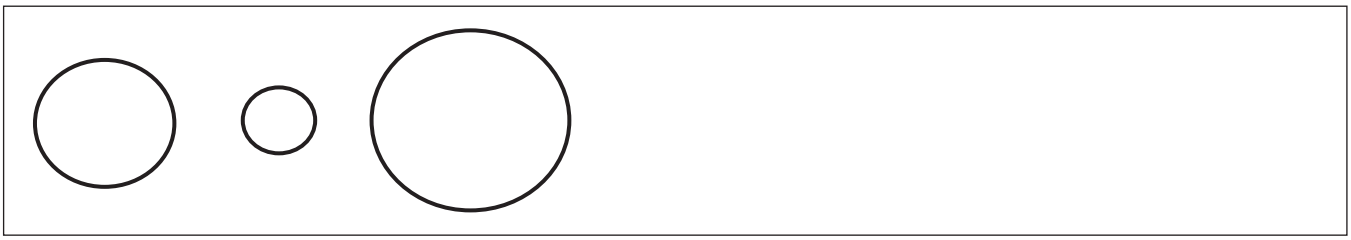

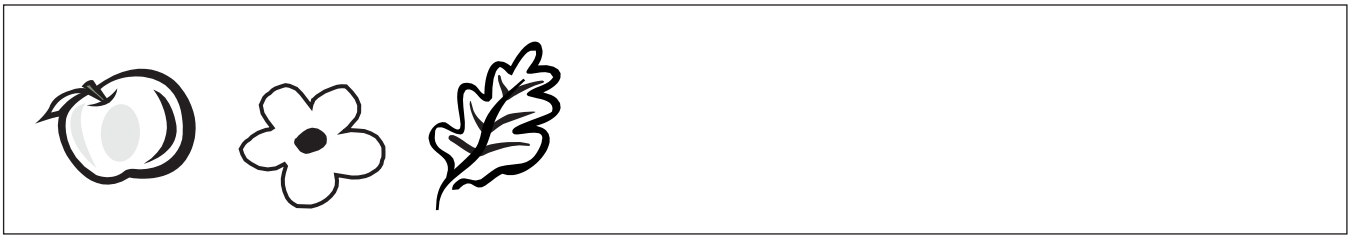

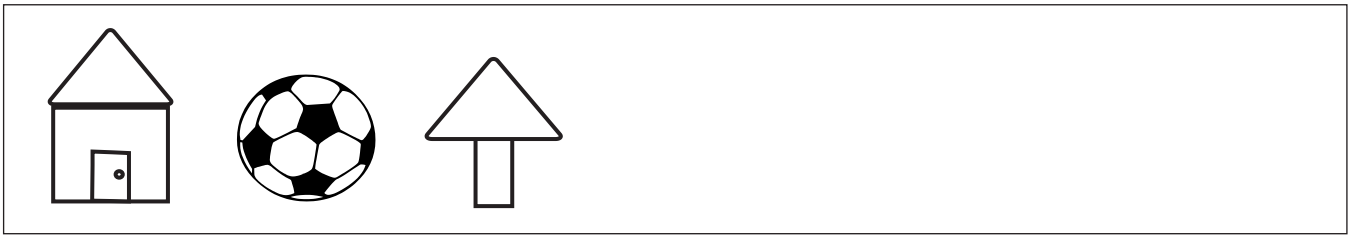

Reproduce las figuras según el ejemplo.

Actividad

# SUMA

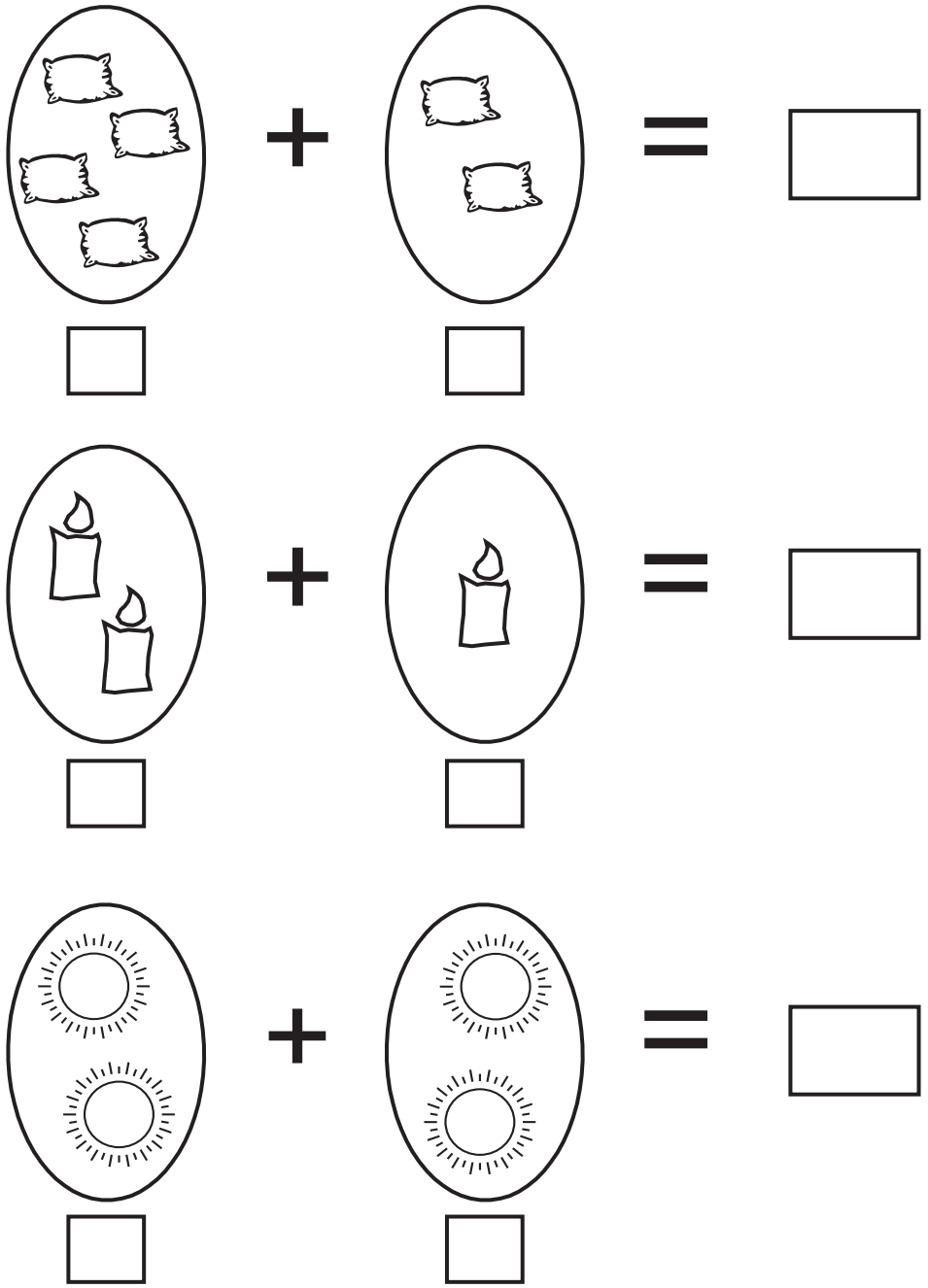

- Cuenta los elementos que tiene cada conjunto de figuras. Escribe el número de elementos en el recuadro de abajo.
- Escribe el total de elementos en el recuadro del lado derecho

Actividad

# SUMA

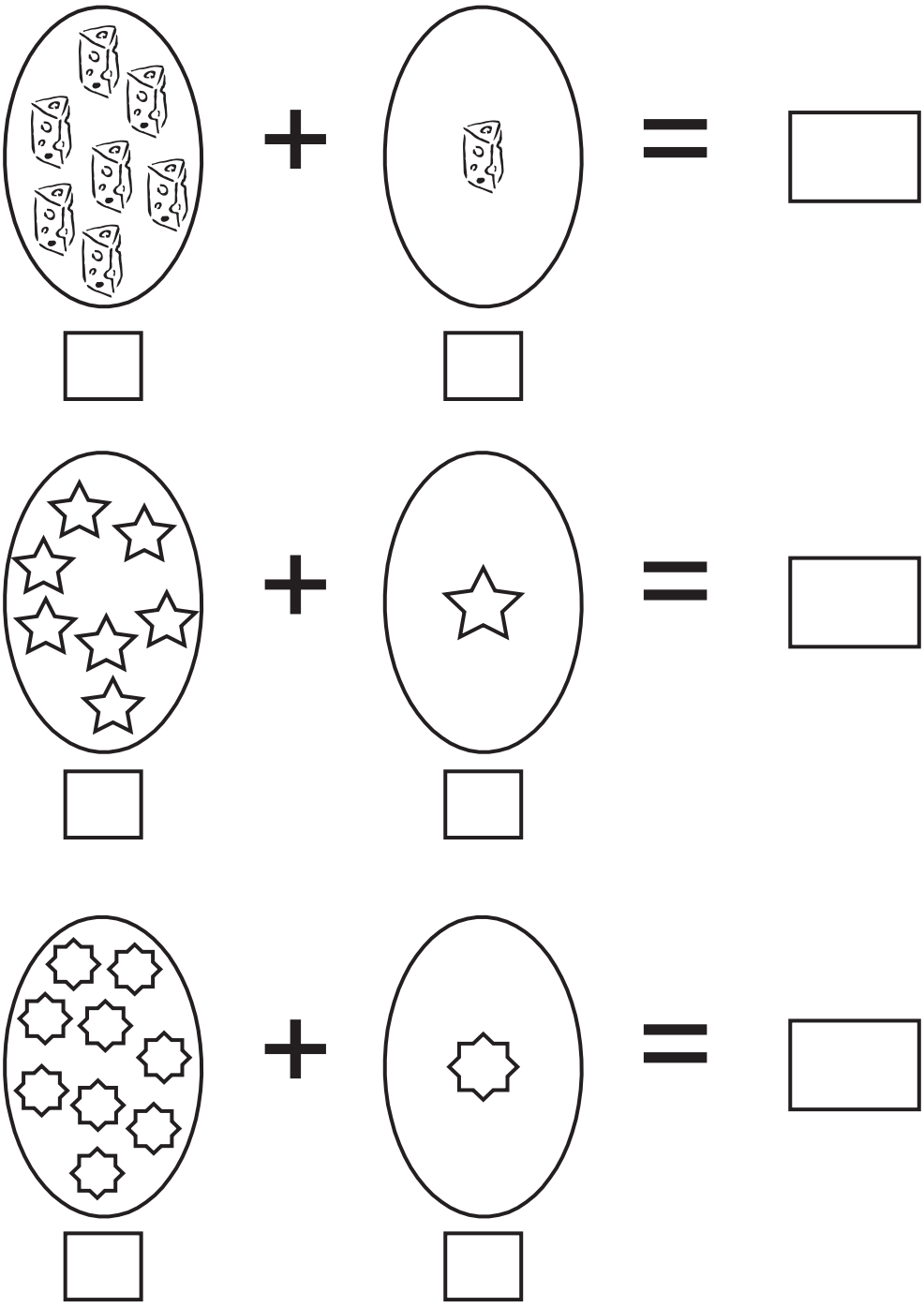

- Cuenta los elementos que tiene cada conjunto de figuras. Escribe el número de elementos en el recuadro de abajo.
- Escribe el total de elementos en el recuadro del lado derecho

Actividad

# SUMA

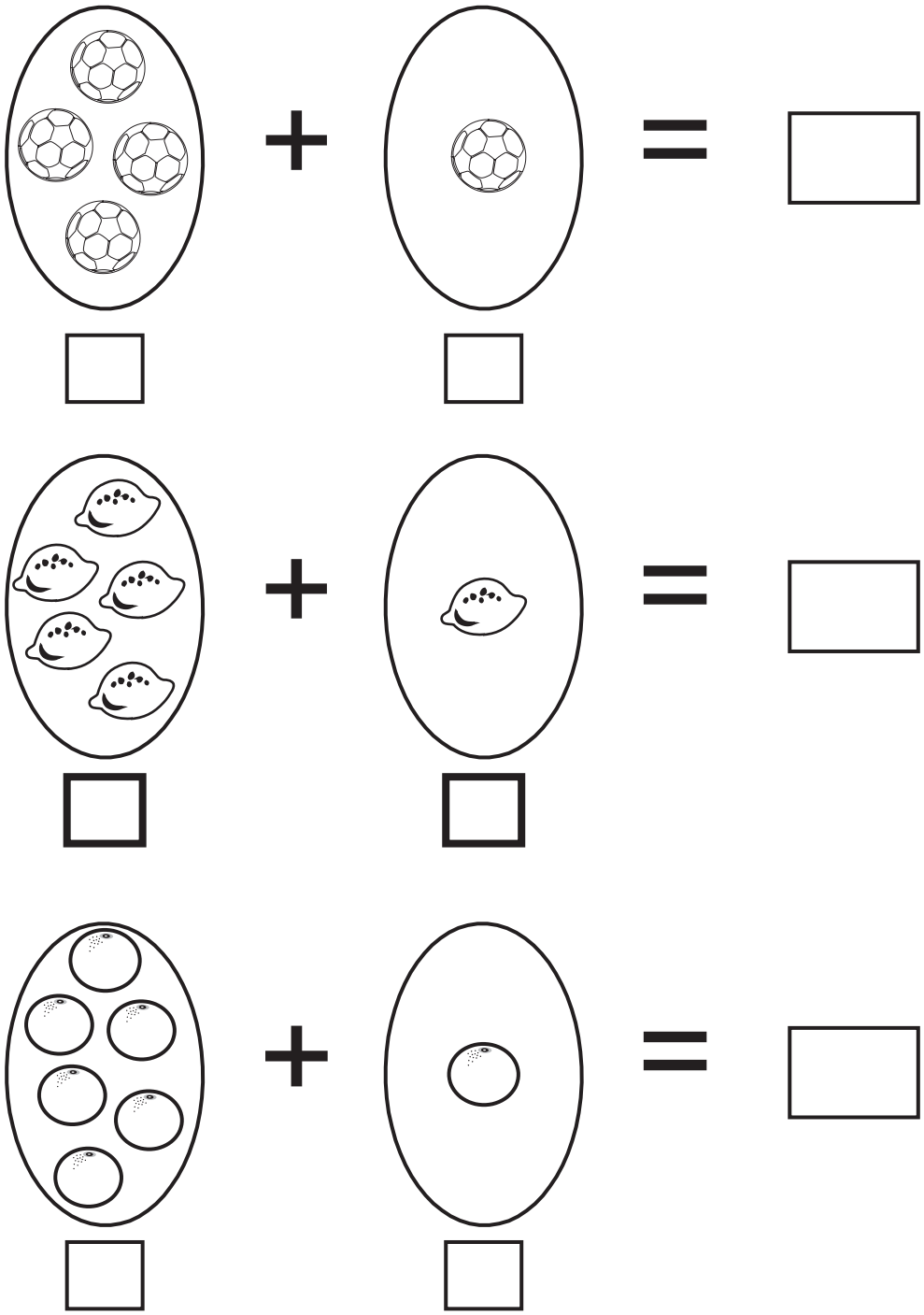

- Cuenta los elementos que tiene cada conjunto de figuras. Escribe el número de elementos en el recuadro de abajo.
- Escribe el total de elementos en el recuadro del lado derecho

Actividad

# RESTA

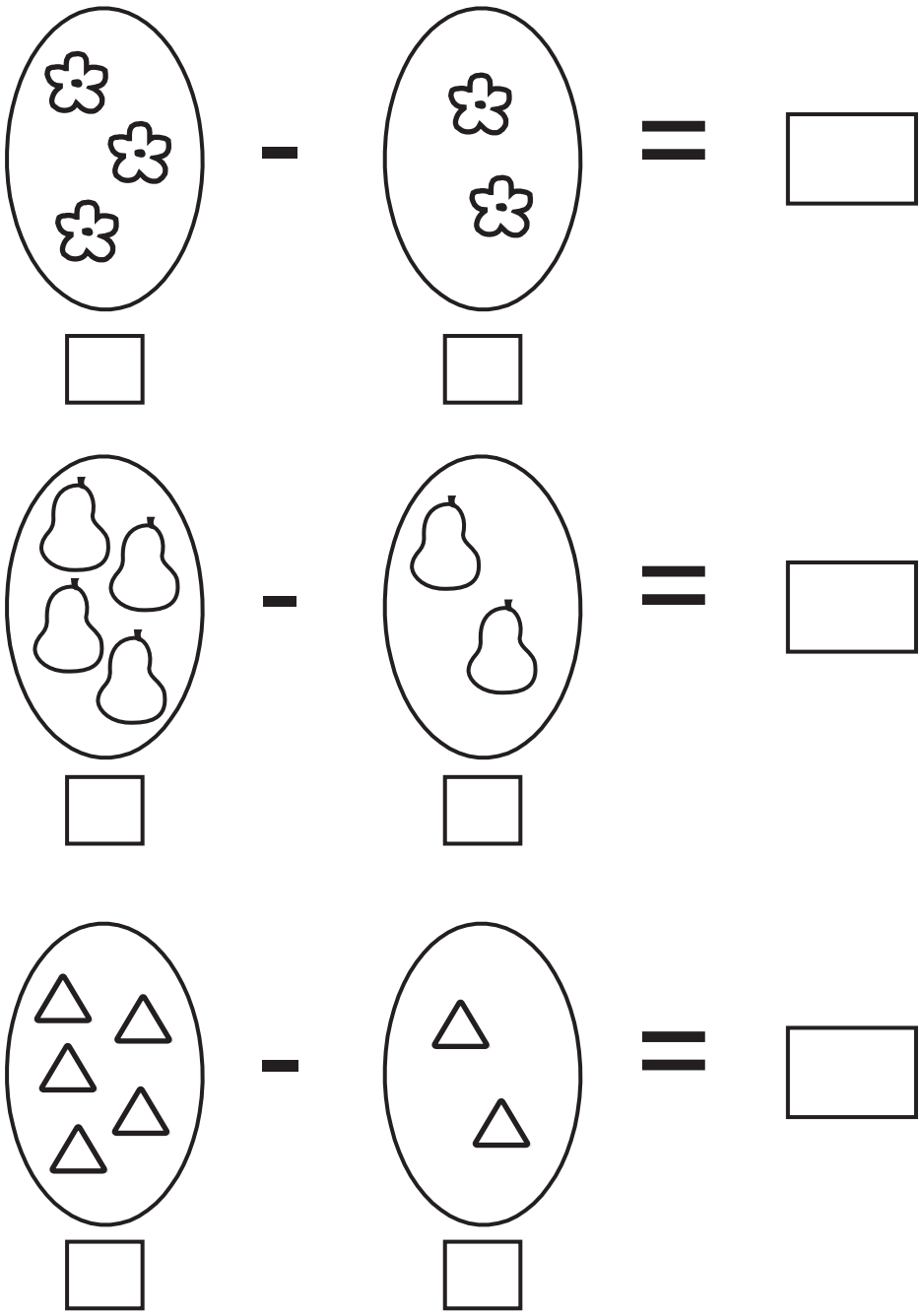

- Cuenta los elementos que tiene cada conjunto de figuras. Escribe el número de elementos en el recuadro de abajo.
- Escribe el total de elementos en el recuadro del lado derecho

Actividad

# COMPLETACIÓN

Completa coloreando los recuadros según el número, sigue el ejemplo del número uno.

| | | | | | | | | | | | | | |
|---|---|---|---|---|---|---|---|---|---|---|---|---|---|
| 1 | | | | | | | | | | | | | |
| | | | | | | | | | | | | | |
| 2 | | | | | | | | | | | | | |
| | | | | | | | | | | | | | |
| 3 | | | | | | | | | | | | | |
| | | | | | | | | | | | | | |
| 4 | | | | | | | | | | | | | |
| | | | | | | | | | | | | | |
| 5 | | | | | | | | | | | | | |
| | | | | | | | | | | | | | |
| 6 | | | | | | | | | | | | | |
| | | | | | | | | | | | | | |
| 7 | | | | | | | | | | | | | |
| | | | | | | | | | | | | | |
| 8 | | | | | | | | | | | | | |
| | | | | | | | | | | | | | |
| 9 | | | | | | | | | | | | | |
| | | | | | | | | | | | | | |
| 10 | | | | | | | | | | | | | |

Actividad

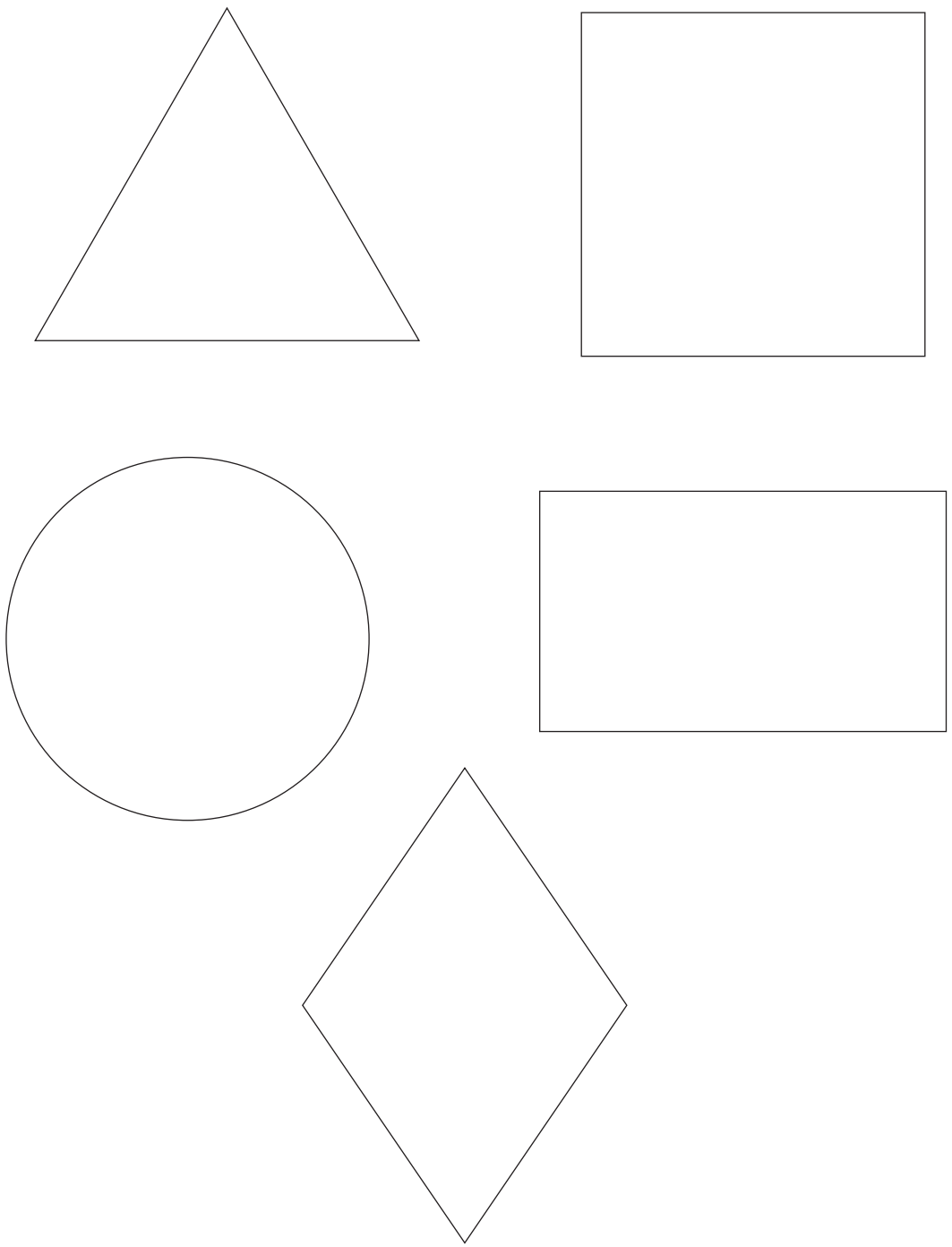

# FIGURAS GEOMÉTRICAS

Colorea de rojo el cuadrado, de azul el círculo, de amarillo el triángulo, de anaranjado el rectángulo y de verde el rombo.

# FORMAS

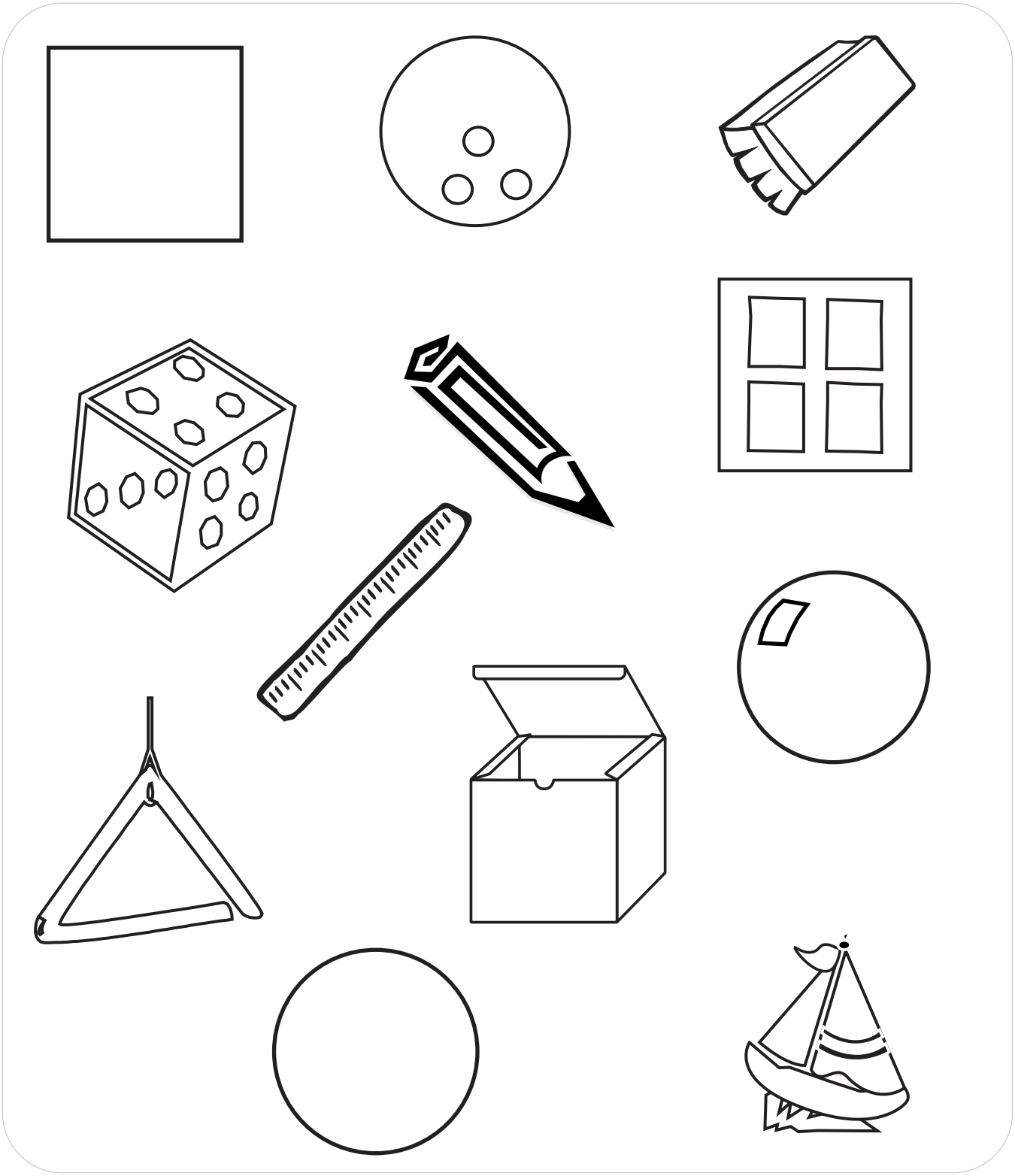

Marca con una “X” los dibujos que tienen forma cuadrada.  Colorea los que tienen forma redonda.

Actividad

# LA DECENA

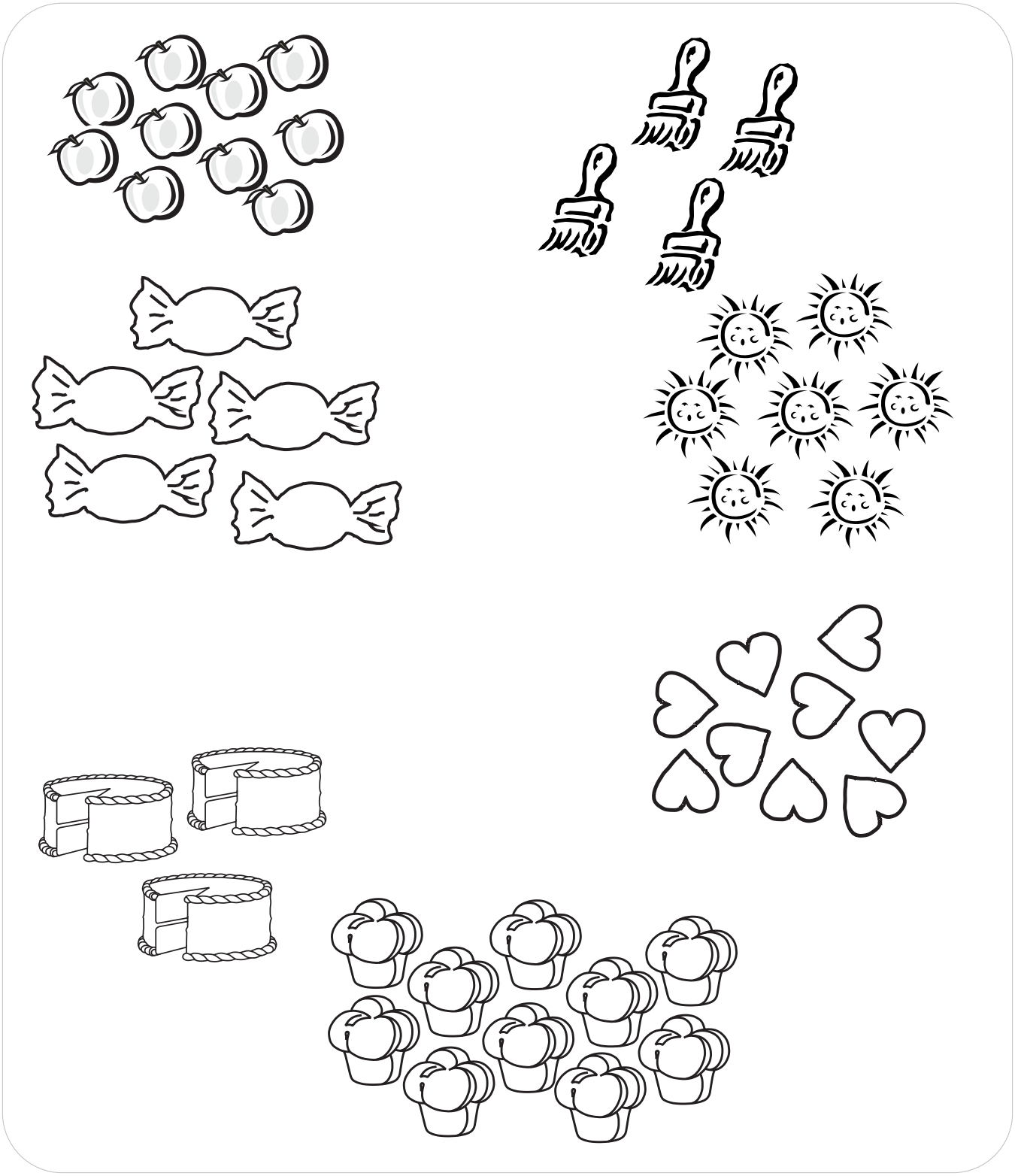

Cuenta las cantidades de cada conjunto de figuras y colorea los que forman una decena.

Actividad

# EL RELOJ

Identifica las horas que marcan las manecillas en cada reloj. Escribe las respuestas en el recuadro.

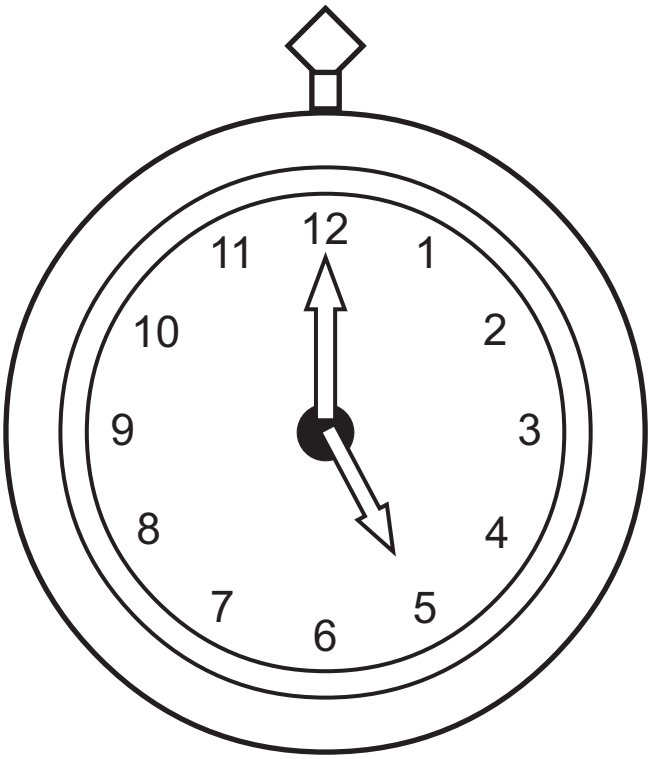


en punto

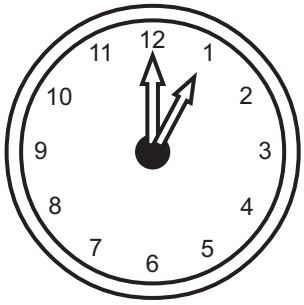

en punto

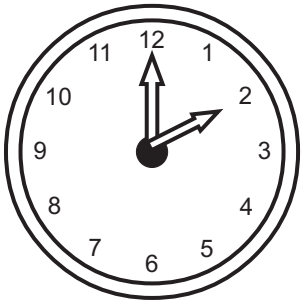

en punto

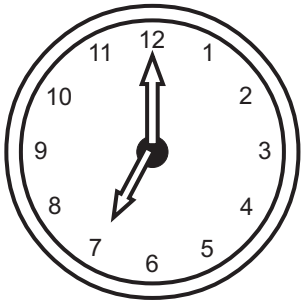

en punto

Actividad

# EL RELOJ

Identifica las horas indicadas en los relojes y escribe en la línea de abajo la lectura efectuada.

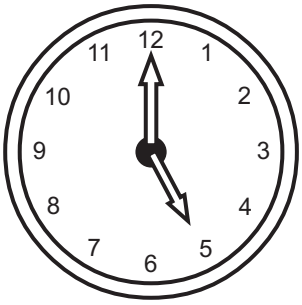


_____

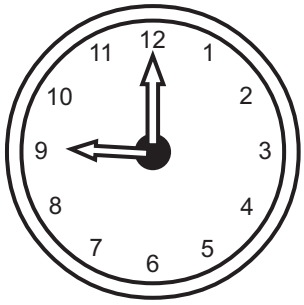


_____

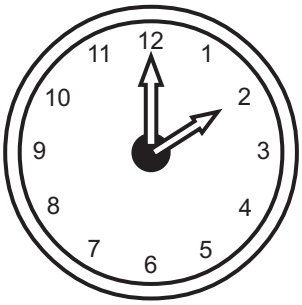


_____

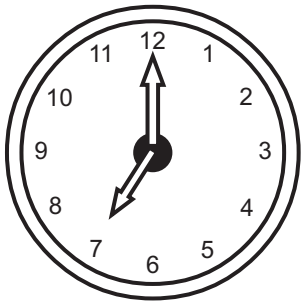


_____

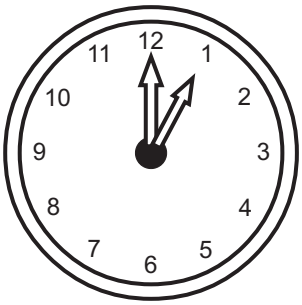


_____

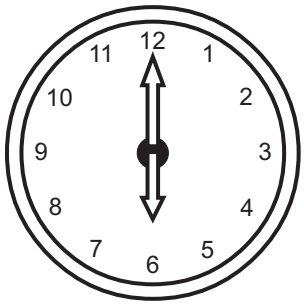


_____

**Cuaderno de Trabajo 2**

"Juguemos con las Matemáticas"

Impreso en los talleres de _____

Tegucigalpa, M.D.C._____ de 2014

El tiraje consta de 2,575 ejemplares